Einen Zahlenstrahl auffüllen

Name:

Fülle die Lücken auf dem Zahlenstrahl auf. Der Zahlenstrahl wächst mit jedem Strich um eine Einheit.

1)

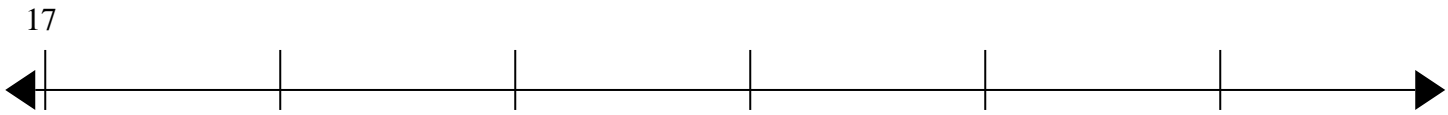

2)

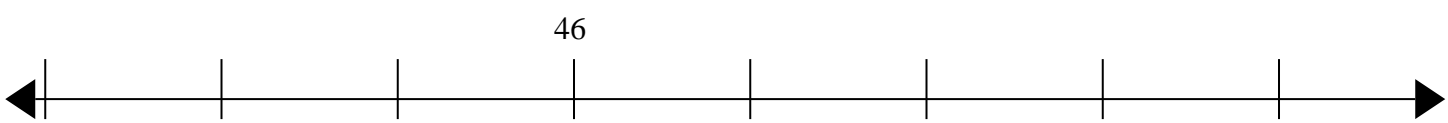

3)

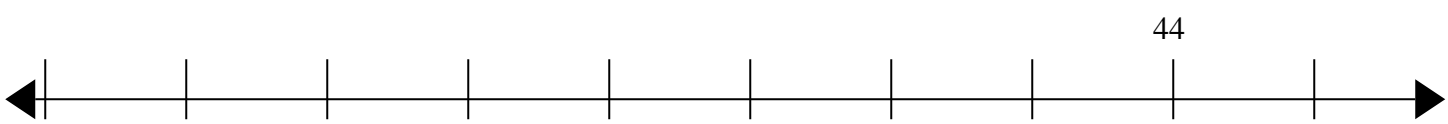

4)

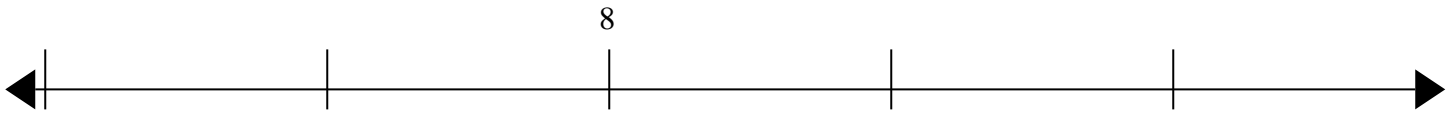

5)

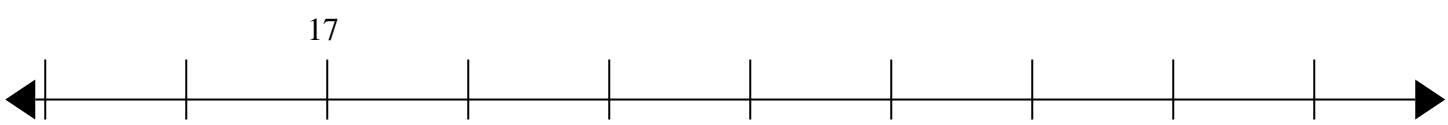

6)

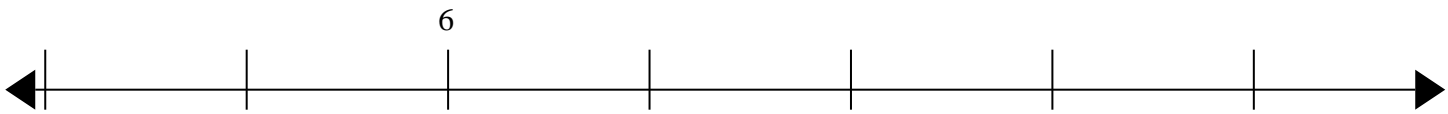

7)

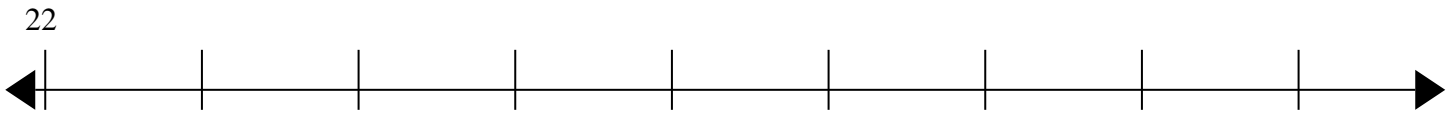

8)

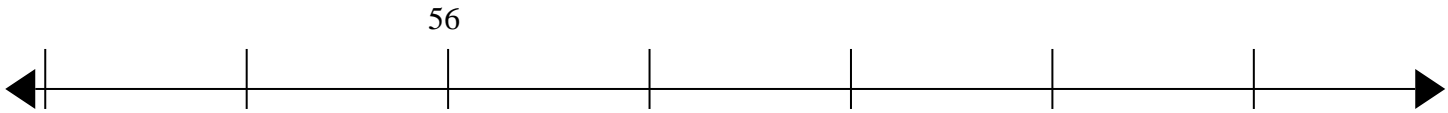

9)

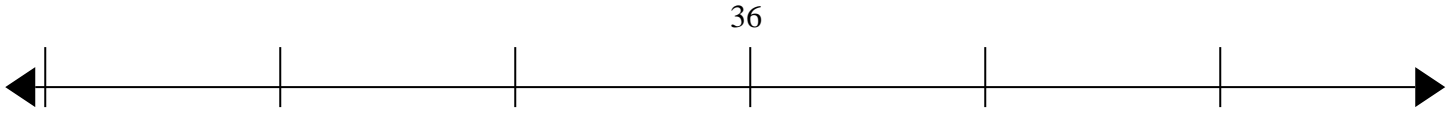

10)

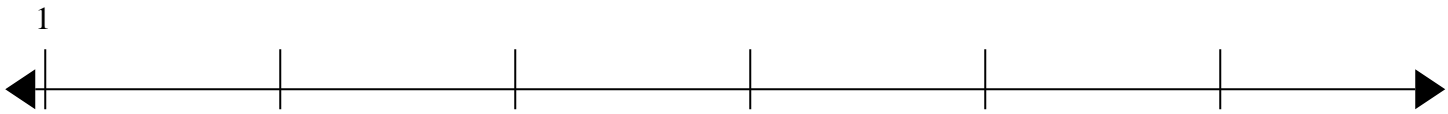

1-10	90	80	70	60	50	40	30	20	10	0

Einen Zahlenstrahl auffüllen

Name: **Lösungsschlüssel**

Fülle die Lücken auf dem Zahlenstrahl auf. Der Zahlenstrahl wächst mit jedem Strich um eine Einheit.

1)

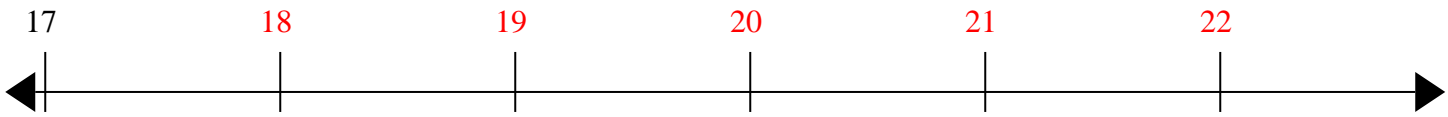

2)

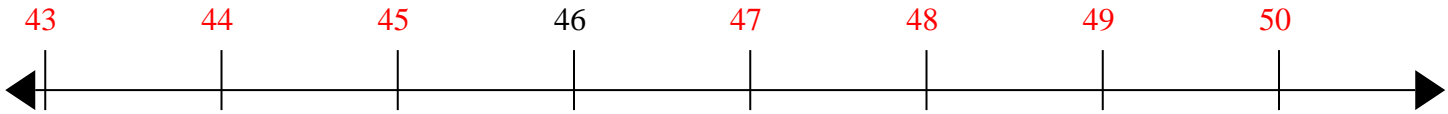

3)

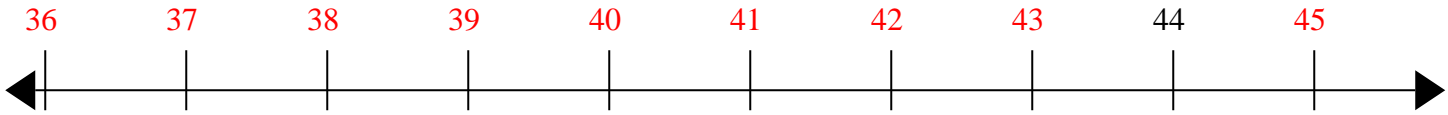

4)

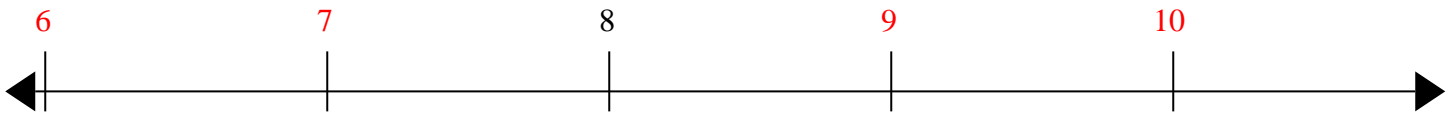

5)

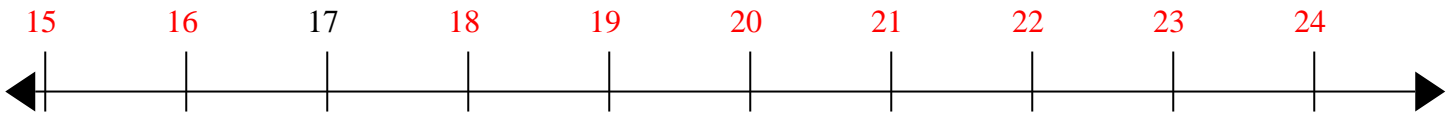

6)

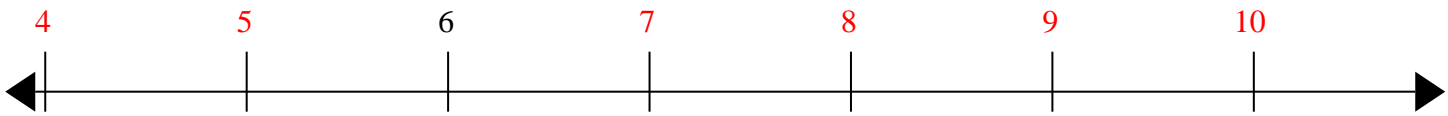

7)

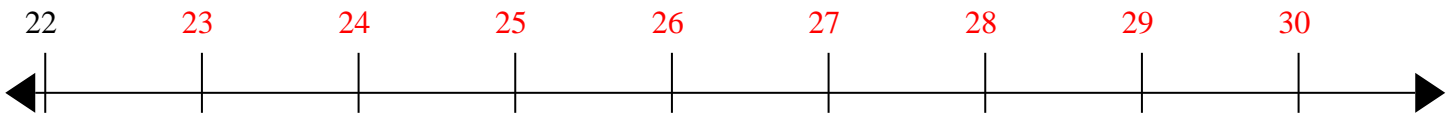

8)

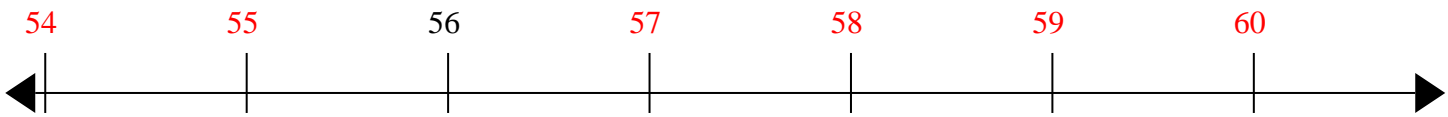

9)

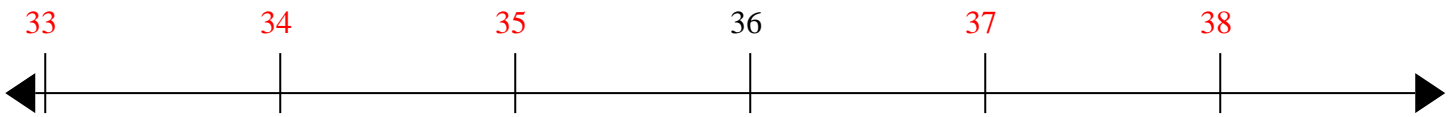

10)

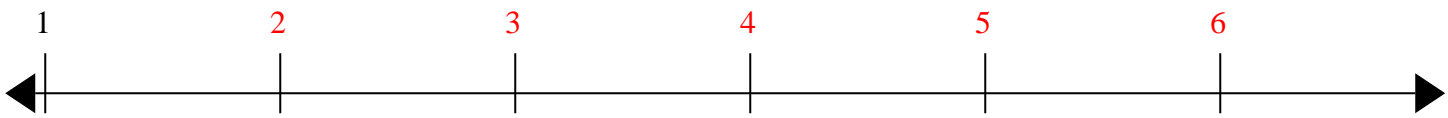

1-10	90	80	70	60	50	40	30	20	10	0