Uhren erstellen Name:

Zeichne den Stunden- und den Minutenzeiger auf die Uhr, sodass er die angezeigte Zeit darstellt.

1) 4:45

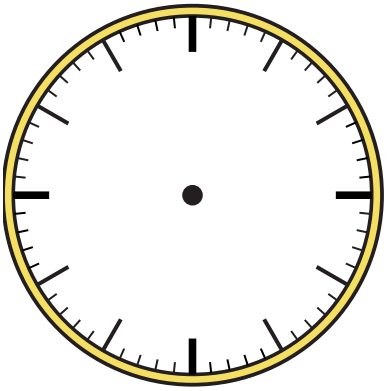

2) 4:05

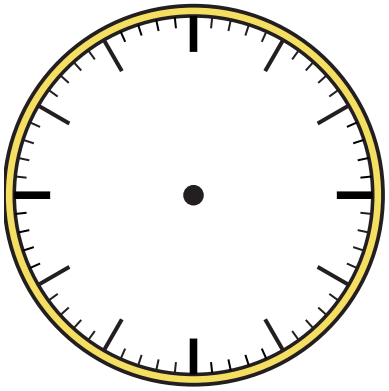

3) 1:20

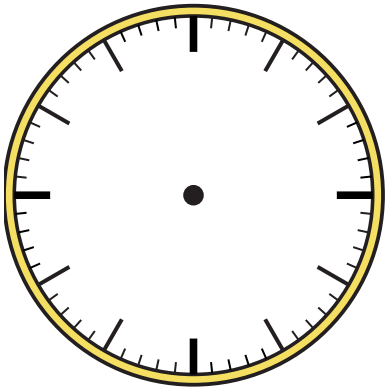

4) 6:10

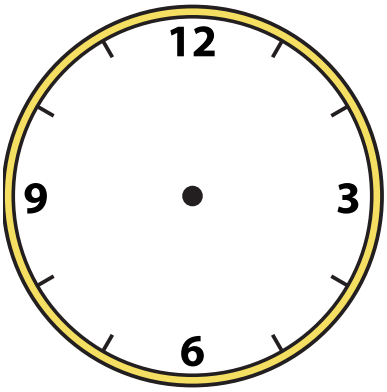

5) 4:35

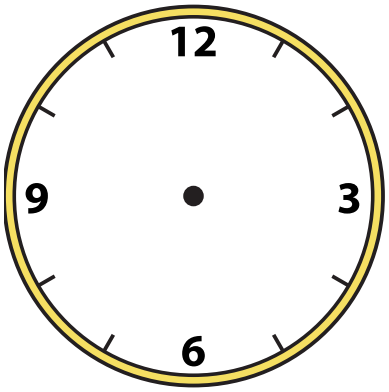

6) 9:10

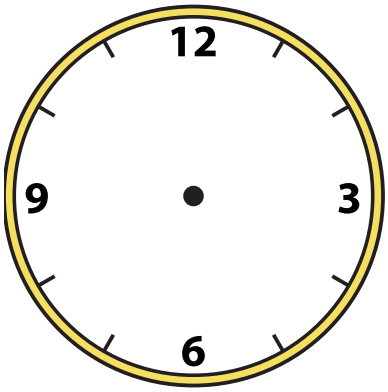

7) 7:10

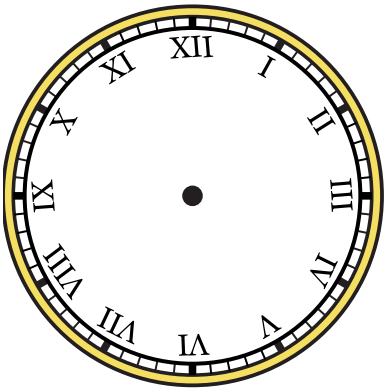

8) 9:25

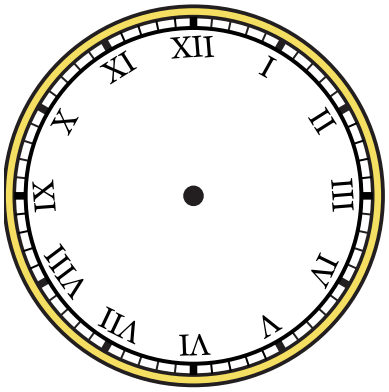

9) 8:35

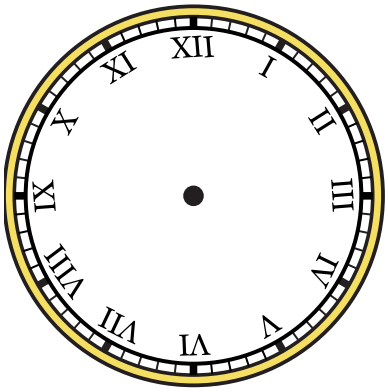

Uhren erstellen

Name: **Lösungsschlüssel**

Zeichne den Stunden- und den Minutenzeiger auf die Uhr, sodass er die angezeigte Zeit darstellt.

1) 4:45

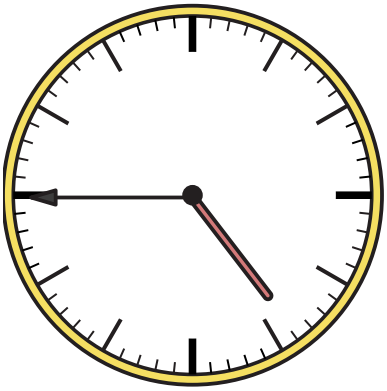

2) 4:05

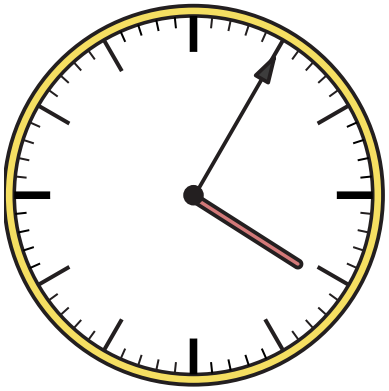

3) 1:20

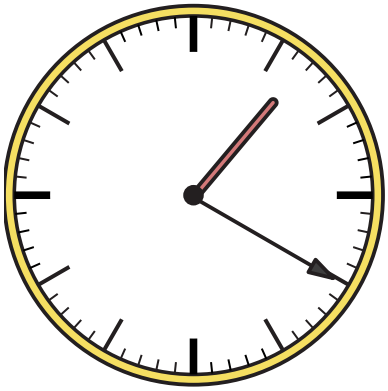

4) 6:10

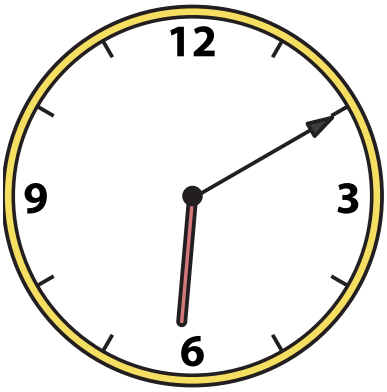

5) 4:35

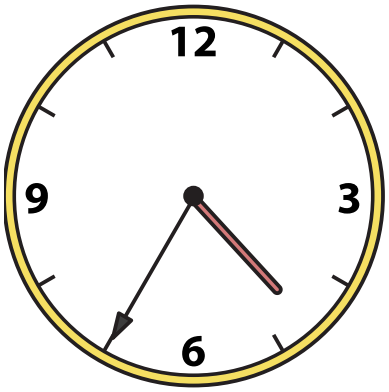

6) 9:10

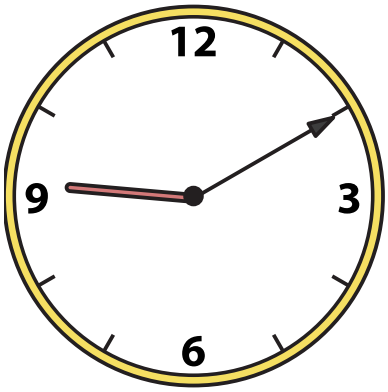

7) 7:10

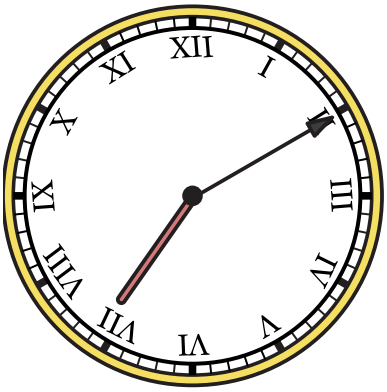

8) 9:25

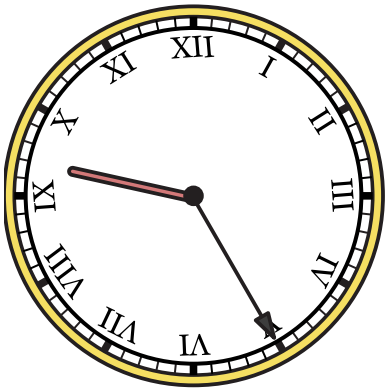

9) 8:35

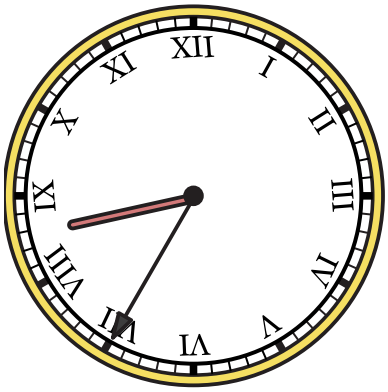

1-9	89	78	67	56	44	33	22	11	0