Uhren erstellen Name:

Zeichne den Stunden- und den Minutenzeiger auf die Uhr, sodass er die angezeigte Zeit darstellt.

1) 2:42

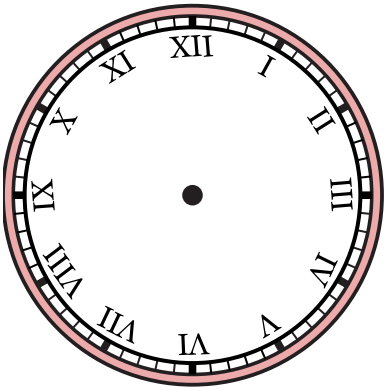

2) 9:54

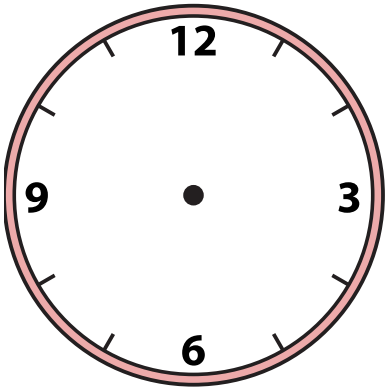

3)

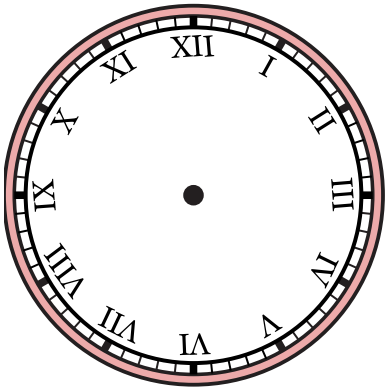

12:31

4)

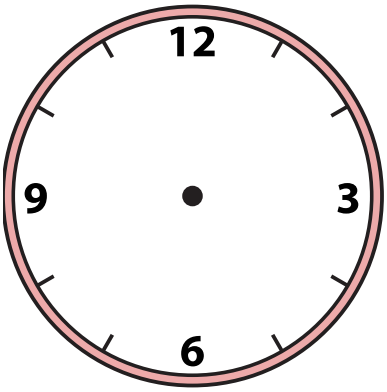

12:00

5)

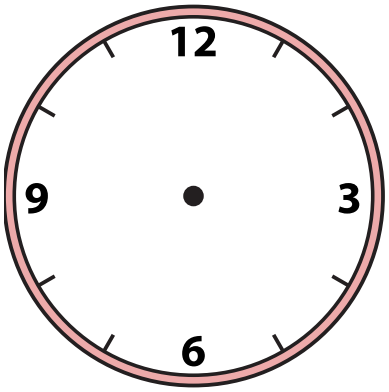

11:22

6)

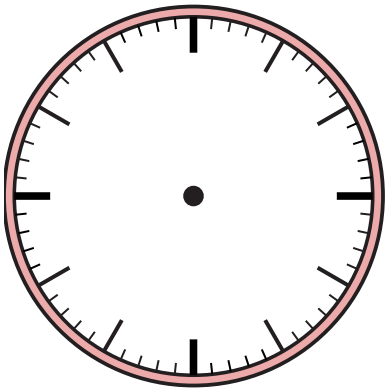

12:36

7) 2:46

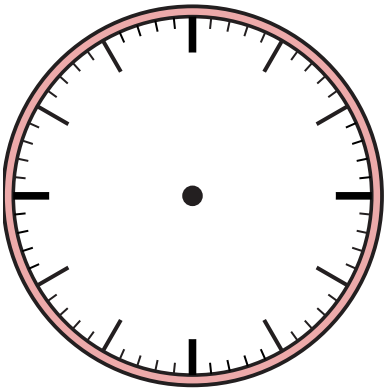

8) 5:34

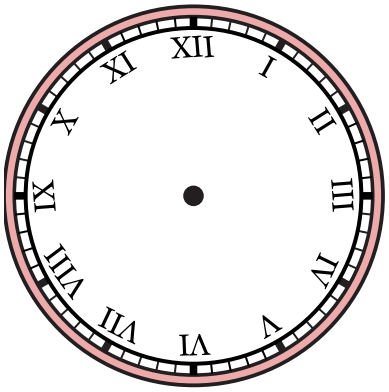

9)

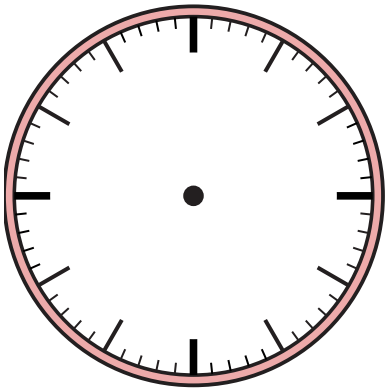

12:46

Uhren erstellen Name: **Lösungsschlüssel**

Zeichne den Stunden- und den Minutenzeiger auf die Uhr, sodass er die angezeigte Zeit darstellt.

1) 2:42

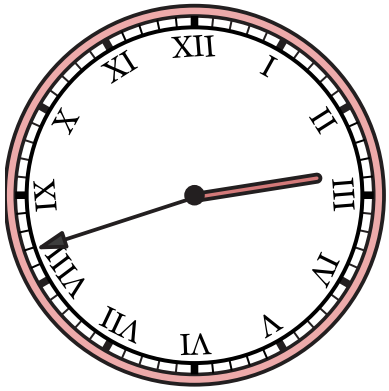

2) 9:54

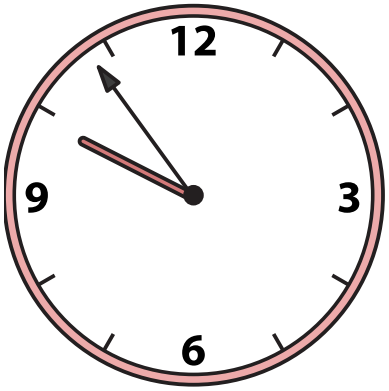

3)

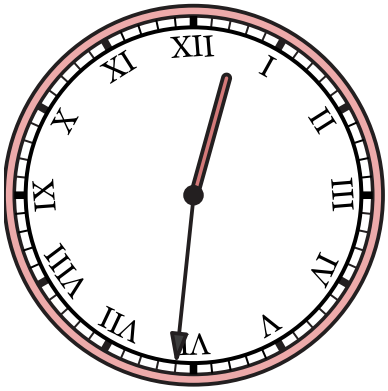

12:31

4)

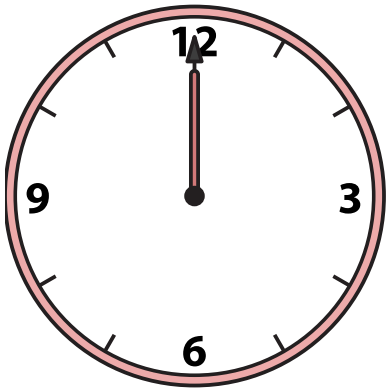

12:00

5)

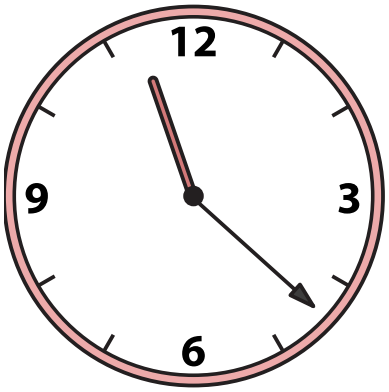

11:22

6)

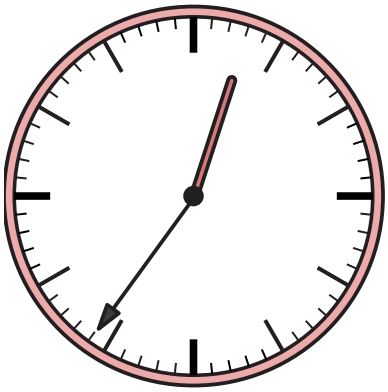

12:36

7) 2:46

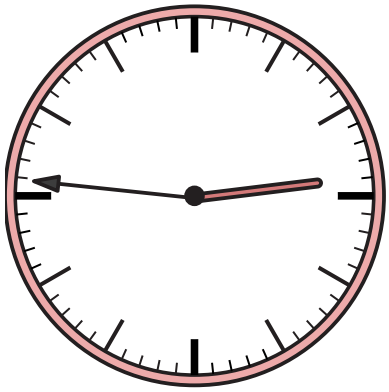

8) 5:34

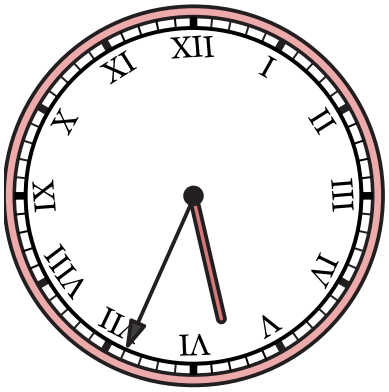

9)

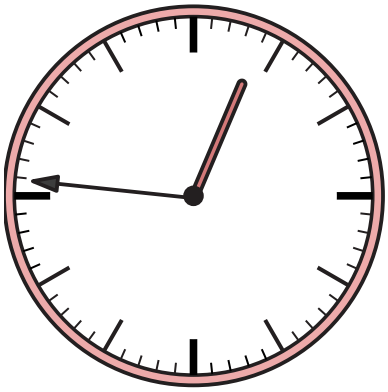

12:46

1-9	89	78	67	56	44	33	22	11	0