Uhren erstellen Name:

Zeichne den Stunden- und den Minutenzeiger auf die Uhr, sodass er die angezeigte Zeit darstellt.

1) 3:31

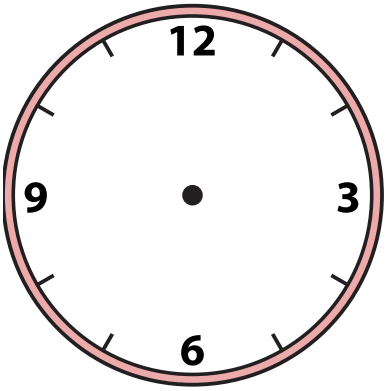

2) 5:45

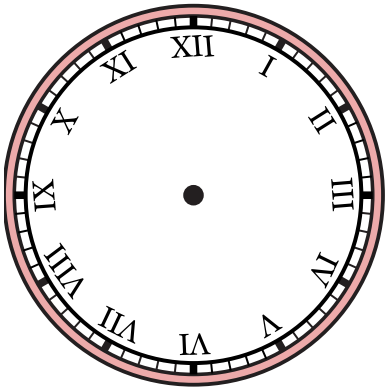

3) 3:29

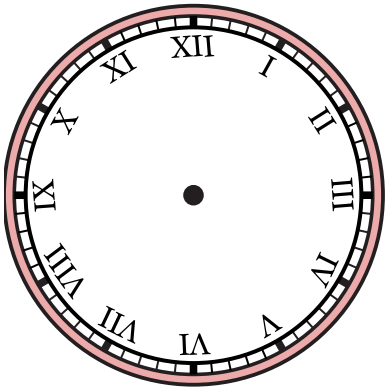

4) 5:48

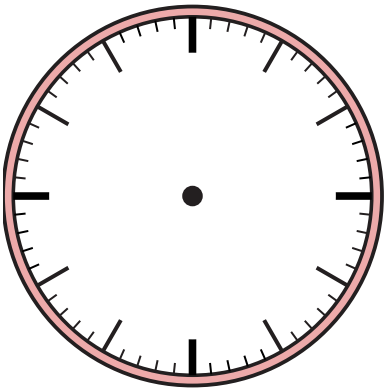

5)

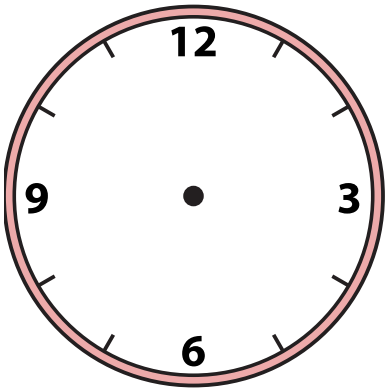

12:41

6) 4:38

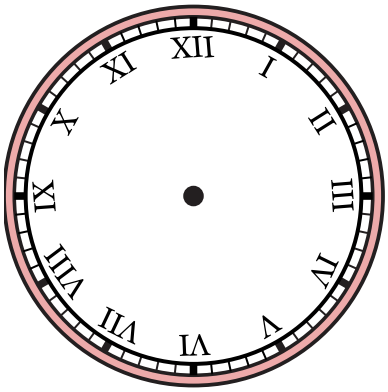

7) 5:22

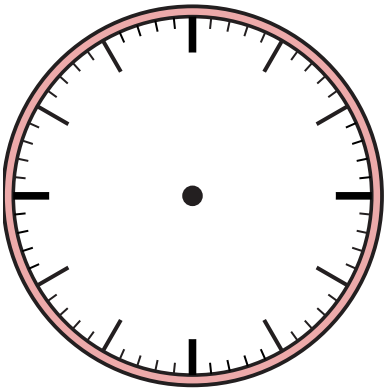

8)

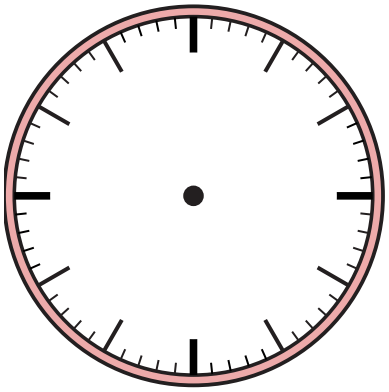

12:50

9) 6:55

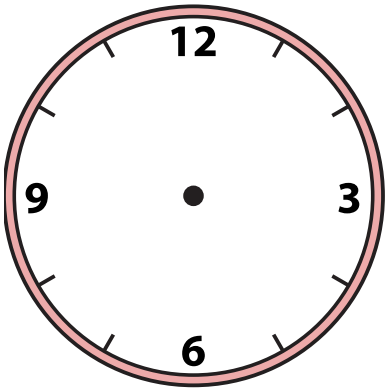

1-9	89	78	67	56	44	33	22	11	0

Uhren erstellen Name: **Lösungsschlüssel**

Zeichne den Stunden- und den Minutenzeiger auf die Uhr, sodass er die angezeigte Zeit darstellt.

1) 3:31

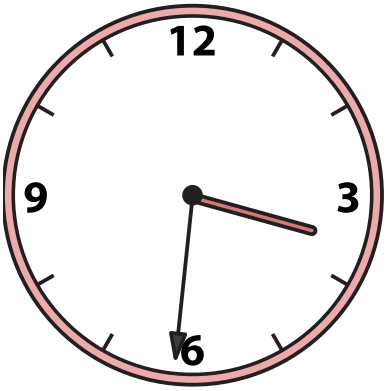

2) 5:45

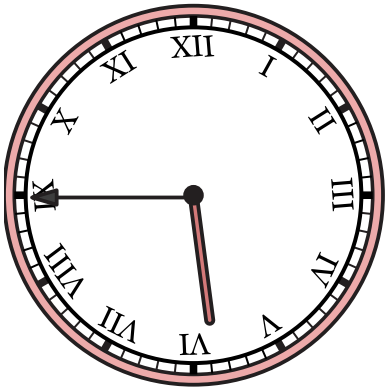

3) 3:29

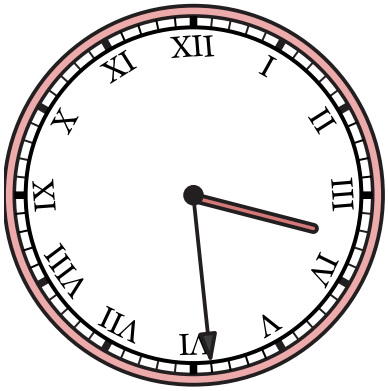

4) 5:48

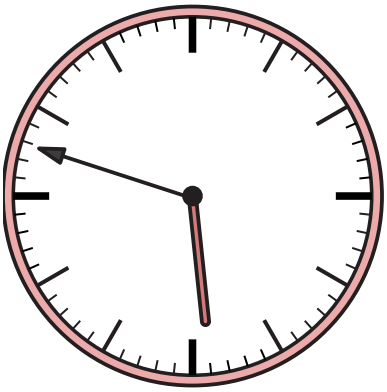

5)

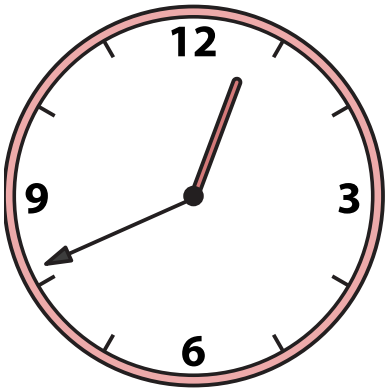

12:41

6) 4:38

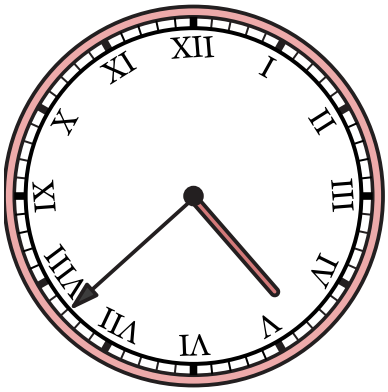

7) 5:22

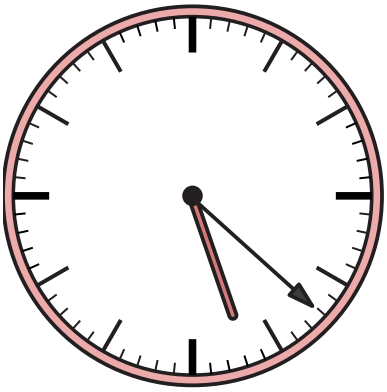

8)

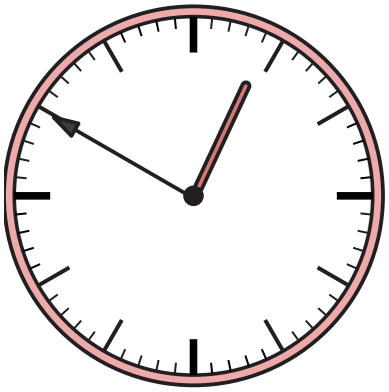

12:50

9) 6:55

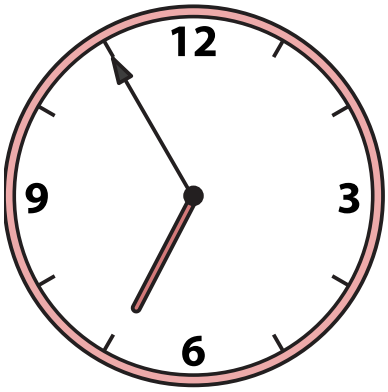

1-9	89	78	67	56	44	33	22	11	0

Uhren erstellen Name:

Zeichne den Stunden- und den Minutenzeiger auf die Uhr, sodass er die angezeigte Zeit darstellt.

1)

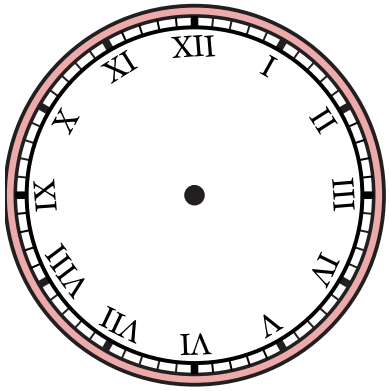

10:21

2) 1:48

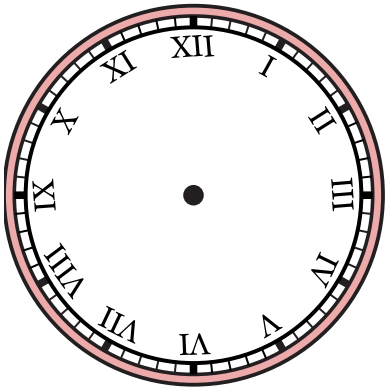

3) 6:36

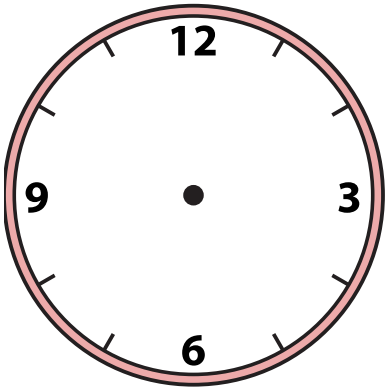

4) 5:25

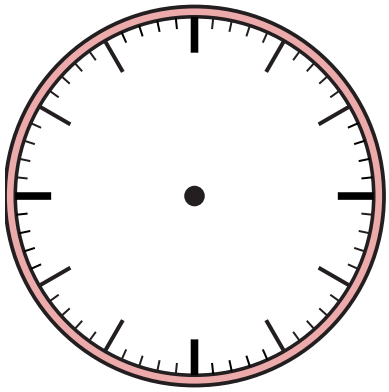

5) 7:48

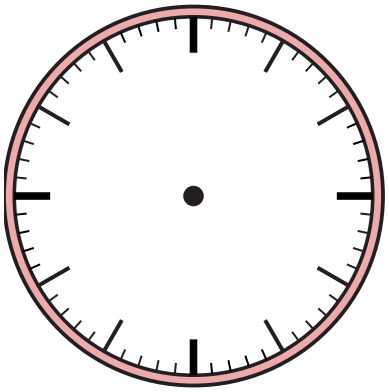

6)

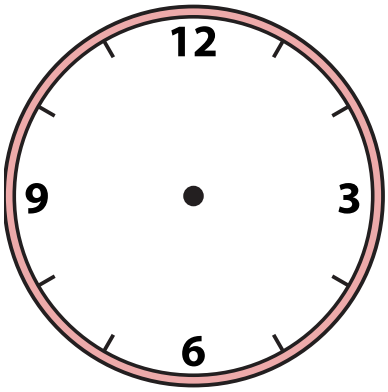

10:14

7)

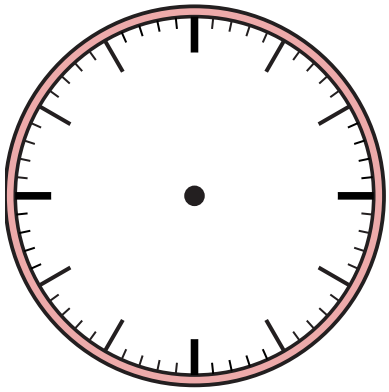

10:27

8)

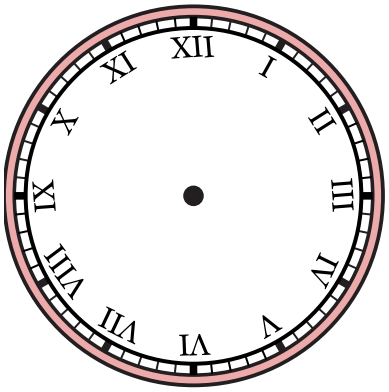

12:51

9) 9:10

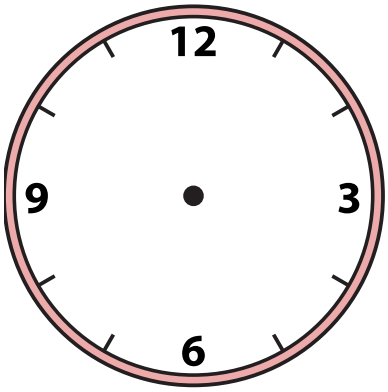

1-9	89	78	67	56	44	33	22	11	0

Zeichne den Stunden- und den Minutenzeiger auf die Uhr, sodass er die angezeigte Zeit darstellt.

1)

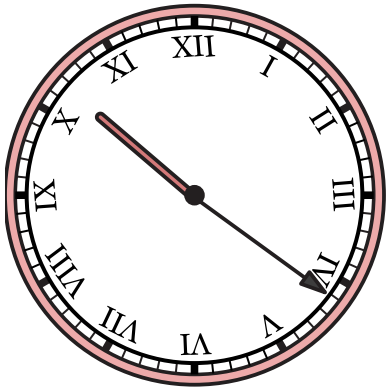

10:21

2) 1:48

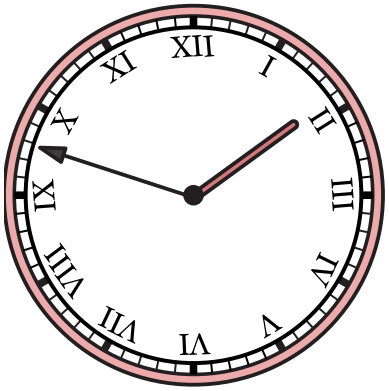

3) 6:36

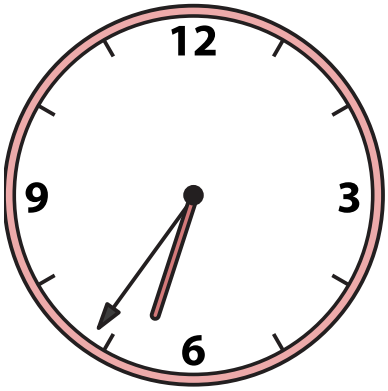

4) 5:25

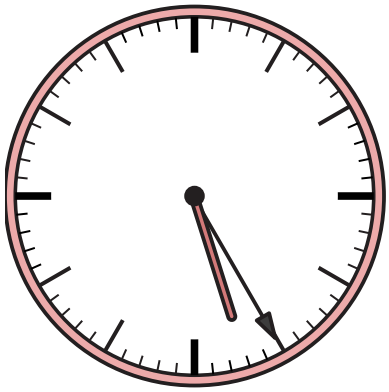

5) 7:48

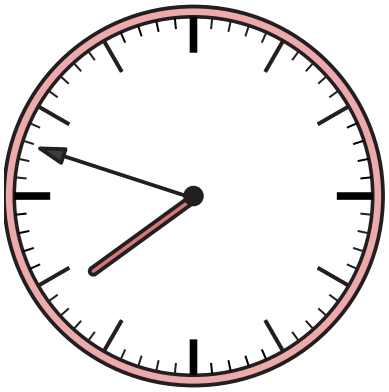

6)

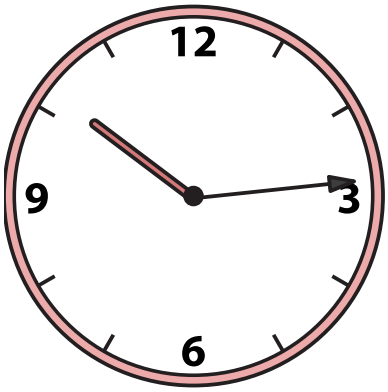

10:14

7)

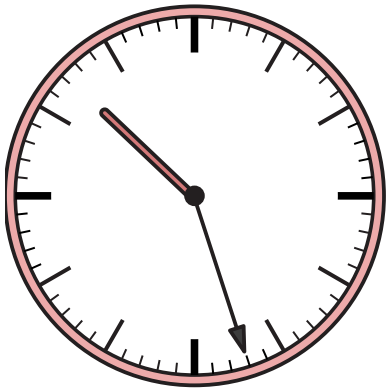

10:27

8)

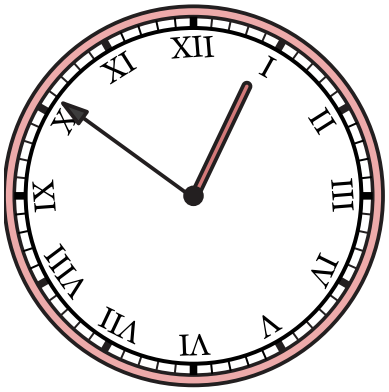

12:51

9) 9:10

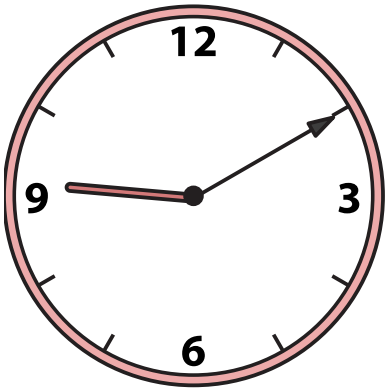

1-9	89	78	67	56	44	33	22	11	0

Uhren erstellen Name:

Zeichne den Stunden- und den Minutenzeiger auf die Uhr, sodass er die angezeigte Zeit darstellt.

1) 2:56

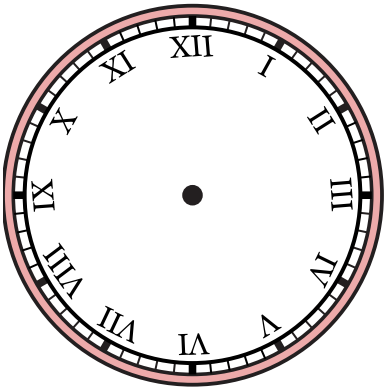

2) 2:20

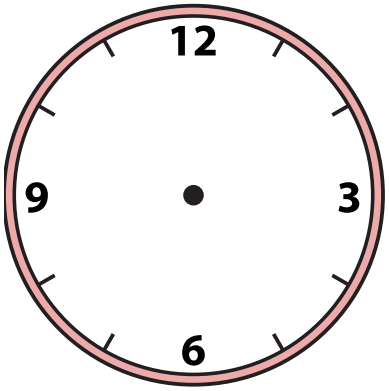

3) 8:01

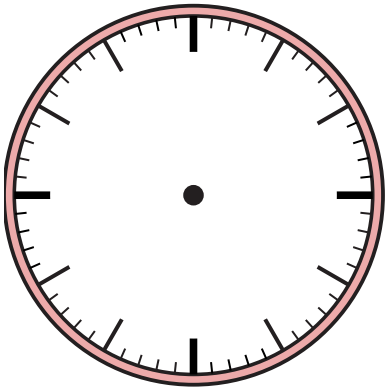

4) 4:27

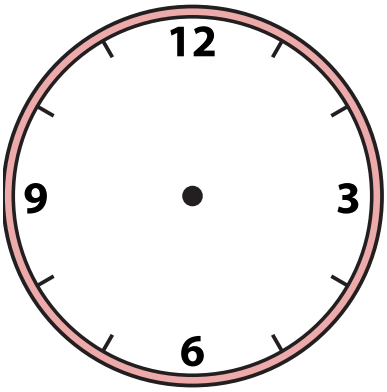

5)

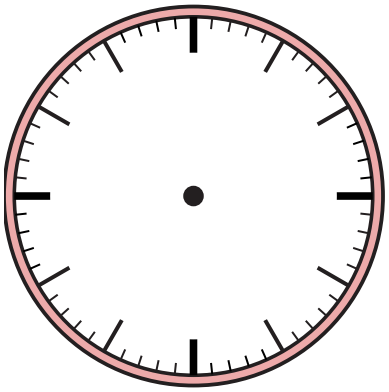

10:52

6)

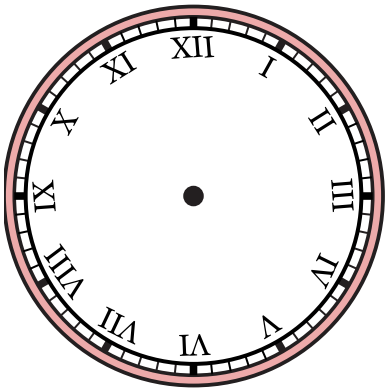

11:24

7) 4:22

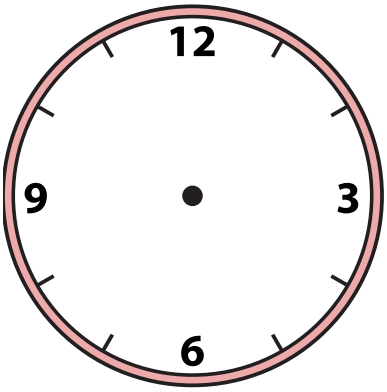

8) 5:44

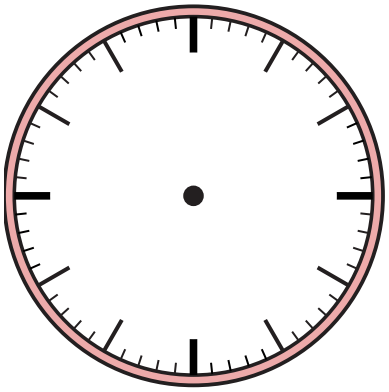

9)

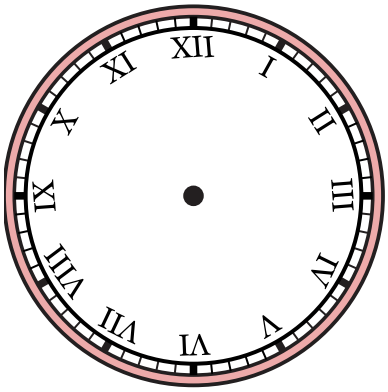

12:25

1-9	89	78	67	56	44	33	22	11	0

Zeichne den Stunden- und den Minutenzeiger auf die Uhr, sodass er die angezeigte Zeit darstellt.

1) 2:56

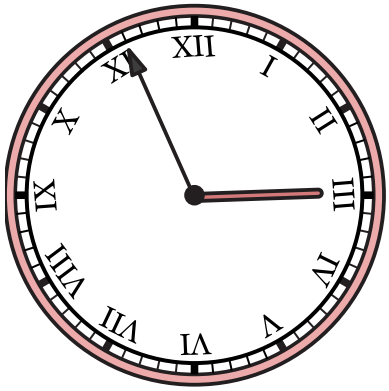

2) 2:20

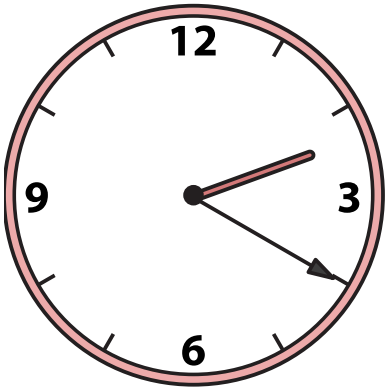

3) 8:01

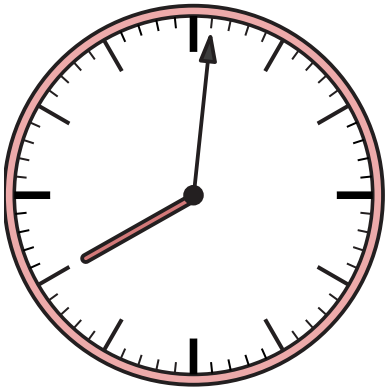

4) 4:27

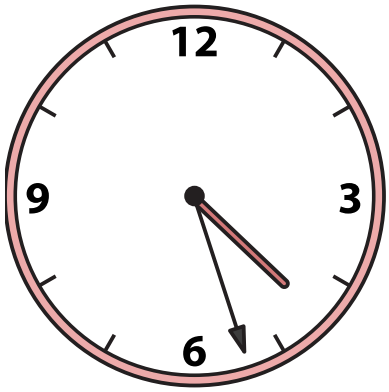

5)

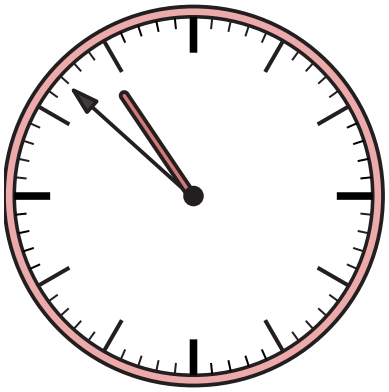

10:52

6)

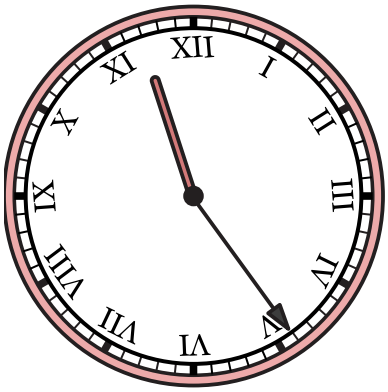

11:24

7) 4:22

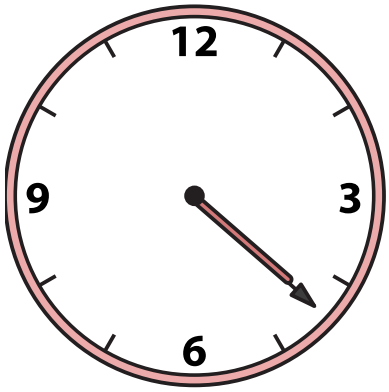

8) 5:44

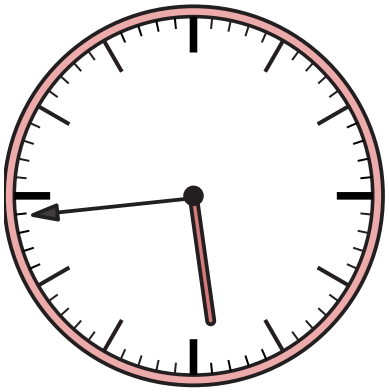

9)

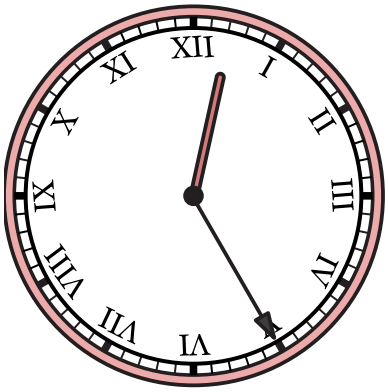

12:25

1-9	89	78	67	56	44	33	22	11	0

Uhren erstellen Name:

Zeichne den Stunden- und den Minutenzeiger auf die Uhr, sodass er die angezeigte Zeit darstellt.

1) 1:37

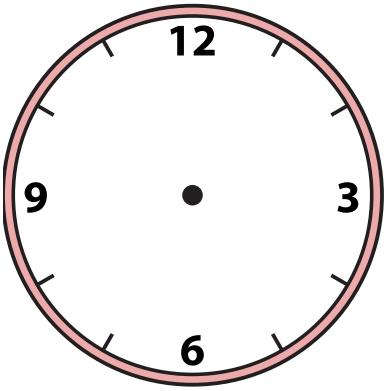

2) 8:21

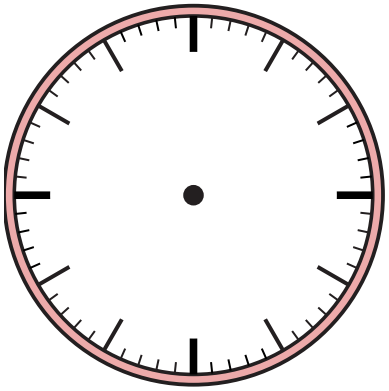

3) 1:12

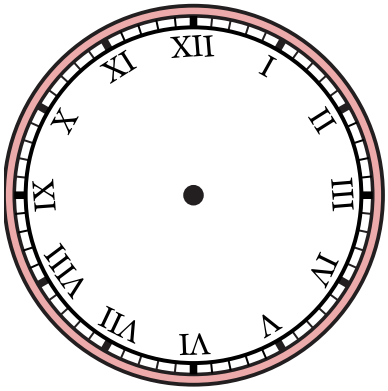

4)

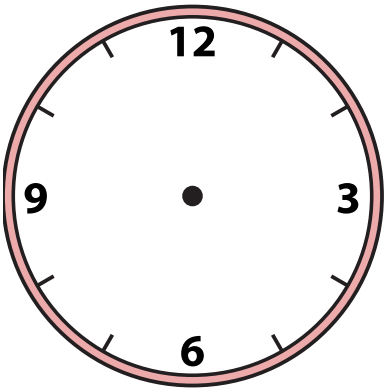

12:42

5) 4:16

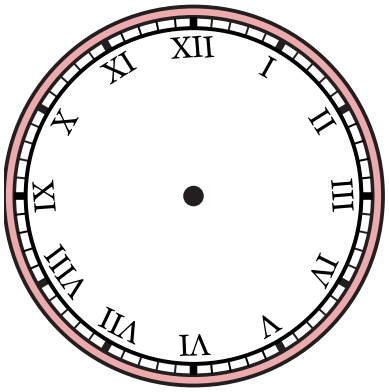

6)

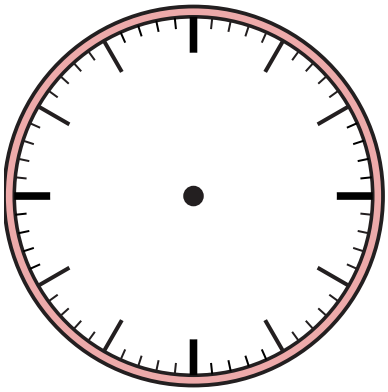

10:18

7) 6:57

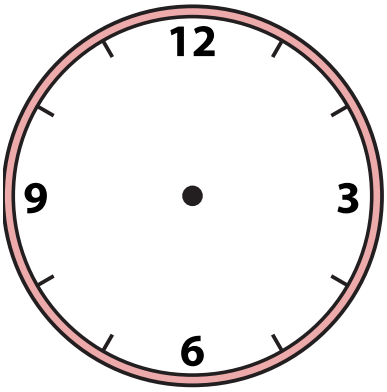

8) 2:58

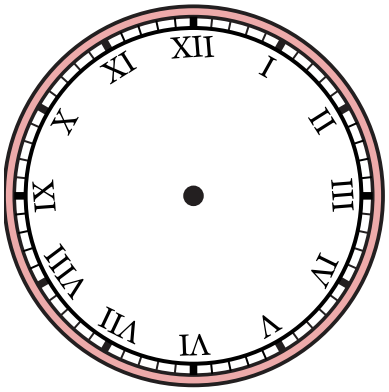

9) 4:29

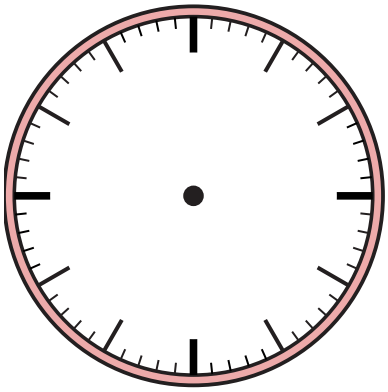

1-9	89	78	67	56	44	33	22	11	0

Zeichne den Stunden- und den Minutenzeiger auf die Uhr, sodass er die angezeigte Zeit darstellt.

1) 1:37

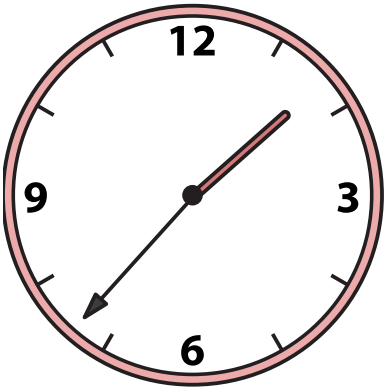

2) 8:21

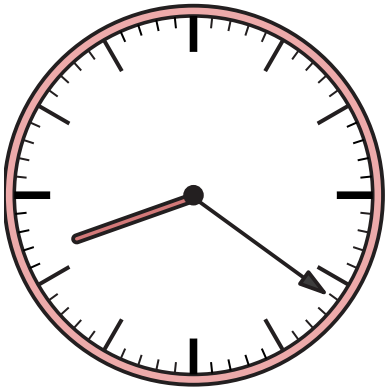

3) 1:12

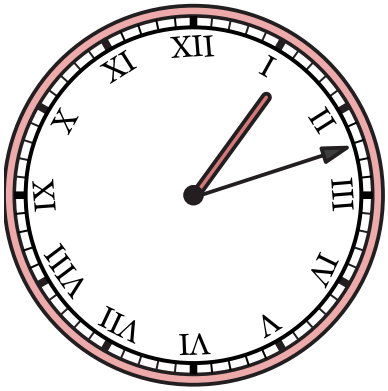

4)

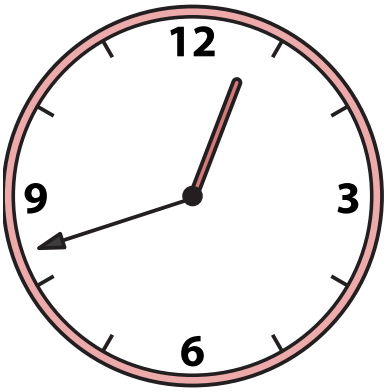

12:42

5) 4:16

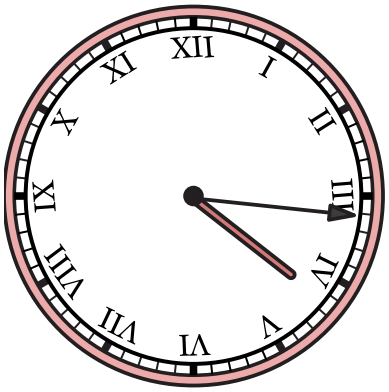

6)

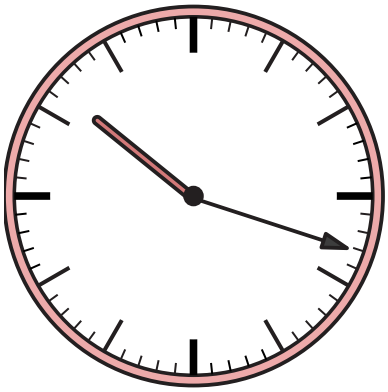

10:18

7) 6:57

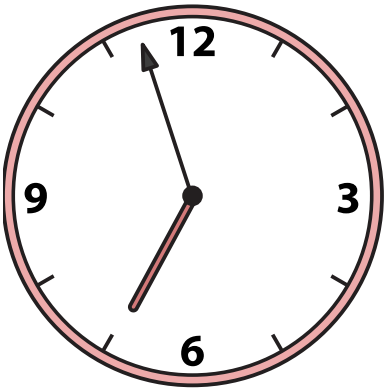

8) 2:58

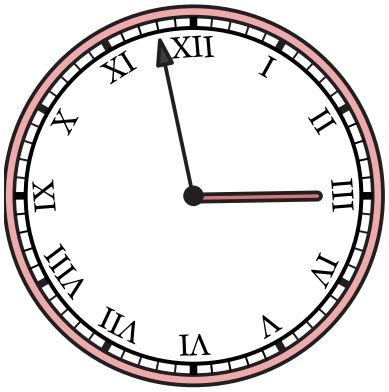

9) 4:29

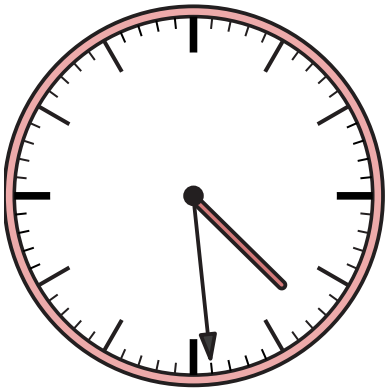

1-9	89	78	67	56	44	33	22	11	0

Uhren erstellen Name:

Zeichne den Stunden- und den Minutenzeiger auf die Uhr, sodass er die angezeigte Zeit darstellt.

1) 6:08

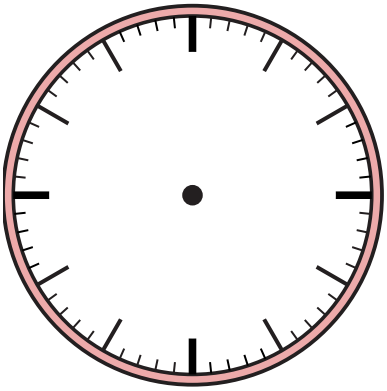

2)

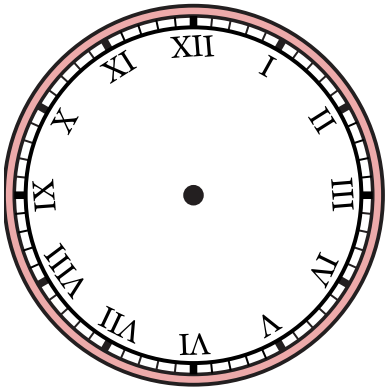

11:41

3)

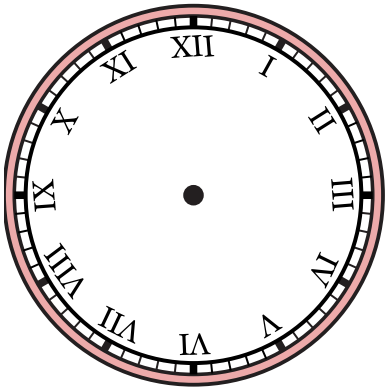

12:25

4) 9:18

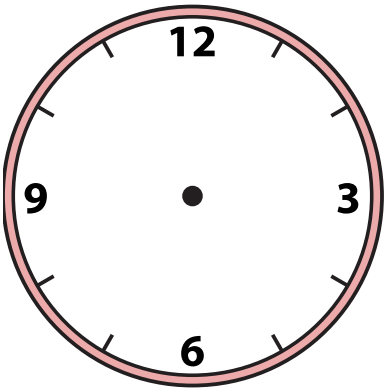

5)

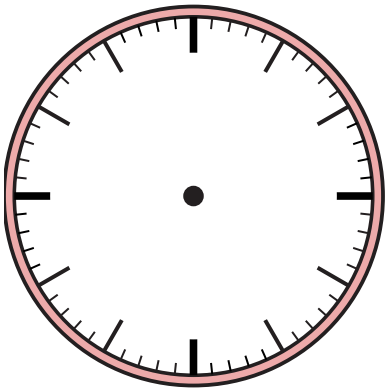

12:04

6) 6:06

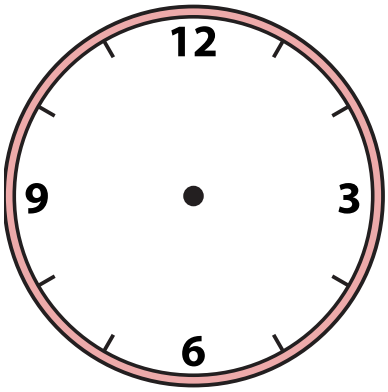

7)

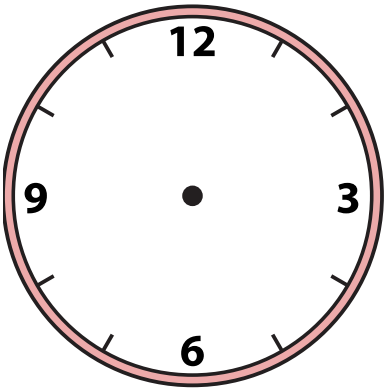

10:30

8) 3:05

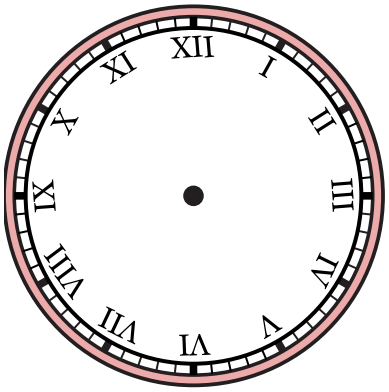

9)

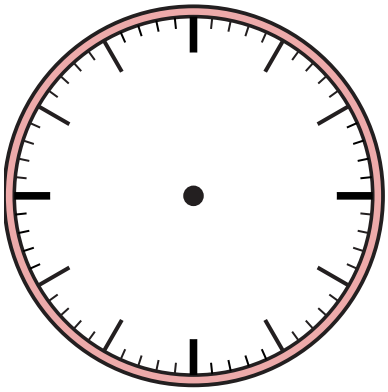

11:15

1-9	89	78	67	56	44	33	22	11	0

Zeichne den Stunden- und den Minutenzeiger auf die Uhr, sodass er die angezeigte Zeit darstellt.

1) 6:08

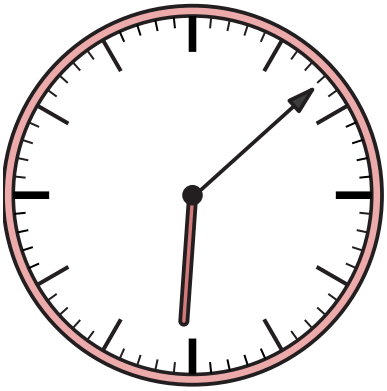

2)

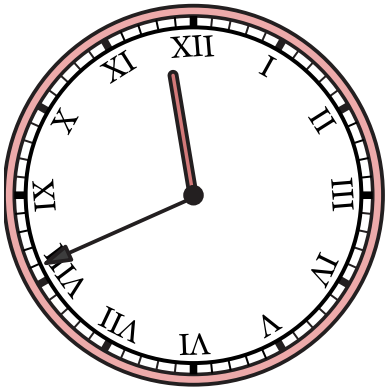

11:41

3)

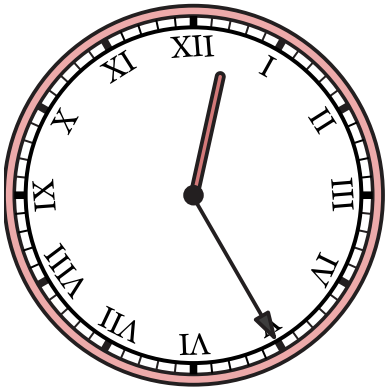

12:25

4) 9:18

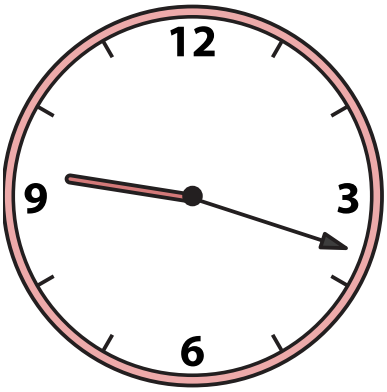

5)

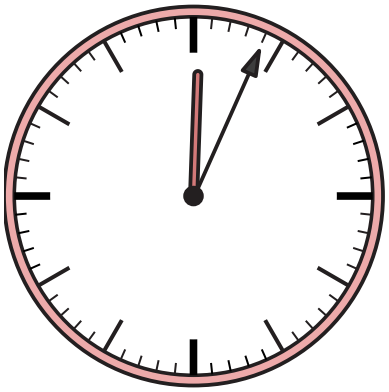

12:04

6) 6:06

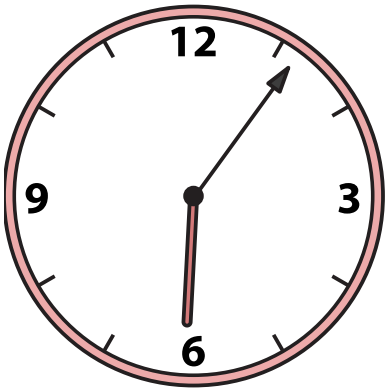

7)

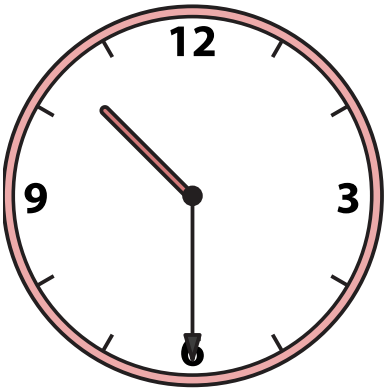

10:30

8) 3:05

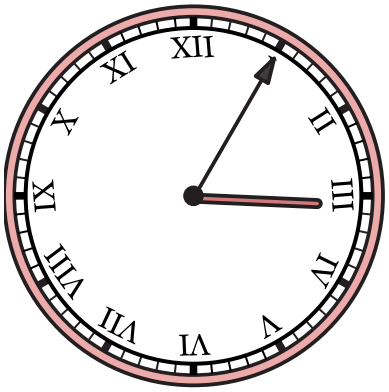

9)

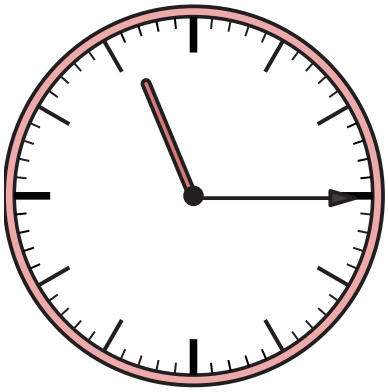

11:15

1-9	89	78	67	56	44	33	22	11	0

Zeichne den Stunden- und den Minutenzeiger auf die Uhr, sodass er die angezeigte Zeit darstellt.

1)

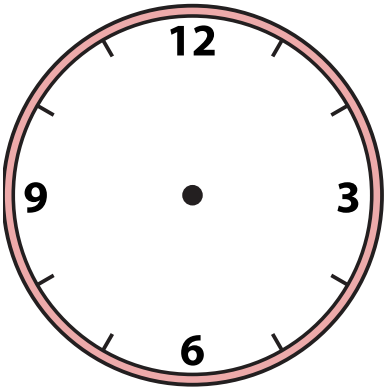

12:22

2) 6:44

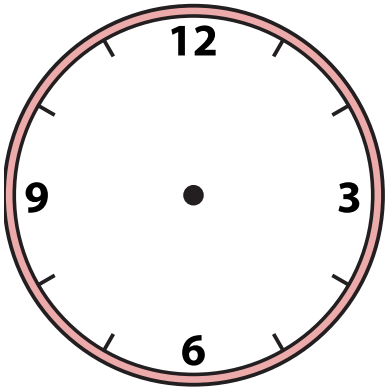

3) 7:18

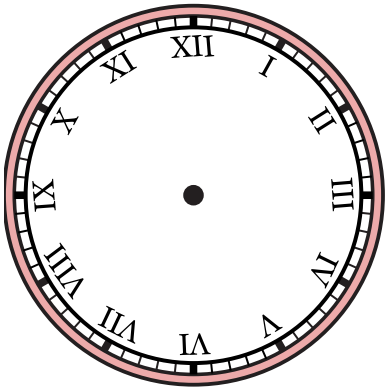

4) 8:51

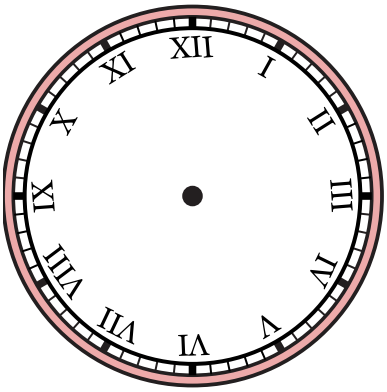

5) 2:09

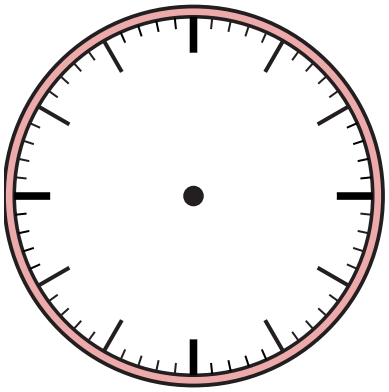

6) 2:03

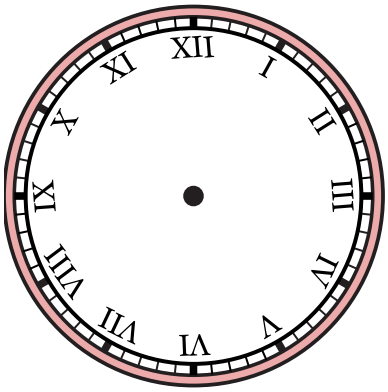

7)

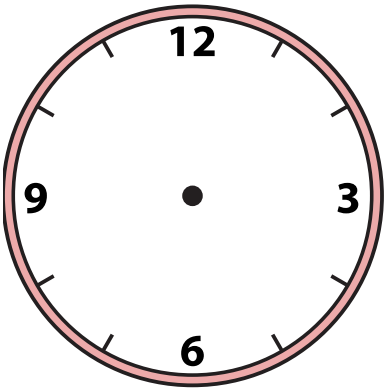

12:29

8) 2:35

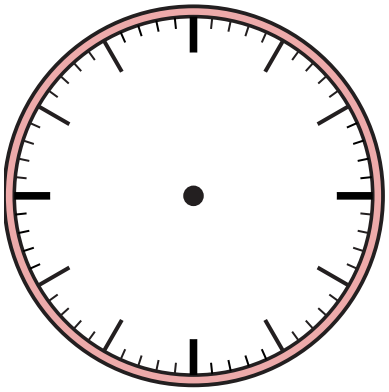

9) 9:31

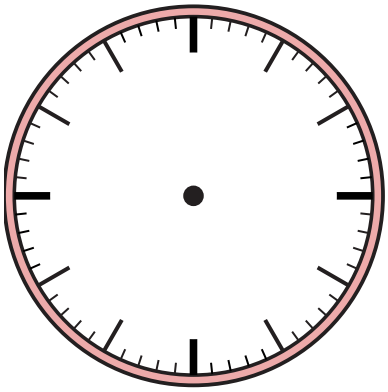

1-9	89	78	67	56	44	33	22	11	0

Zeichne den Stunden- und den Minutenzeiger auf die Uhr, sodass er die angezeigte Zeit darstellt.

1)

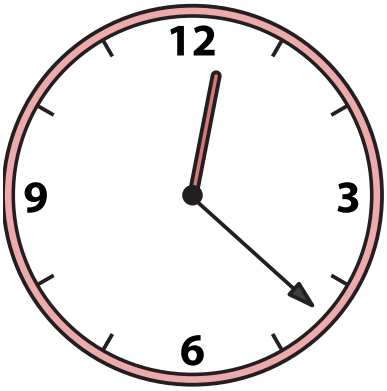

12:22

2) 6:44

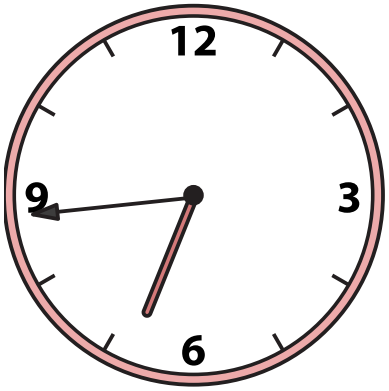

3) 7:18

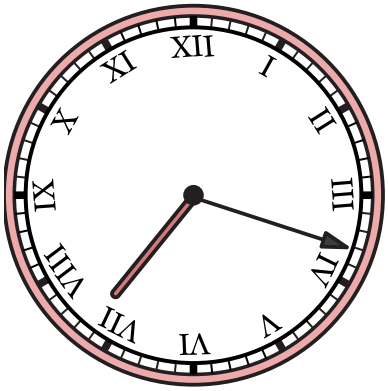

4) 8:51

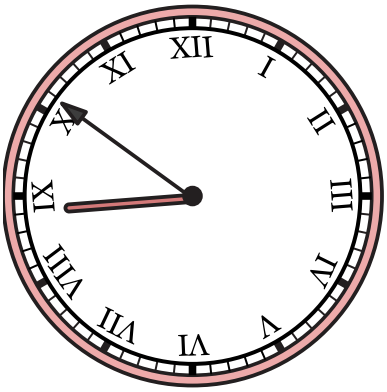

5) 2:09

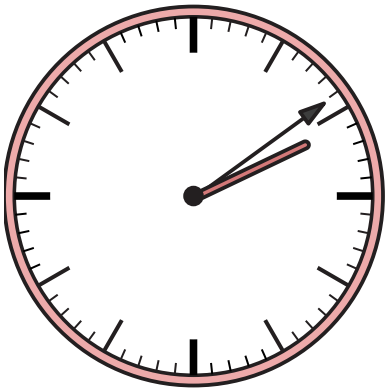

6) 2:03

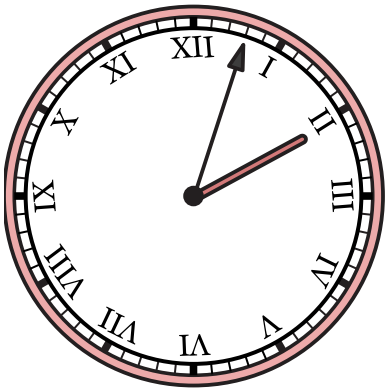

7)

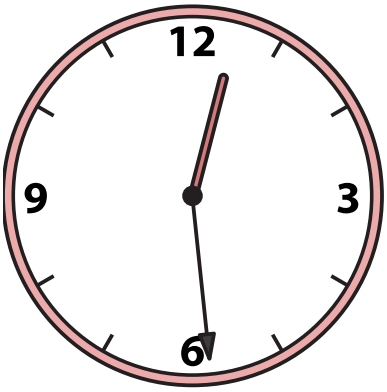

12:29

8) 2:35

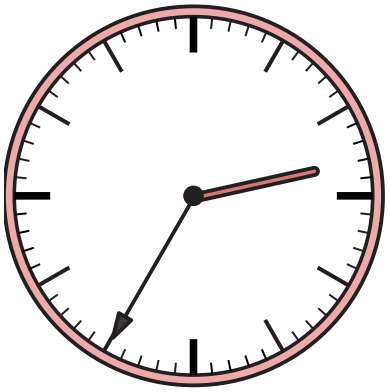

9) 9:31

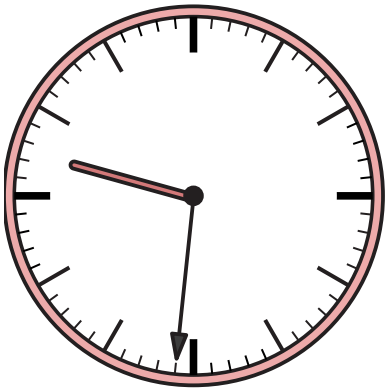

1-9	89	78	67	56	44	33	22	11	0

Uhren erstellen Name:

Zeichne den Stunden- und den Minutenzeiger auf die Uhr, sodass er die angezeigte Zeit darstellt.

1) 3:04

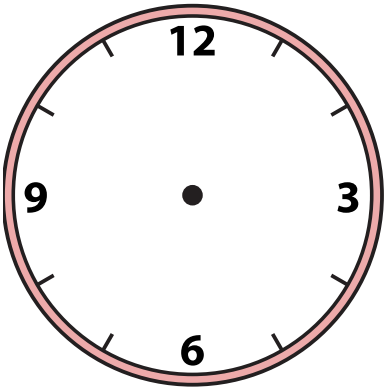

2)

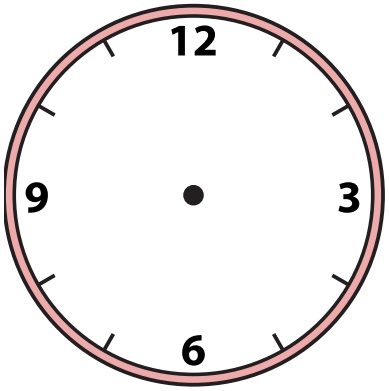

10:24

3) 5:57

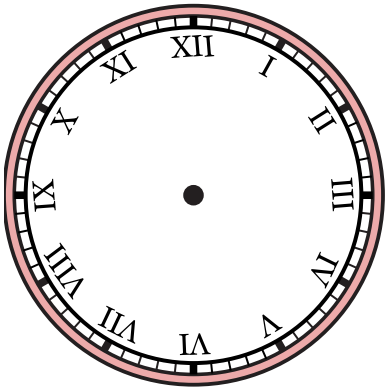

4) 7:54

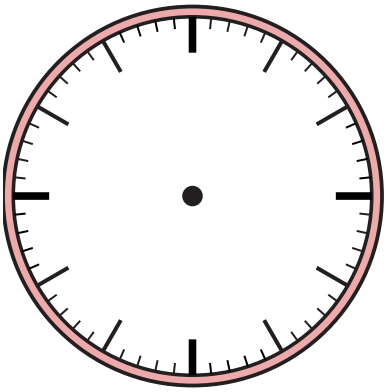

5)

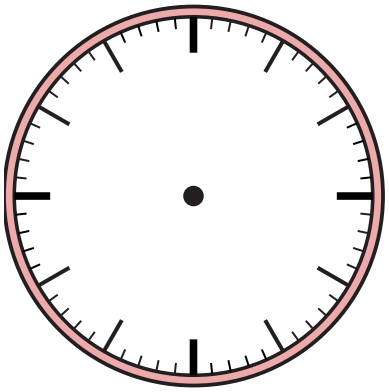

10:12

6) 2:29

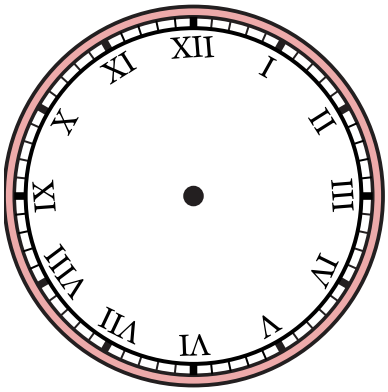

7) 7:00

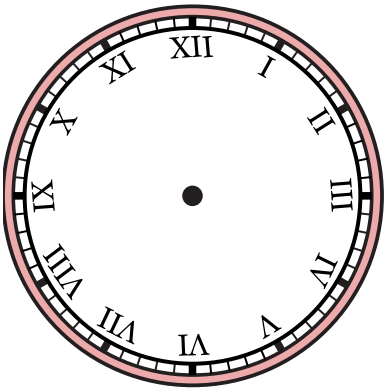

8) 9:28

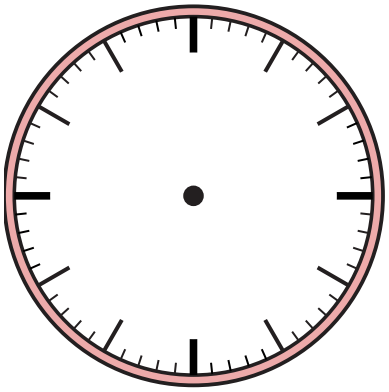

9) 1:13

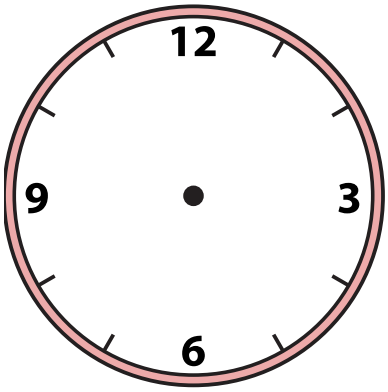

Zeichne den Stunden- und den Minutenzeiger auf die Uhr, sodass er die angezeigte Zeit darstellt.

1) 3:04

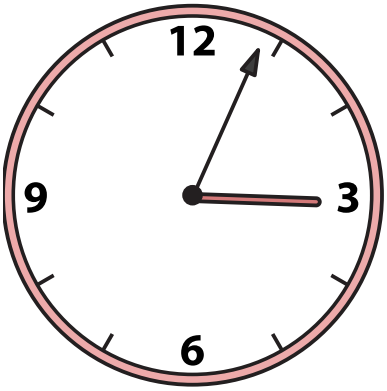

2)

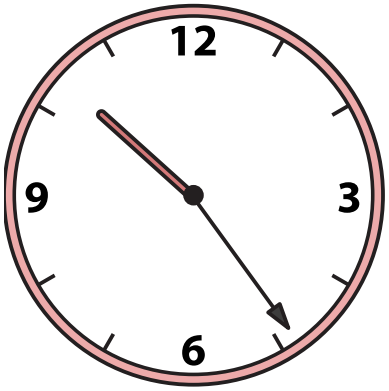

10:24

3) 5:57

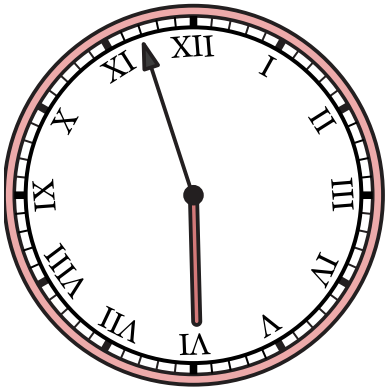

4) 7:54

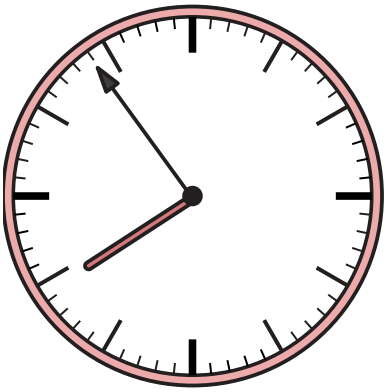

5)

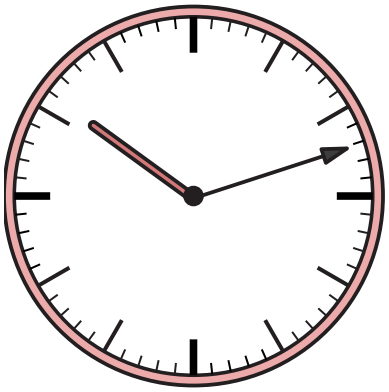

10:12

6) 2:29

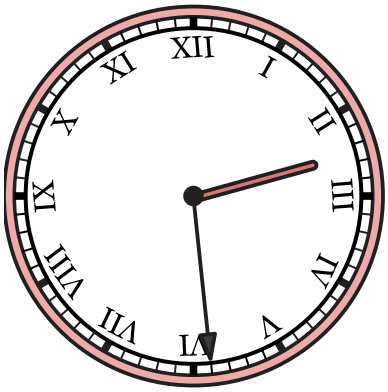

7) 7:00

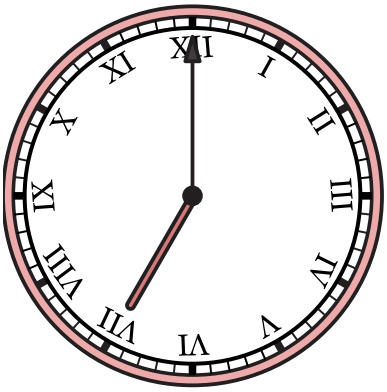

8) 9:28

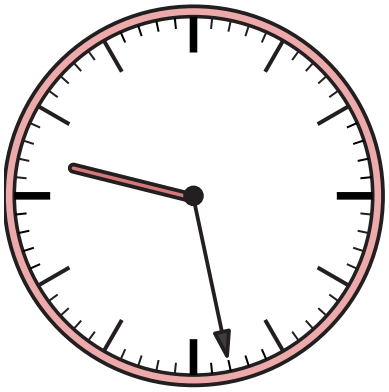

9) 1:13

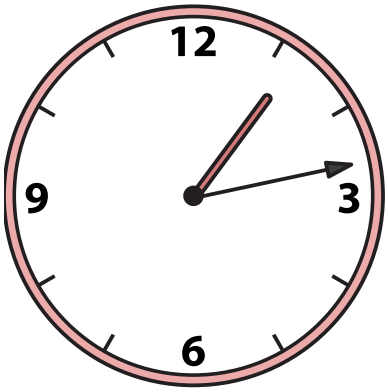

1-9	89	78	67	56	44	33	22	11	0

Uhren erstellen Name:

Zeichne den Stunden- und den Minutenzeiger auf die Uhr, sodass er die angezeigte Zeit darstellt.

1)

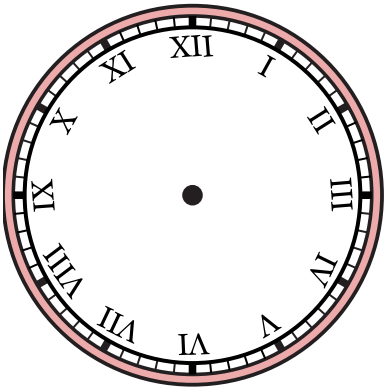

12:14

2) 9:35

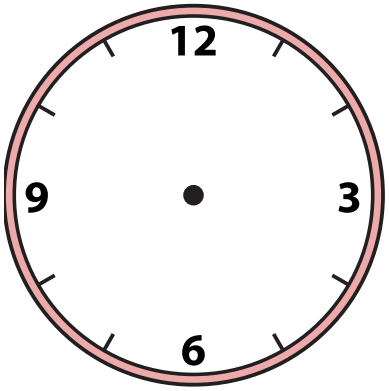

3) 8:53

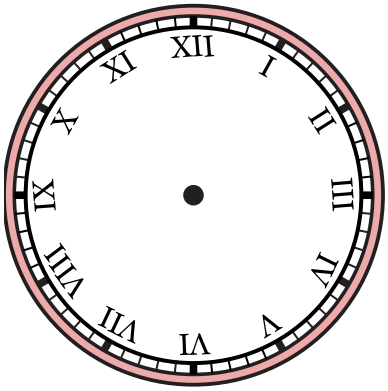

4) 2:53

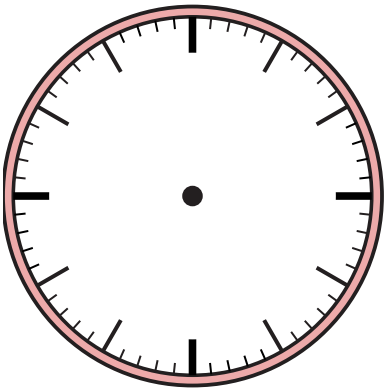

5)

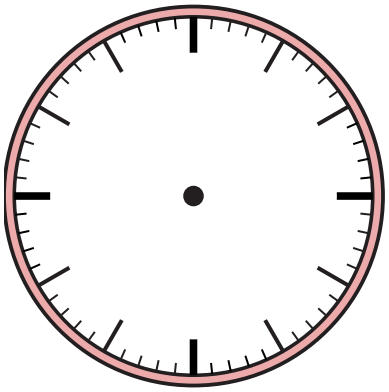

10:59

6) 4:43

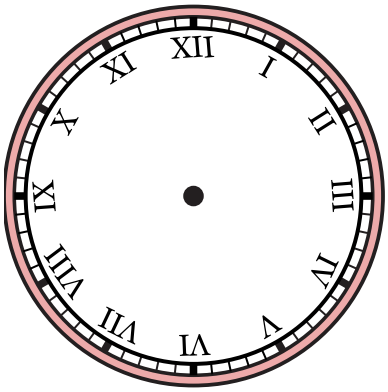

7) 5:53

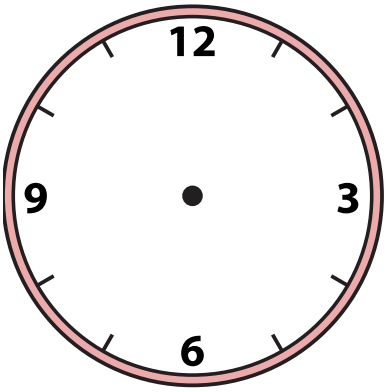

8)

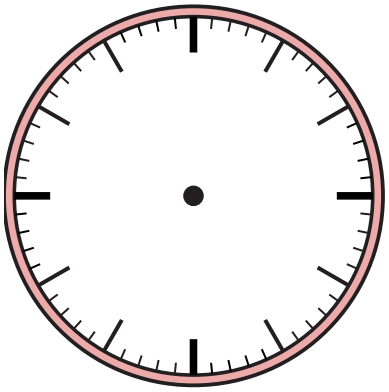

11:39

9) 9:46

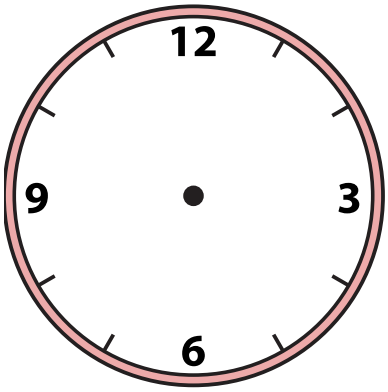

1-9	89	78	67	56	44	33	22	11	0

Zeichne den Stunden- und den Minutenzeiger auf die Uhr, sodass er die angezeigte Zeit darstellt.

1)

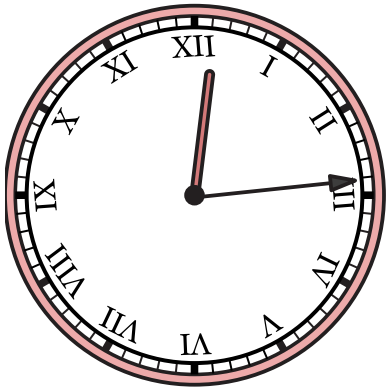

12:14

2) 9:35

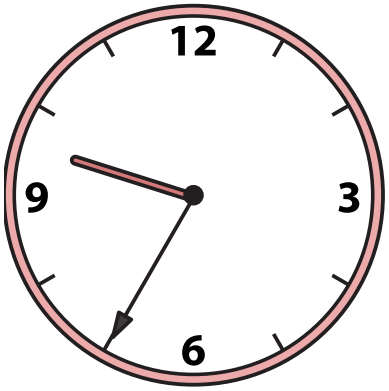

3) 8:53

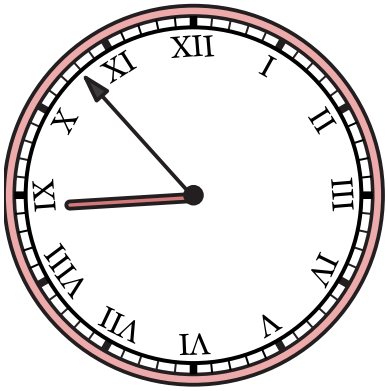

4) 2:53

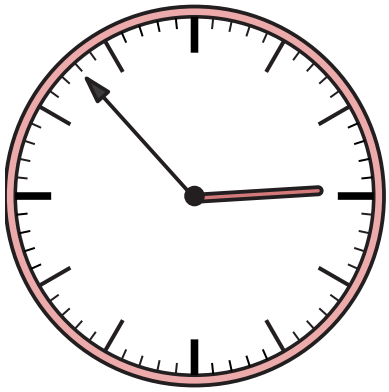

5)

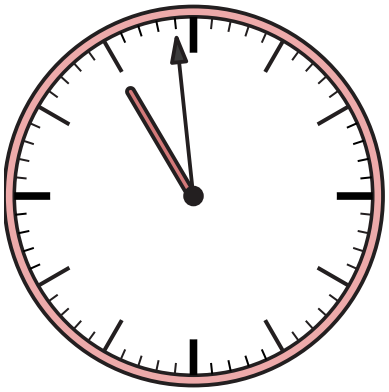

10:59

6) 4:43

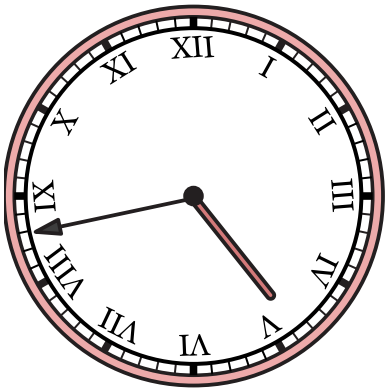

7) 5:53

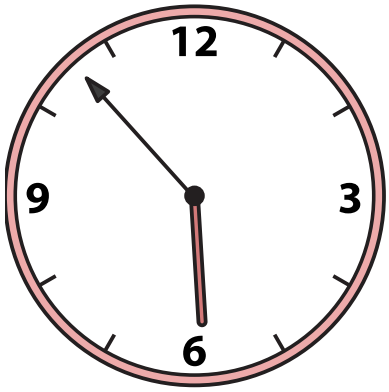

8)

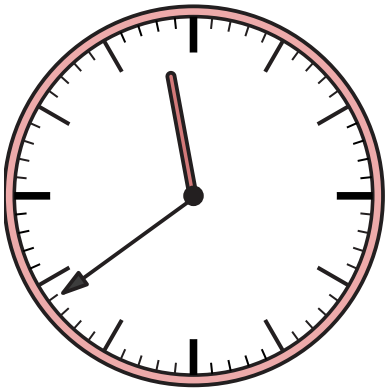

11:39

9) 9:46

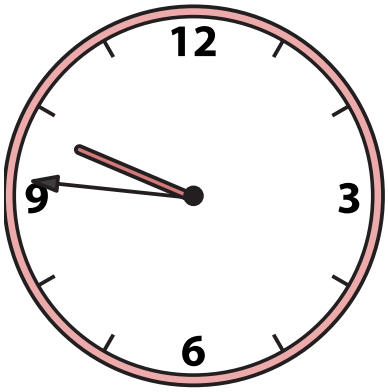

1-9	89	78	67	56	44	33	22	11	0

Uhren erstellen Name:

Zeichne den Stunden- und den Minutenzeiger auf die Uhr, sodass er die angezeigte Zeit darstellt.

1) 3:45

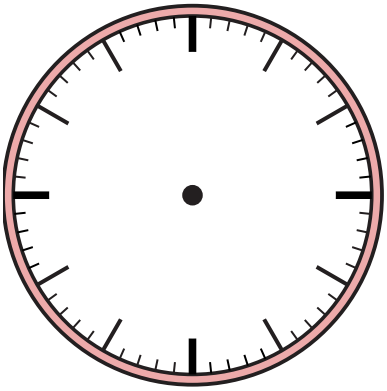

2) 3:13

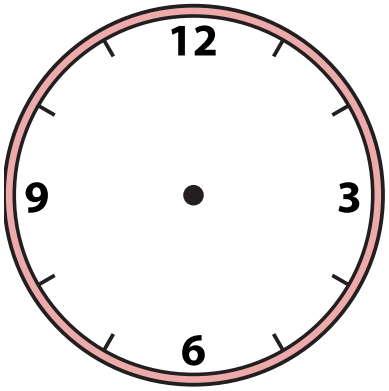

3) 4:41

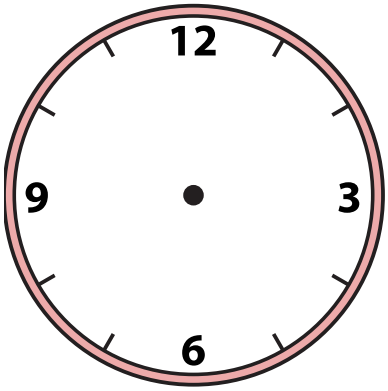

4) 8:34

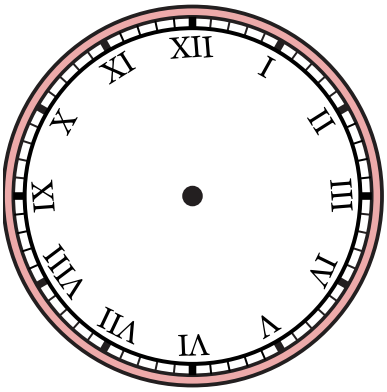

5) 1:47

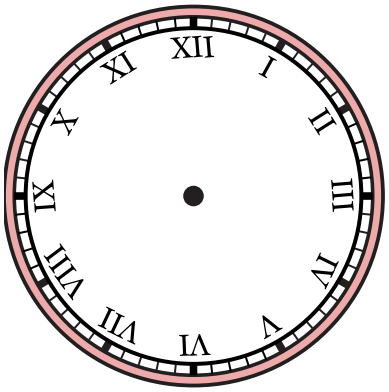

6) 9:20

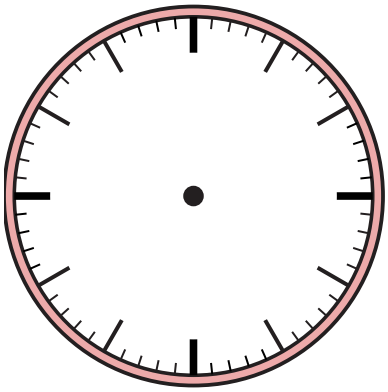

7) 7:22

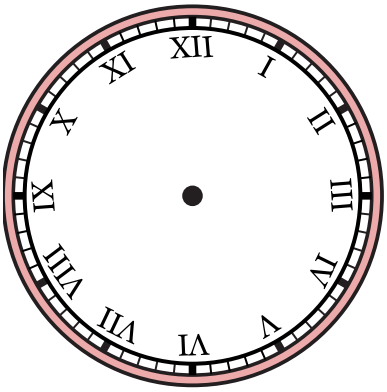

8) 4:56

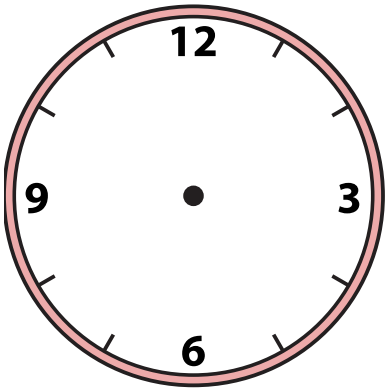

9) 5:13

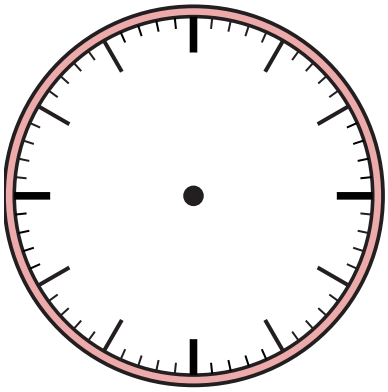

1-9	89	78	67	56	44	33	22	11	0

Zeichne den Stunden- und den Minutenzeiger auf die Uhr, sodass er die angezeigte Zeit darstellt.

1) 3:45

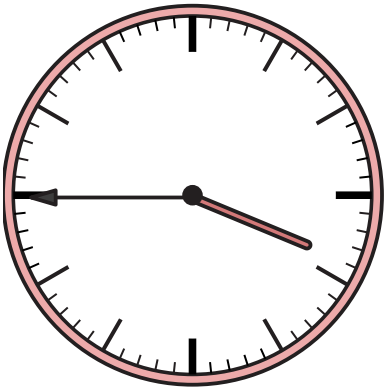

2) 3:13

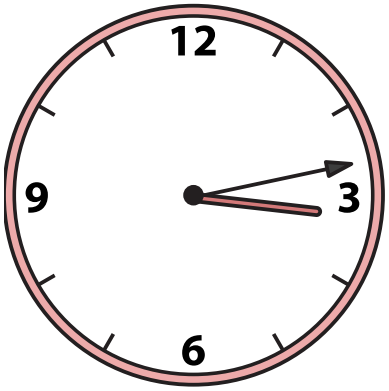

3) 4:41

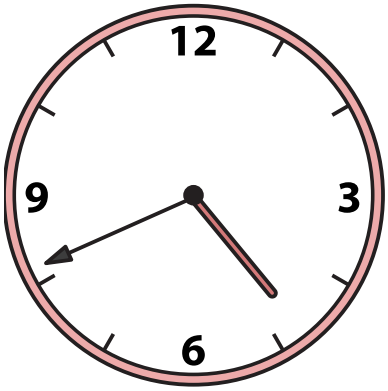

4) 8:34

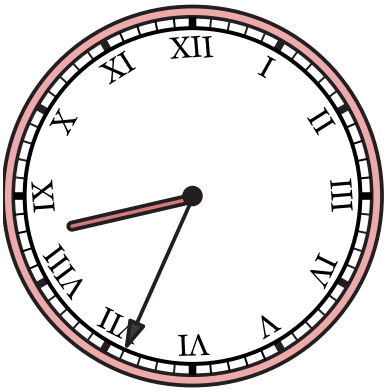

5) 1:47

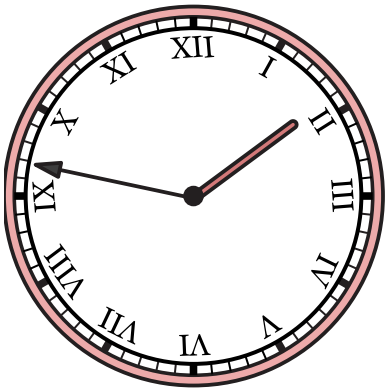

6) 9:20

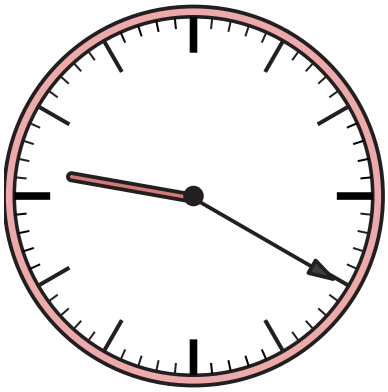

7) 7:22

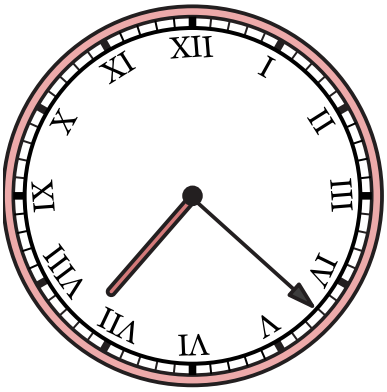

8) 4:56

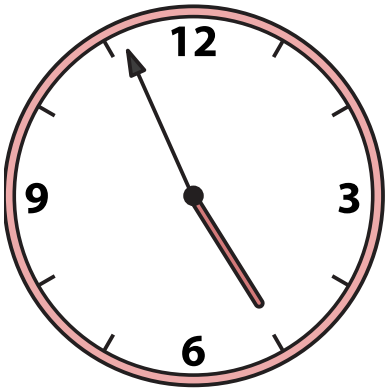

9) 5:13

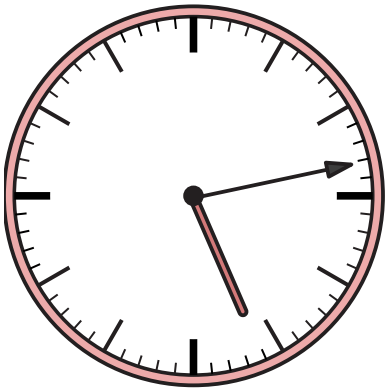

1-9	89	78	67	56	44	33	22	11	0

Uhren erstellen Name:

Zeichne den Stunden- und den Minutenzeiger auf die Uhr, sodass er die angezeigte Zeit darstellt.

1)

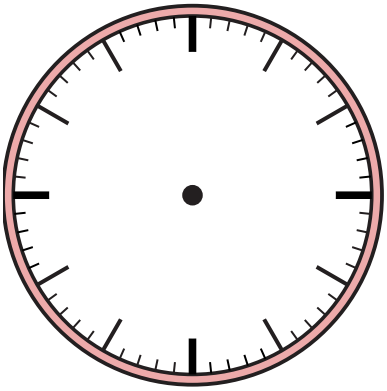

11:55

2) 7:15

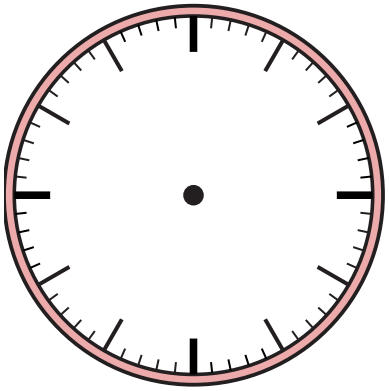

3) 8:15

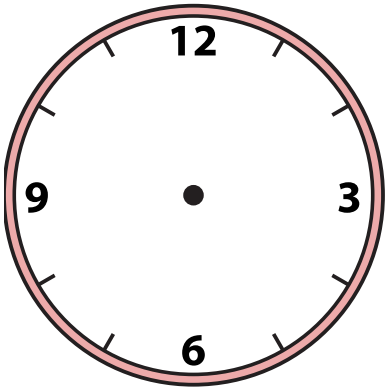

4)

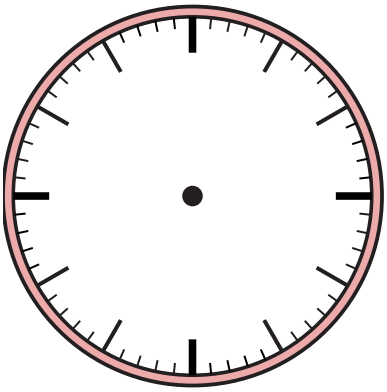

10:17

5) 8:29

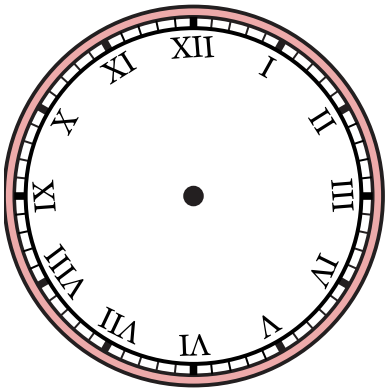

6) 2:09

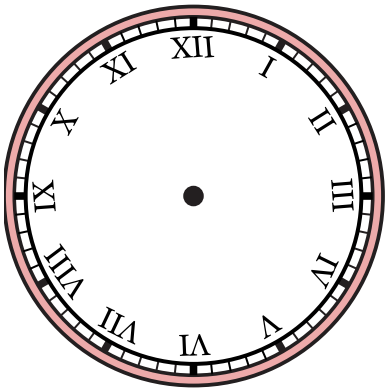

7)

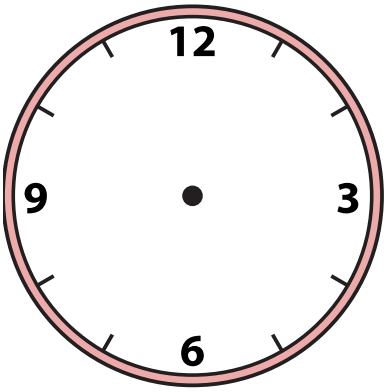

12:43

8) 4:16

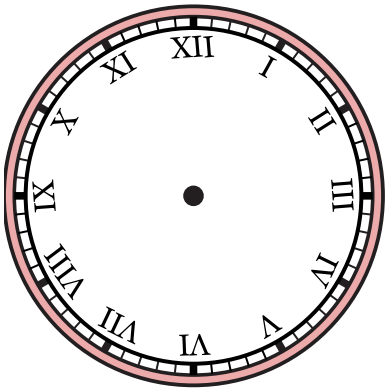

9)

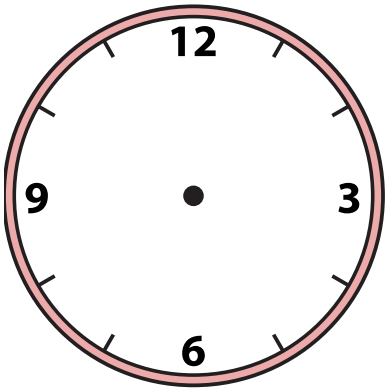

12:50

1-9	89	78	67	56	44	33	22	11	0

Zeichne den Stunden- und den Minutenzeiger auf die Uhr, sodass er die angezeigte Zeit darstellt.

1)

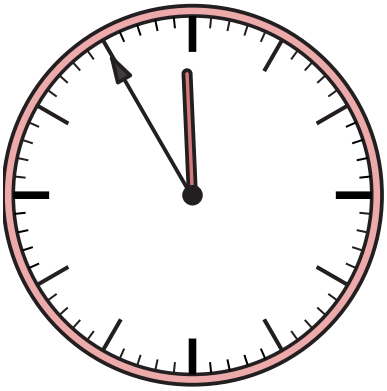

11:55

2) 7:15

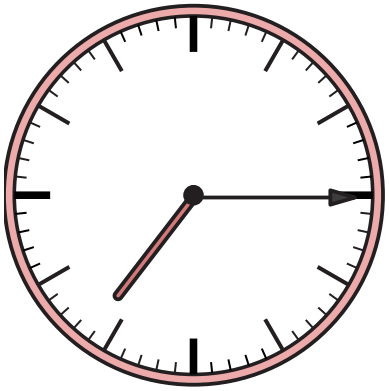

3) 8:15

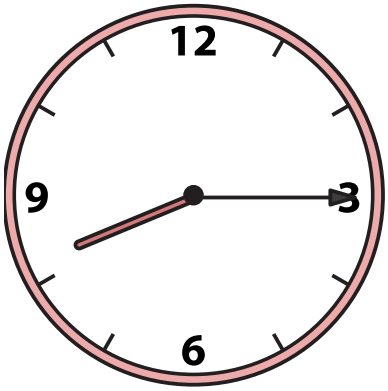

4)

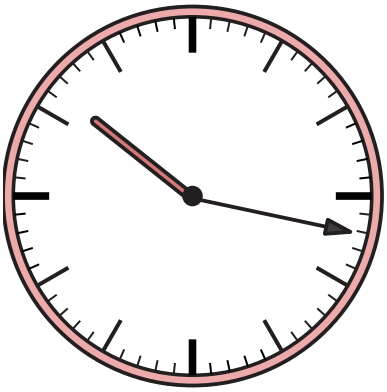

10:17

5) 8:29

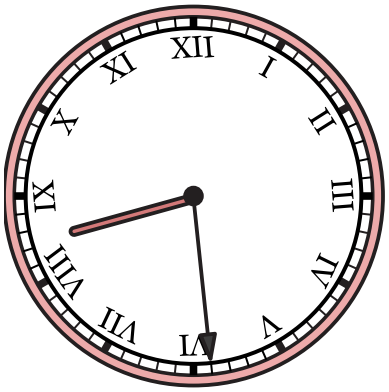

6) 2:09

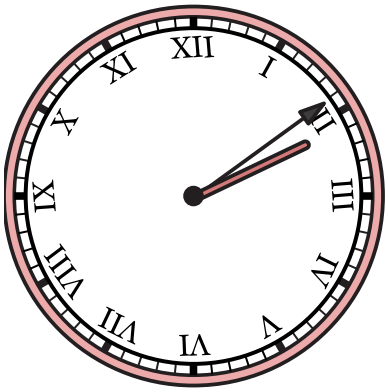

7)

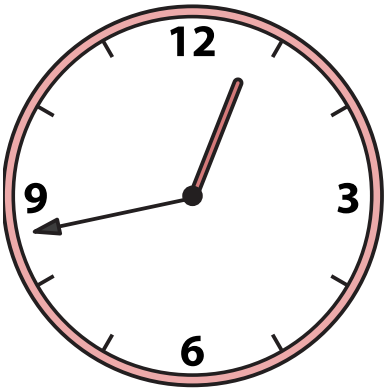

12:43

8) 4:16

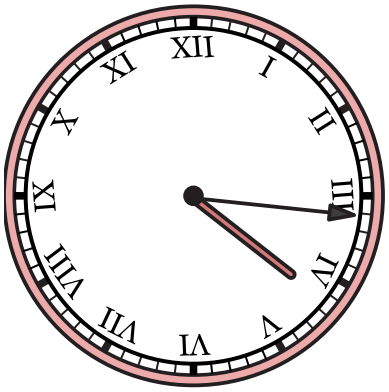

9)

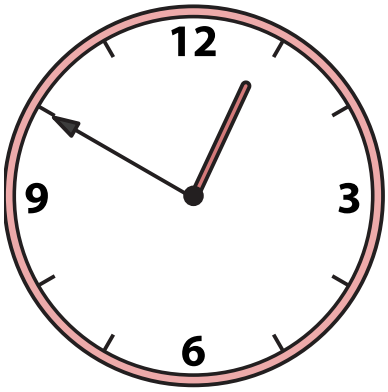

12:50

1-9	89	78	67	56	44	33	22	11	0