Uhren erstellen Name:

Zeichne den Stunden- und den Minutenzeiger auf die Uhr, sodass er die angezeigte Zeit darstellt.

1) 8:45

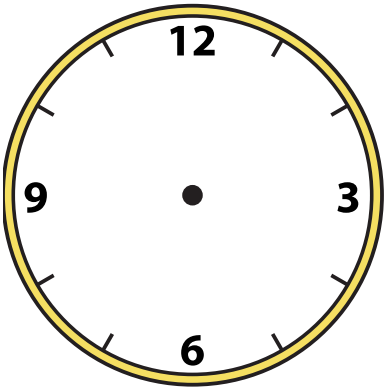

2) 4:45

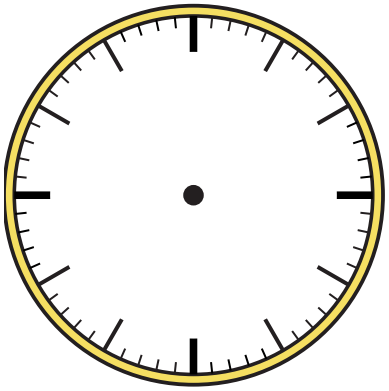

3)

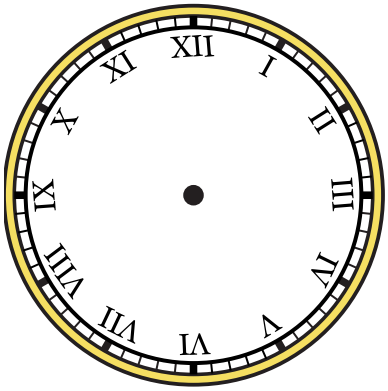

11:00

4) 9:15

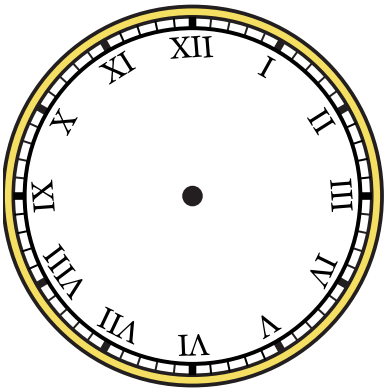

5) 2:30

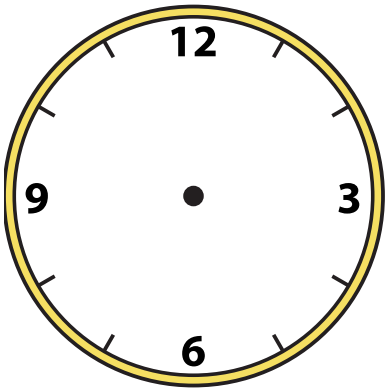

6)

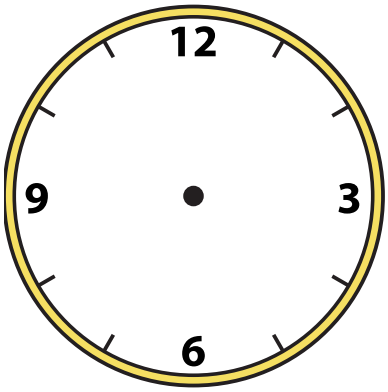

11:30

7) 5:00

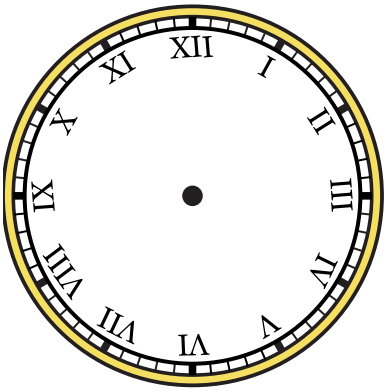

8) 2:15

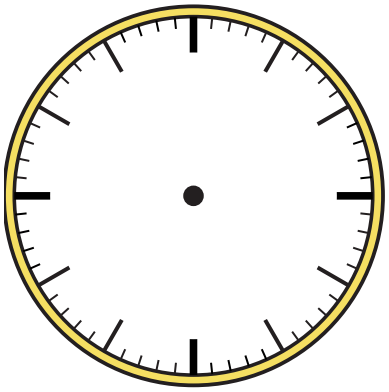

9)

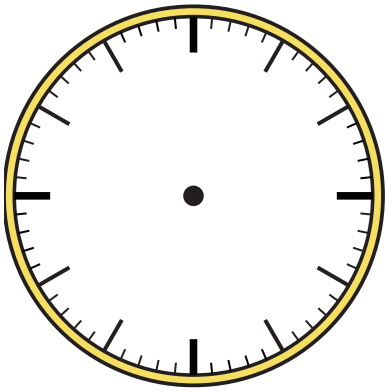

11:15

Uhren erstellen

Name: **Lösungsschlüssel**

Zeichne den Stunden- und den Minutenzeiger auf die Uhr, sodass er die angezeigte Zeit darstellt.

1) 8:45

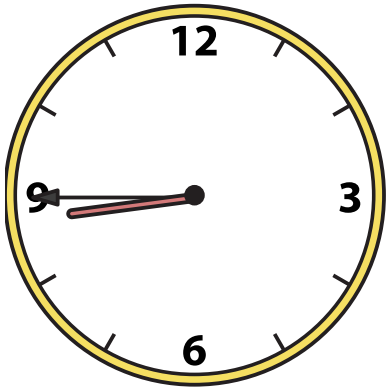

2) 4:45

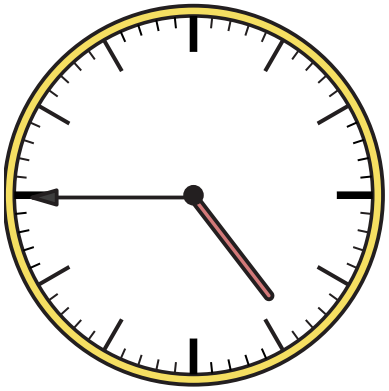

3)

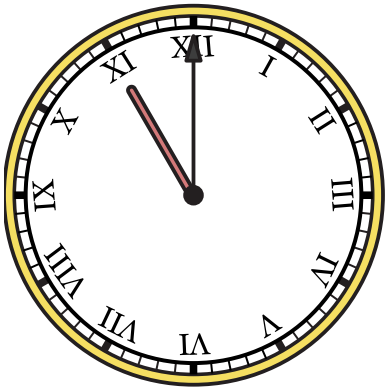

11:00

4) 9:15

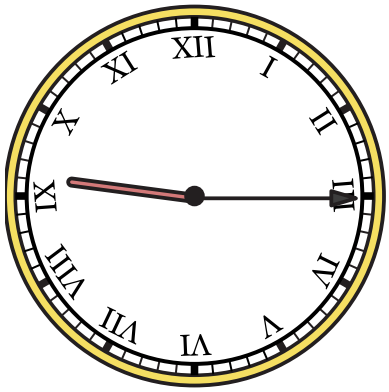

5) 2:30

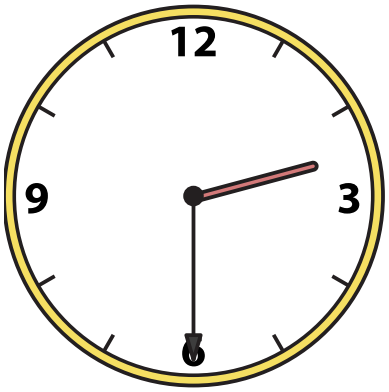

6)

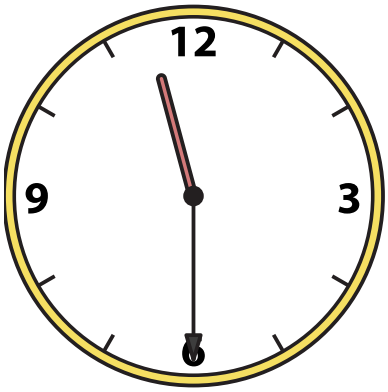

11:30

7) 5:00

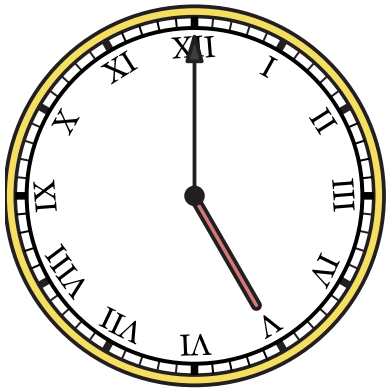

8) 2:15

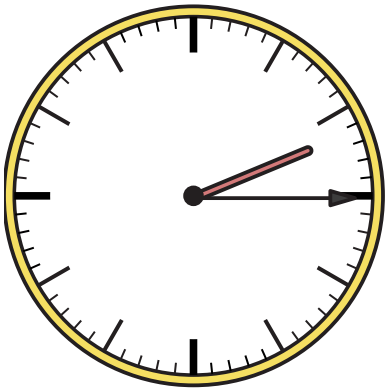

9)

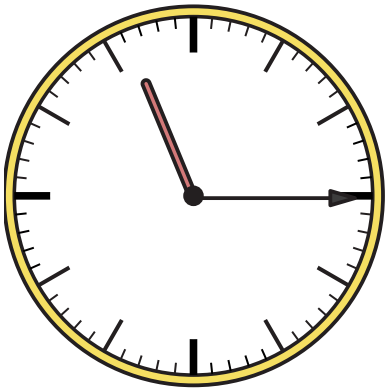

11:15