Uhren erstellen Name:

Zeichne den Stunden- und den Minutenzeiger auf die Uhr, sodass er die angezeigte Zeit darstellt.

1) 3:45

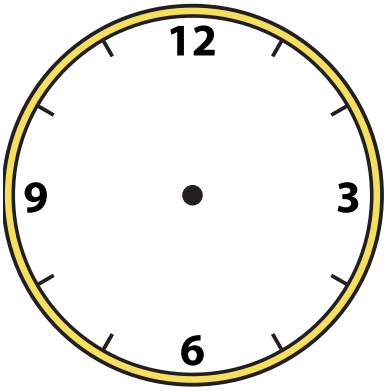

2) 5:30

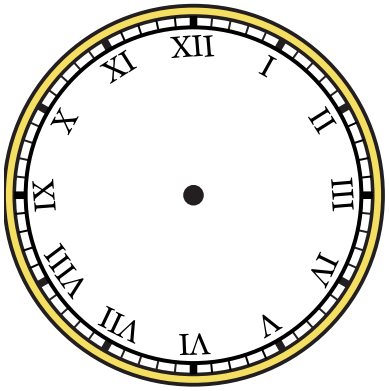

3) 5:45

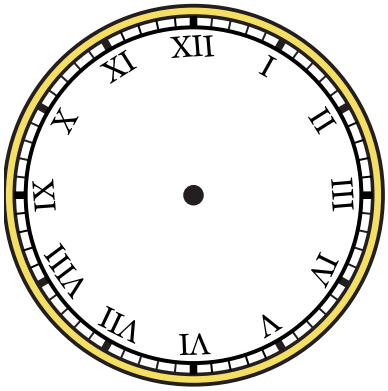

4) 5:00

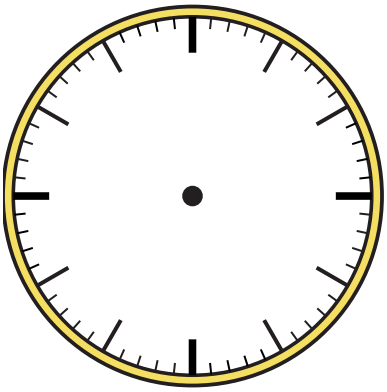

5)

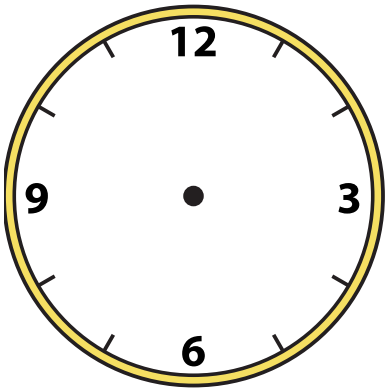

12:30

6) 4:00

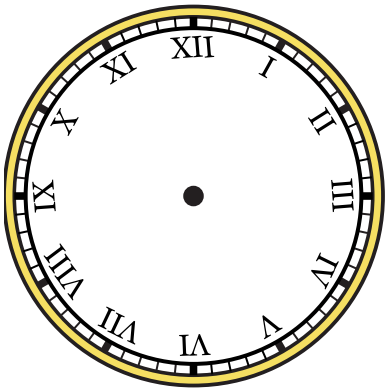

7) 8:00

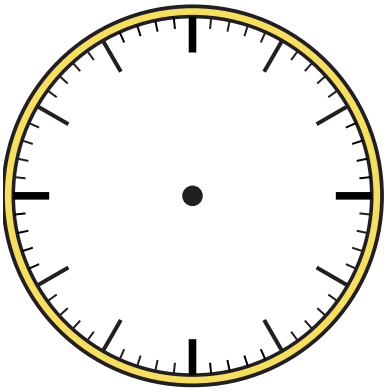

8)

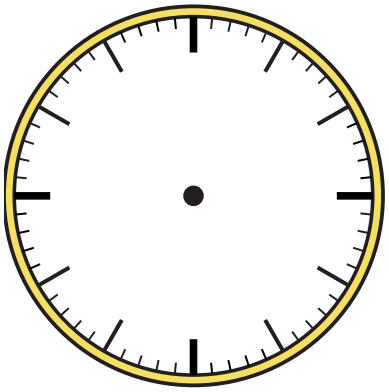

12:45

9) 6:30

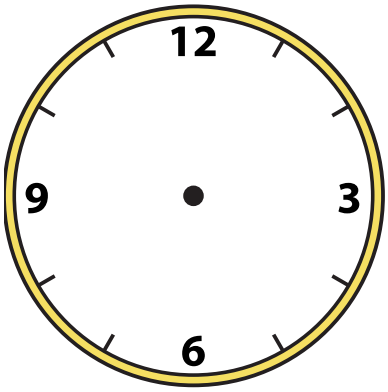

1-9	89	78	67	56	44	33	22	11	0

Uhren erstellen Name: **Lösungsschlüssel**

Zeichne den Stunden- und den Minutenzeiger auf die Uhr, sodass er die angezeigte Zeit darstellt.

1) 3:45

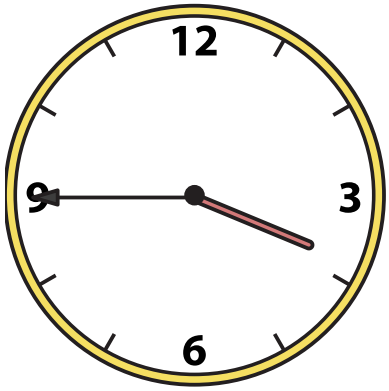

2) 5:30

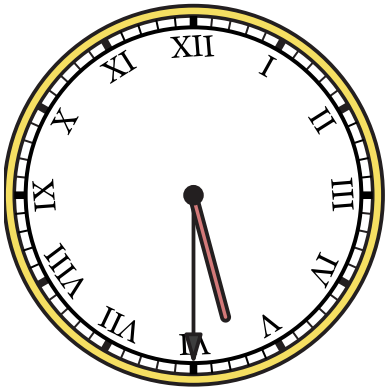

3) 5:45

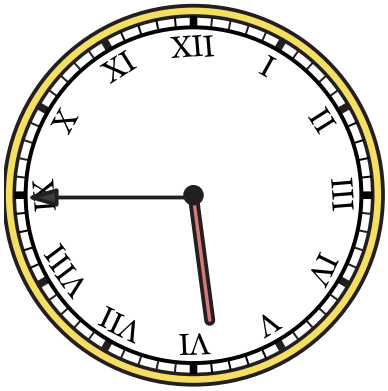

4) 5:00

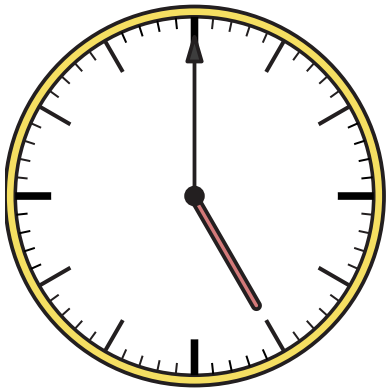

5)

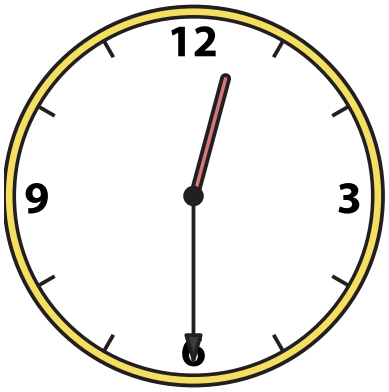

12:30

6) 4:00

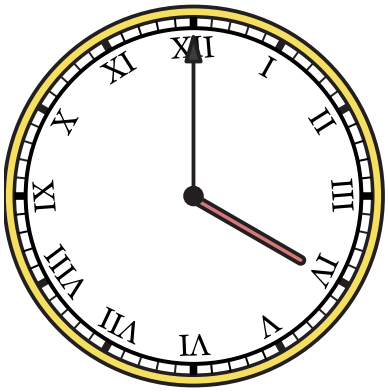

7) 8:00

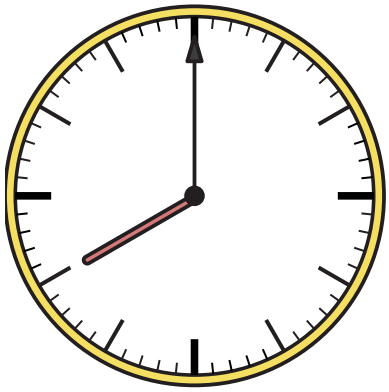

8)

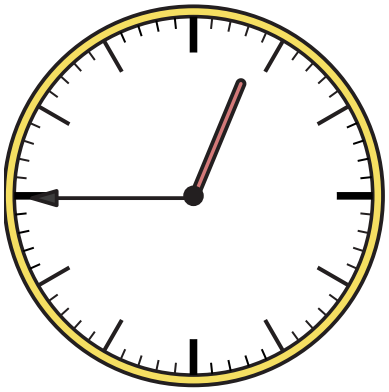

12:45

9) 6:30

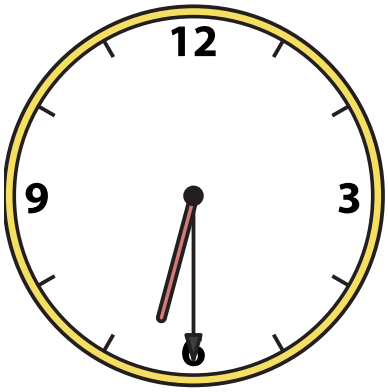

1-9	89	78	67	56	44	33	22	11	0

Uhren erstellen Name:

Zeichne den Stunden- und den Minutenzeiger auf die Uhr, sodass er die angezeigte Zeit darstellt.

1)

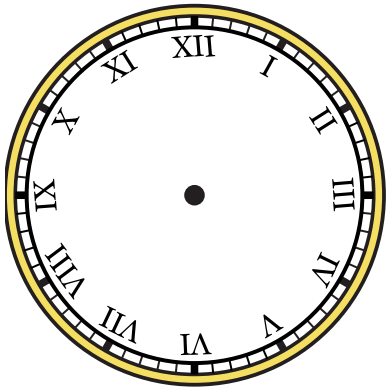

10:15

2) 1:45

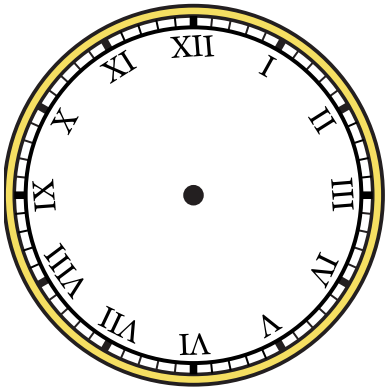

3) 6:30

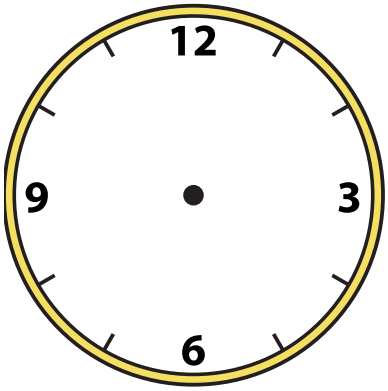

4) 5:30

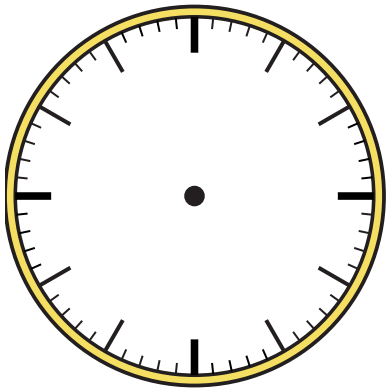

5) 7:45

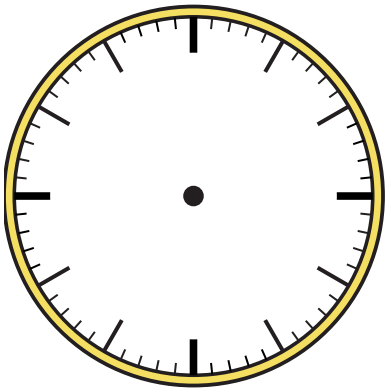

6)

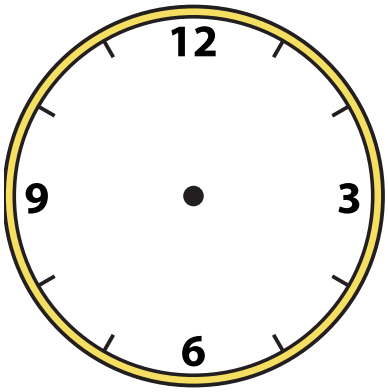

10:00

7) 1:00

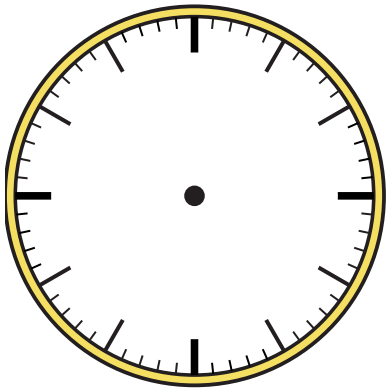

8)

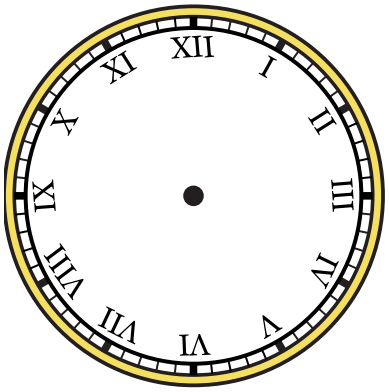

12:30

9) 9:15

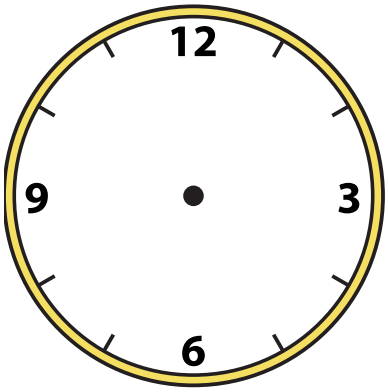

1-9	89	78	67	56	44	33	22	11	0

Zeichne den Stunden- und den Minutenzeiger auf die Uhr, sodass er die angezeigte Zeit darstellt.

1)

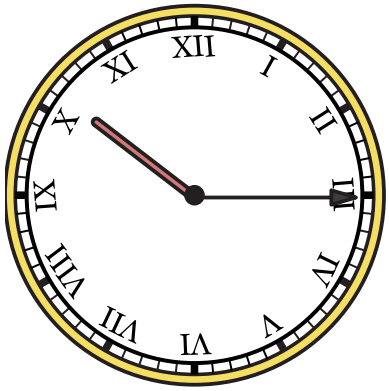

10:15

2) 1:45

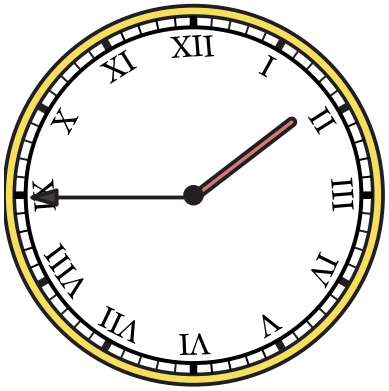

3) 6:30

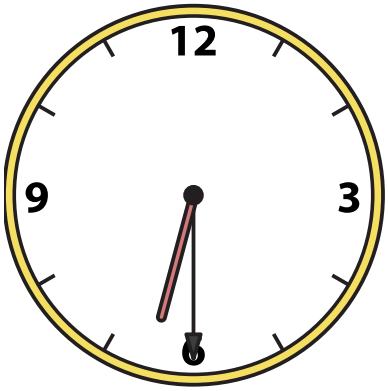

4) 5:30

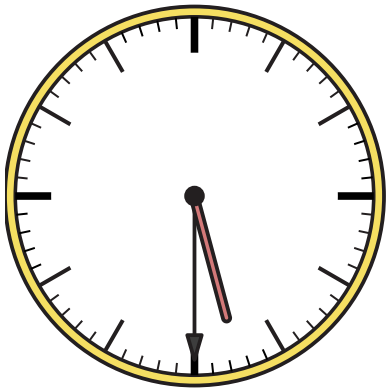

5) 7:45

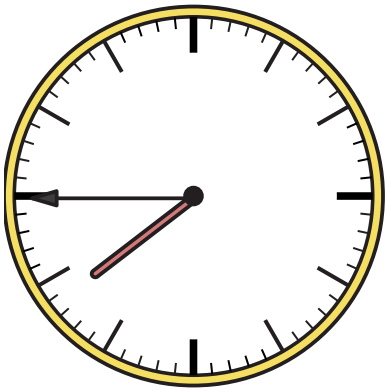

6)

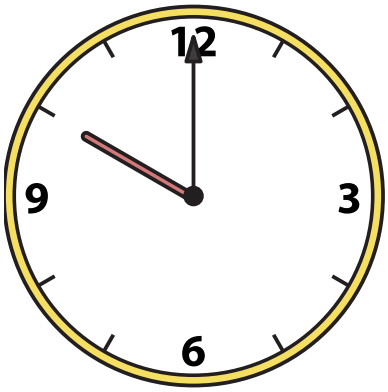

10:00

7) 1:00

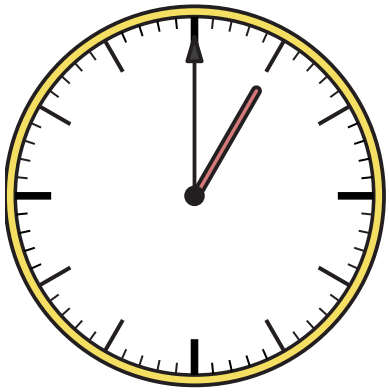

8)

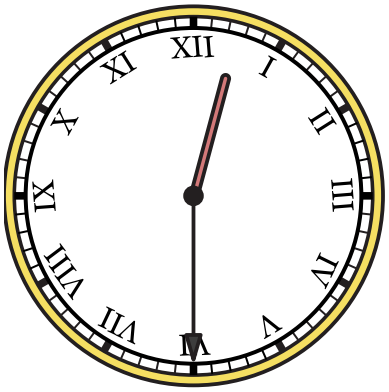

12:30

9) 9:15

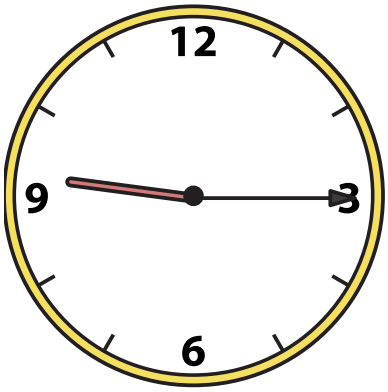

1-9	89	78	67	56	44	33	22	11	0

Uhren erstellen Name:

Zeichne den Stunden- und den Minutenzeiger auf die Uhr, sodass er die angezeigte Zeit darstellt.

1) 2:00

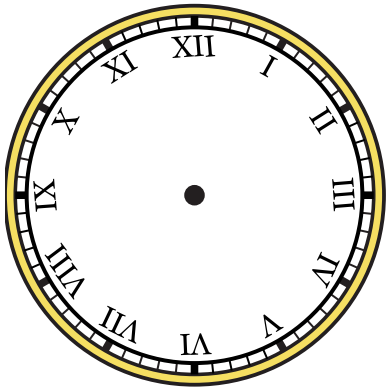

2) 2:30

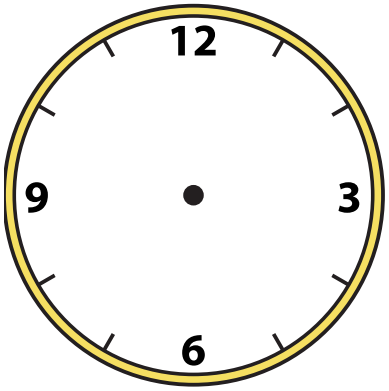

3) 8:15

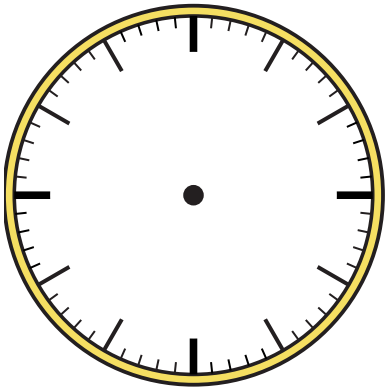

4) 4:30

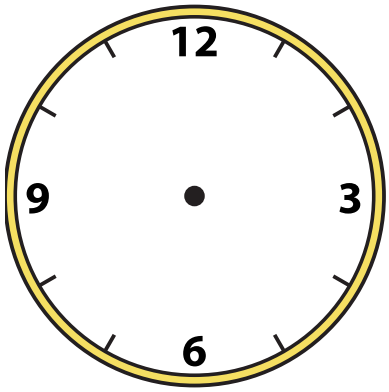

5)

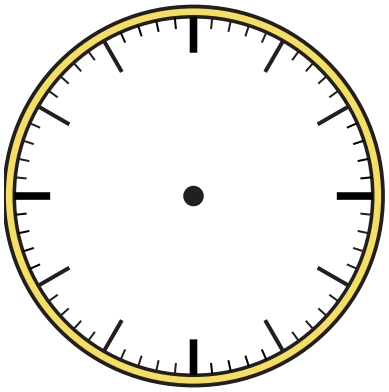

10:45

6)

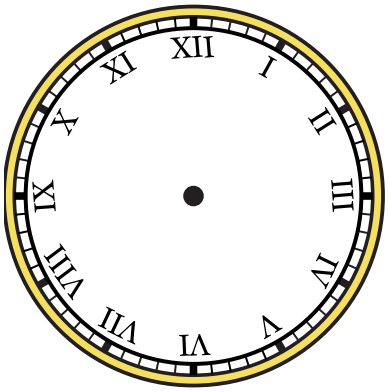

11:00

7) 4:00

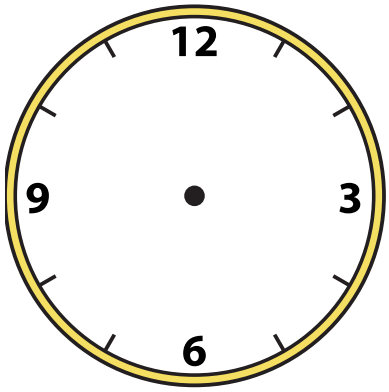

8) 5:15

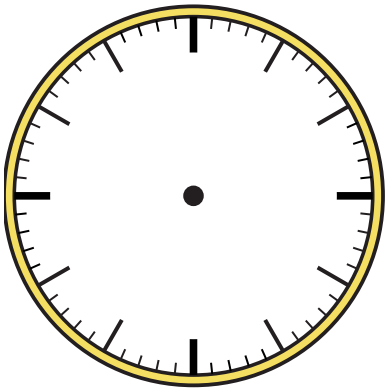

9)

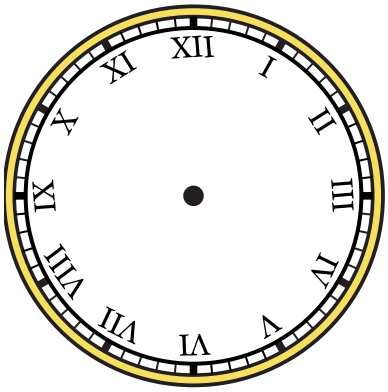

12:30

Zeichne den Stunden- und den Minutenzeiger auf die Uhr, sodass er die angezeigte Zeit darstellt.

1) 2:00

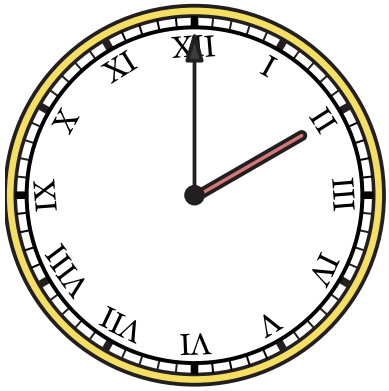

2) 2:30

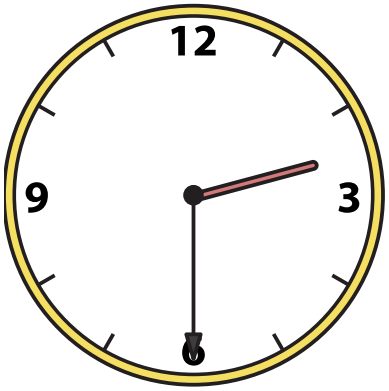

3) 8:15

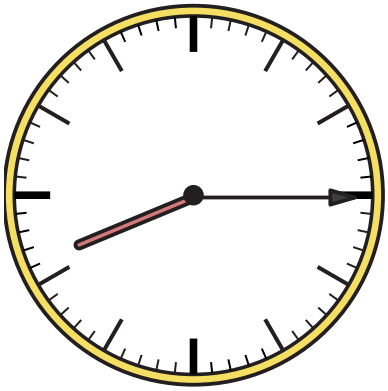

4) 4:30

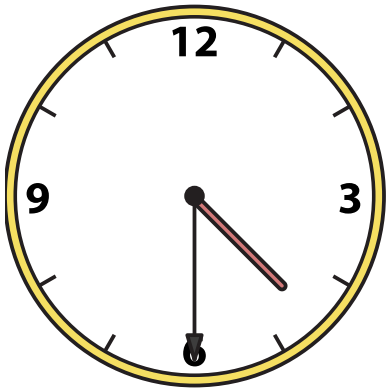

5)

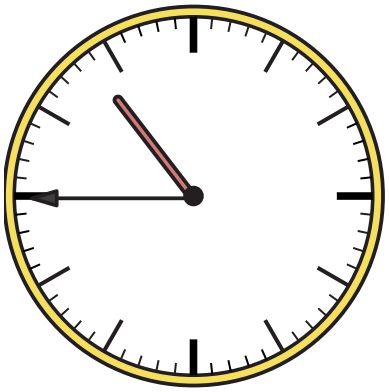

10:45

6)

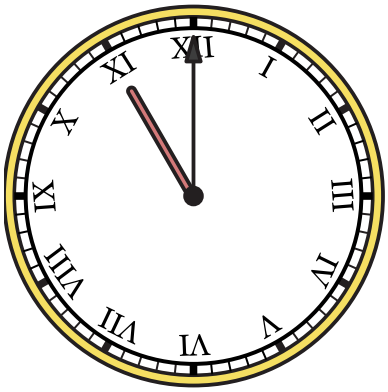

11:00

7) 4:00

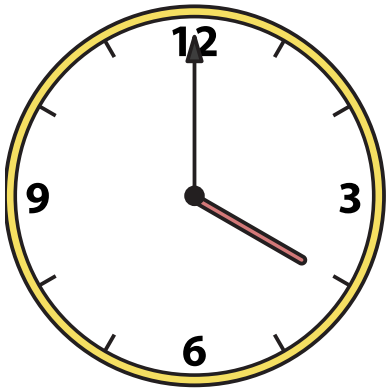

8) 5:15

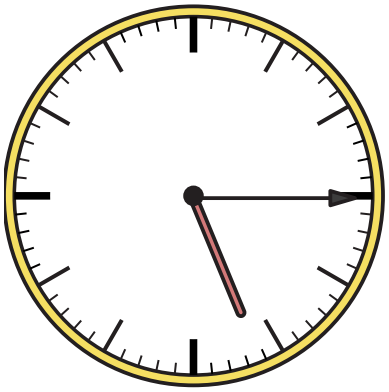

9)

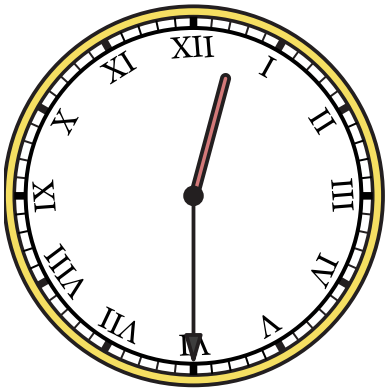

12:30

1-9	89	78	67	56	44	33	22	11	0

Zeichne den Stunden- und den Minutenzeiger auf die Uhr, sodass er die angezeigte Zeit darstellt.

1) 1:30

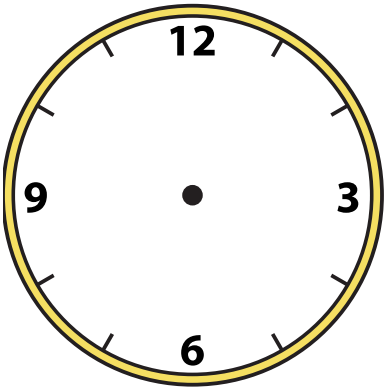

2) 8:00

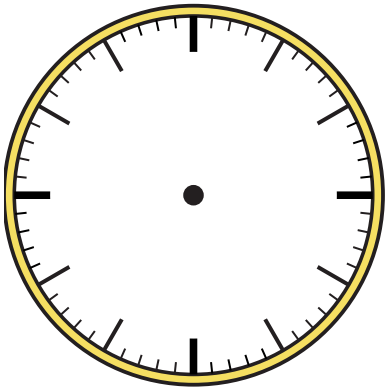

3) 1:45

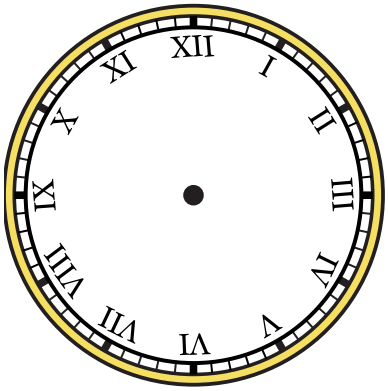

4)

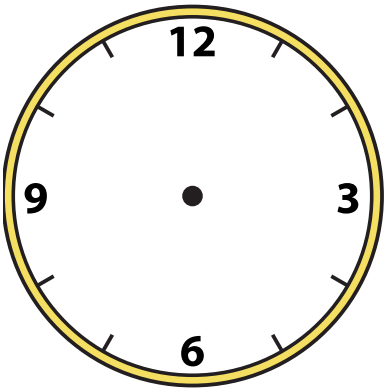

12:30

5) 4:45

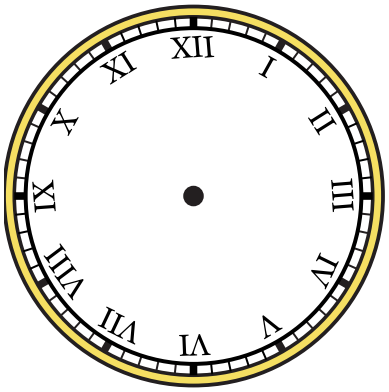

6)

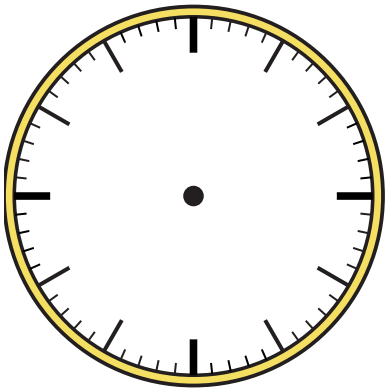

10:30

7) 6:00

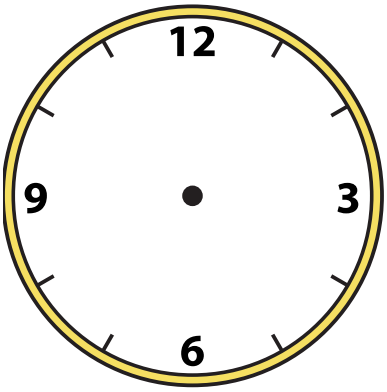

8) 2:15

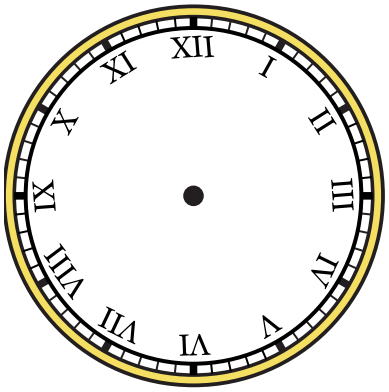

9) 4:00

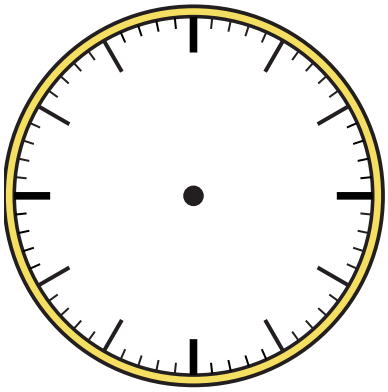

1-9	89	78	67	56	44	33	22	11	0

Zeichne den Stunden- und den Minutenzeiger auf die Uhr, sodass er die angezeigte Zeit darstellt.

1) 1:30

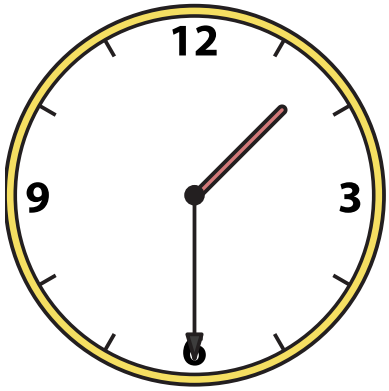

2) 8:00

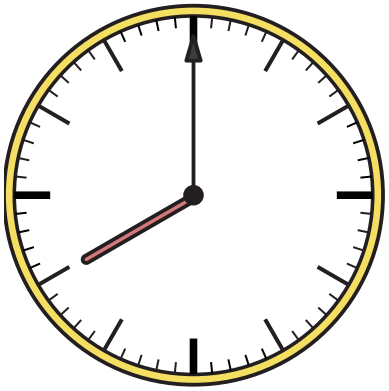

3) 1:45

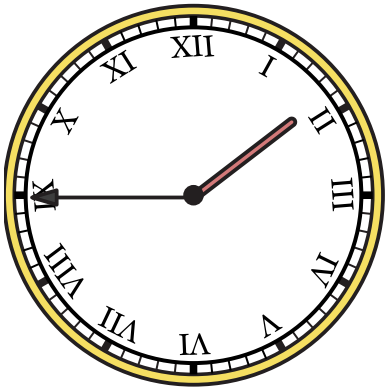

4)

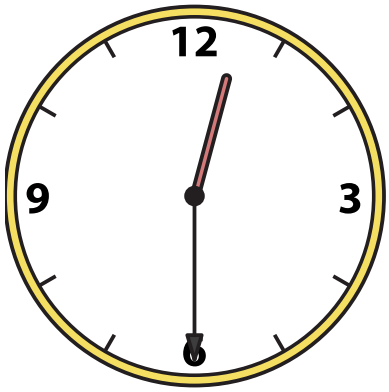

12:30

5) 4:45

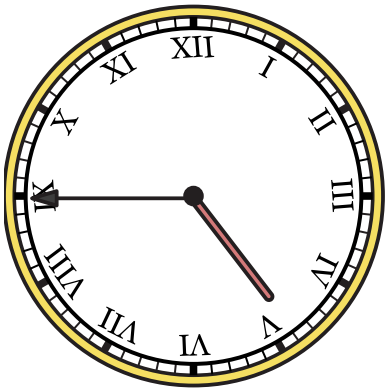

6)

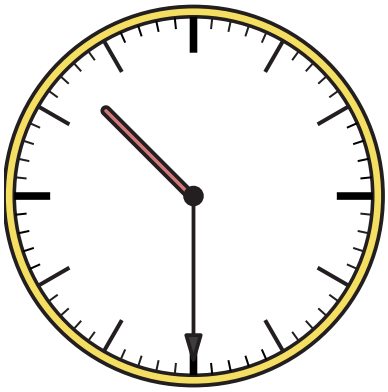

10:30

7) 6:00

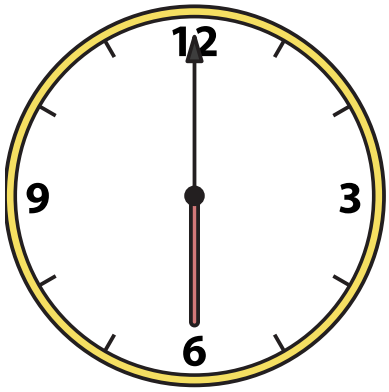

8) 2:15

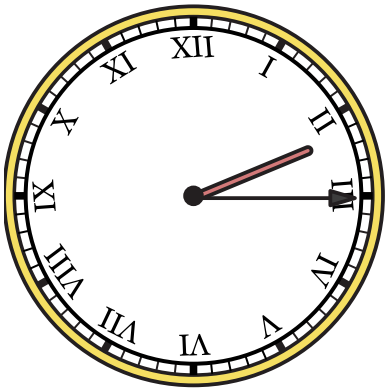

9) 4:00

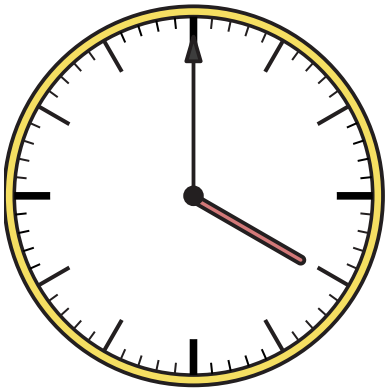

1-9	89	78	67	56	44	33	22	11	0

Uhren erstellen Name:

Zeichne den Stunden- und den Minutenzeiger auf die Uhr, sodass er die angezeigte Zeit darstellt.

1) 6:45

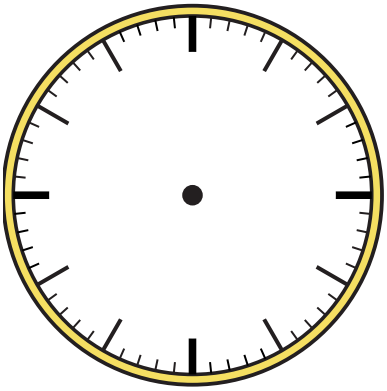

2)

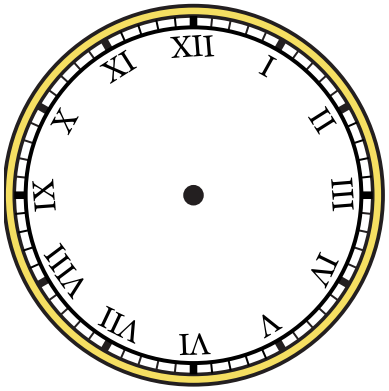

11:30

3)

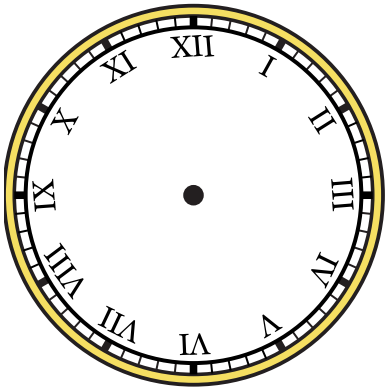

12:00

4) 9:45

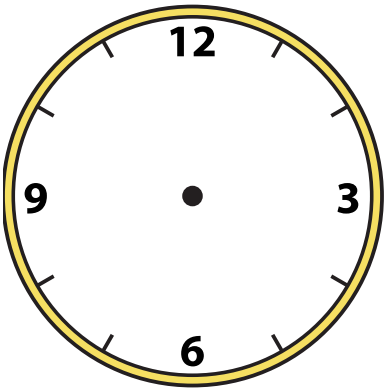

5)

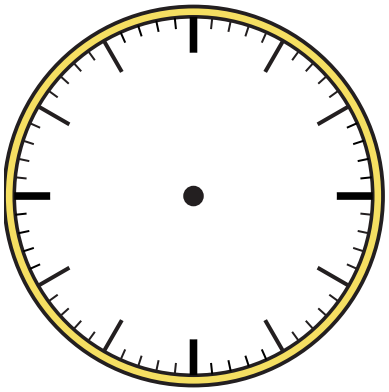

12:00

6) 1:45

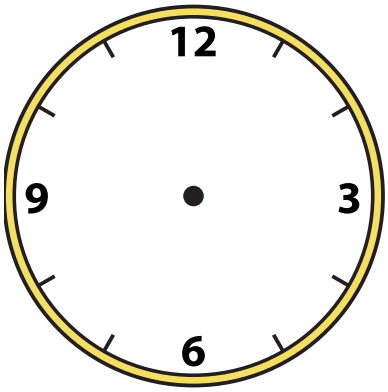

7)

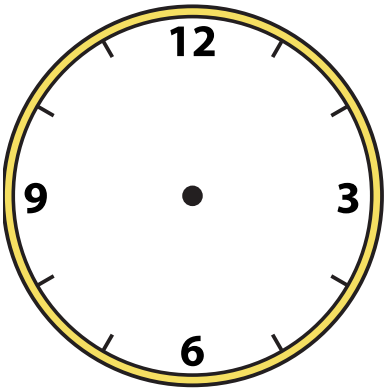

10:15

8) 3:15

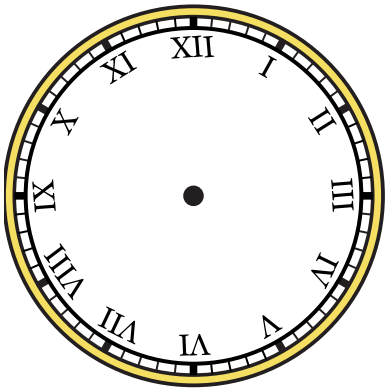

9)

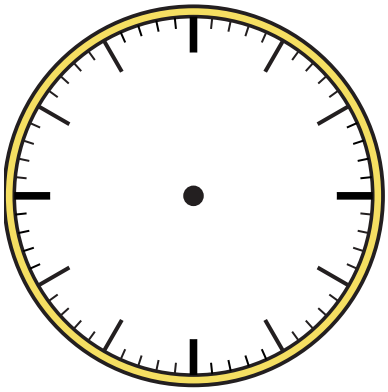

11:15

1-9	89	78	67	56	44	33	22	11	0

Zeichne den Stunden- und den Minutenzeiger auf die Uhr, sodass er die angezeigte Zeit darstellt.

1) 6:45

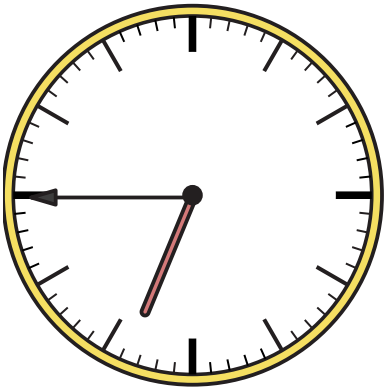

2)

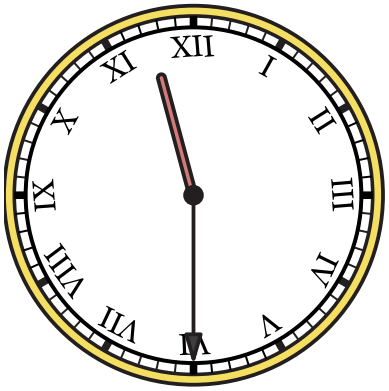

11:30

3)

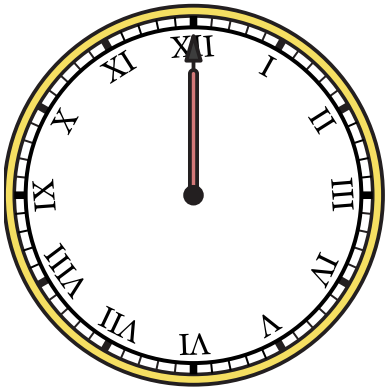

12:00

4) 9:45

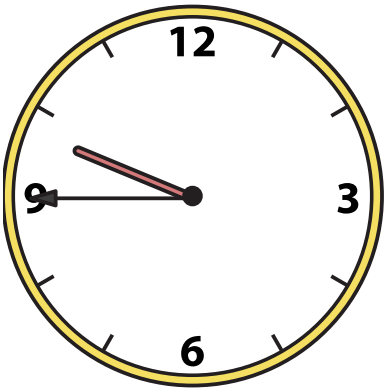

5)

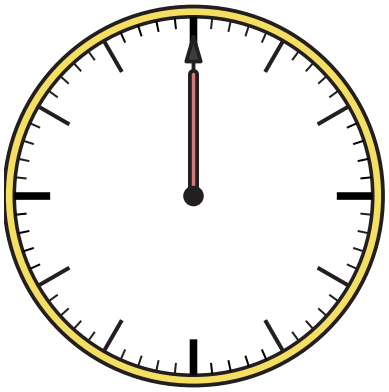

12:00

6) 1:45

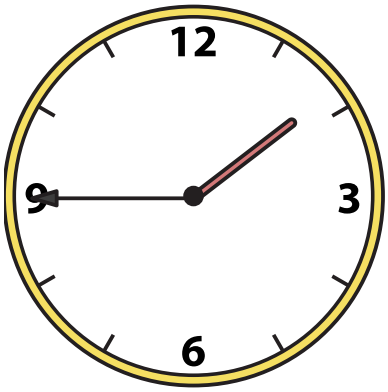

7)

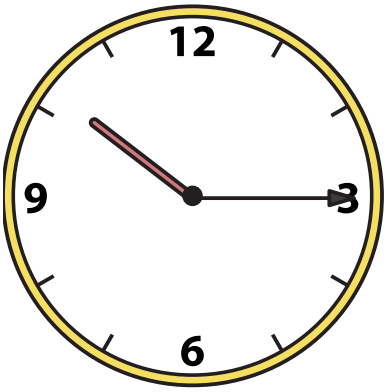

10:15

8) 3:15

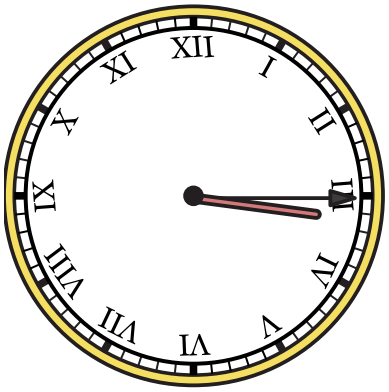

9)

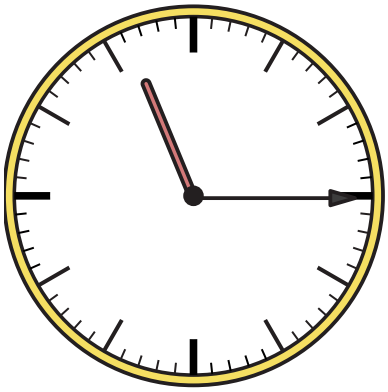

11:15

1-9	89	78	67	56	44	33	22	11	0

Zeichne den Stunden- und den Minutenzeiger auf die Uhr, sodass er die angezeigte Zeit darstellt.

1)

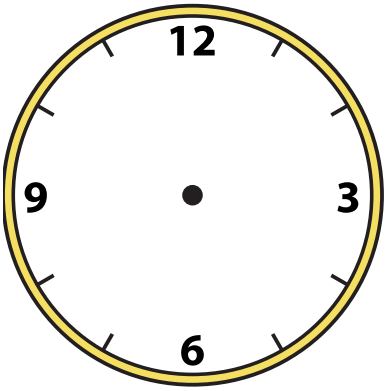

12:00

2) 6:15

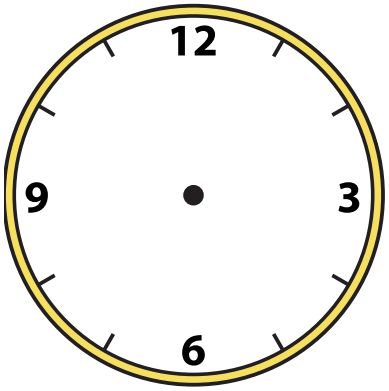

3) 7:45

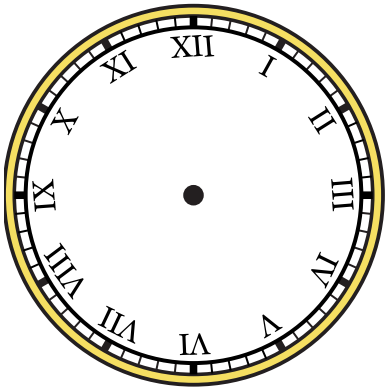

4) 8:30

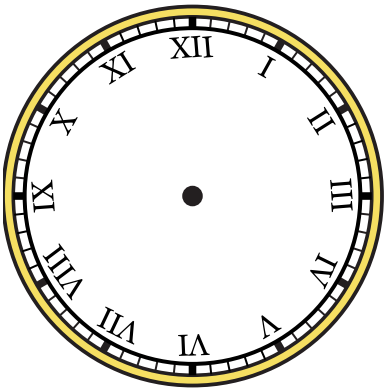

5) 2:00

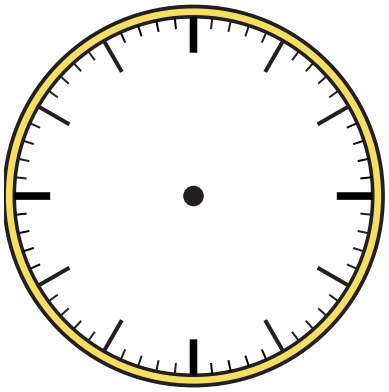

6) 2:45

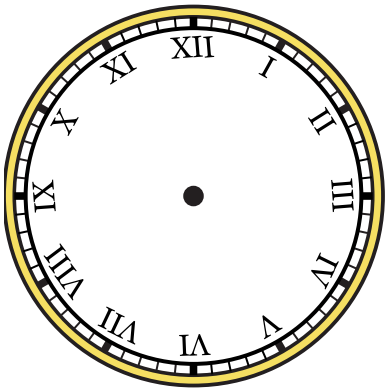

7)

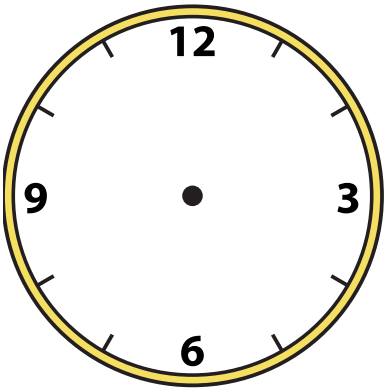

12:15

8) 2:30

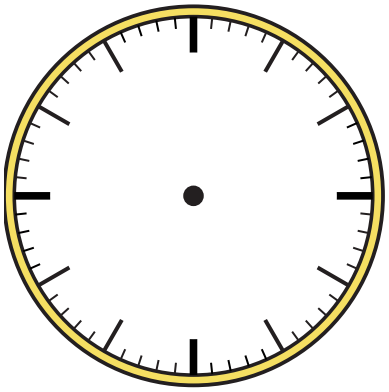

9) 9:45

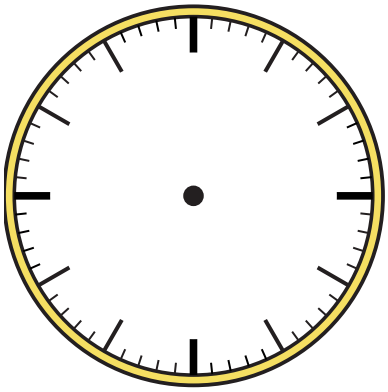

1-9	89	78	67	56	44	33	22	11	0

Zeichne den Stunden- und den Minutenzeiger auf die Uhr, sodass er die angezeigte Zeit darstellt.

1)

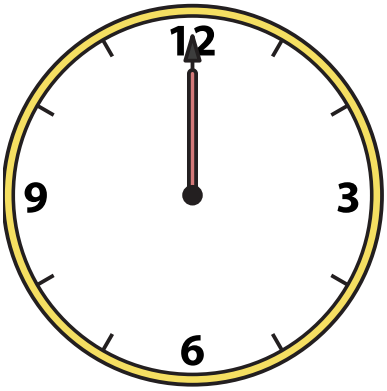

12:00

2) 6:15

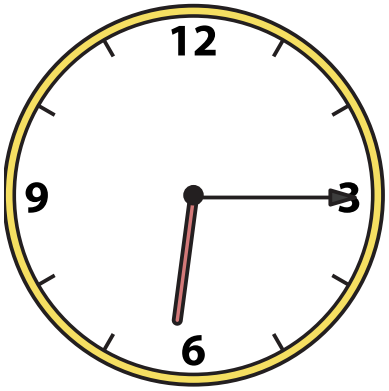

3) 7:45

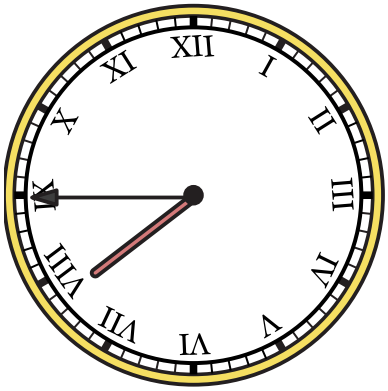

4) 8:30

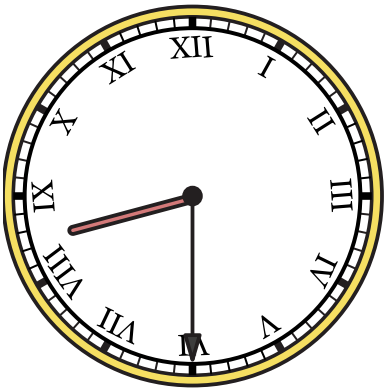

5) 2:00

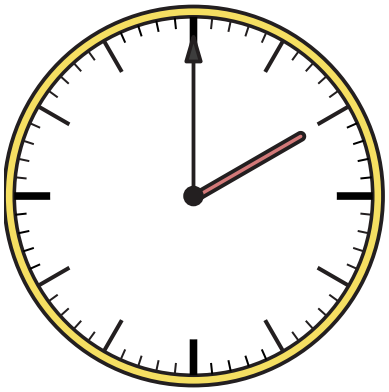

6) 2:45

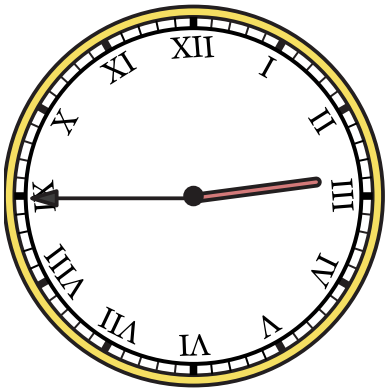

7)

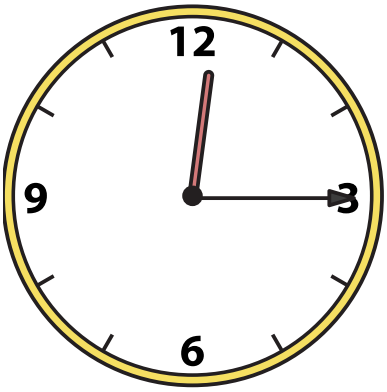

12:15

8) 2:30

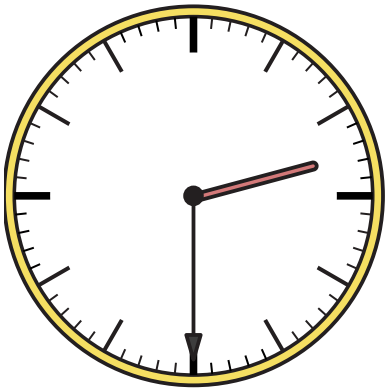

9) 9:45

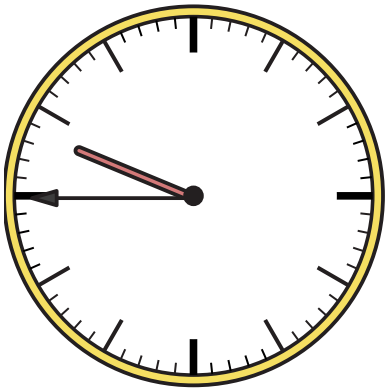

1-9	89	78	67	56	44	33	22	11	0

Zeichne den Stunden- und den Minutenzeiger auf die Uhr, sodass er die angezeigte Zeit darstellt.

1) 3:00

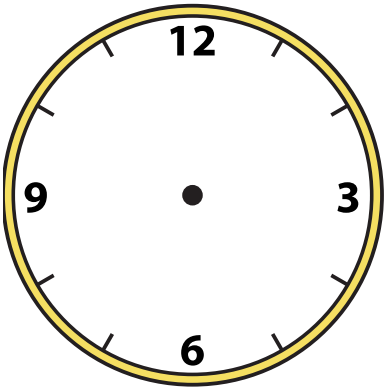

2)

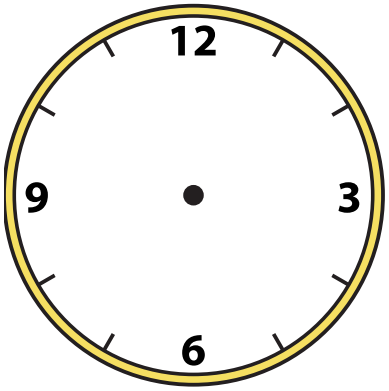

10:00

3) 5:30

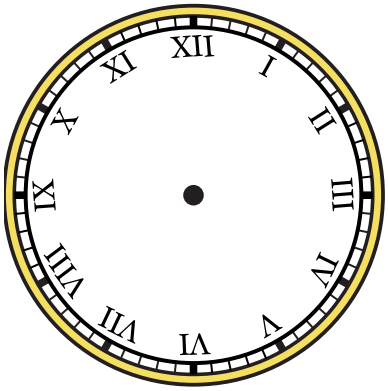

4) 7:00

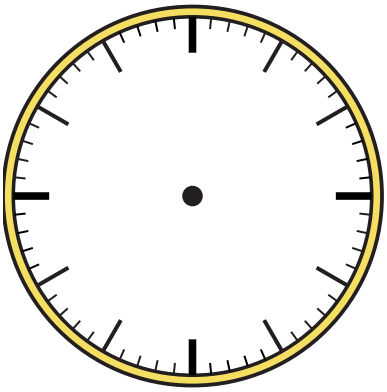

5)

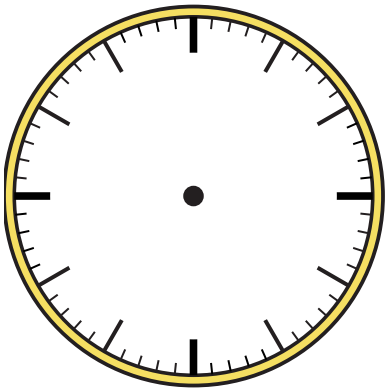

10:30

6) 2:15

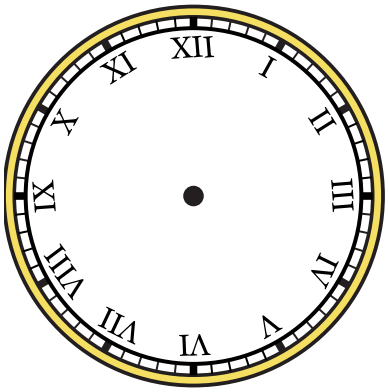

7) 7:45

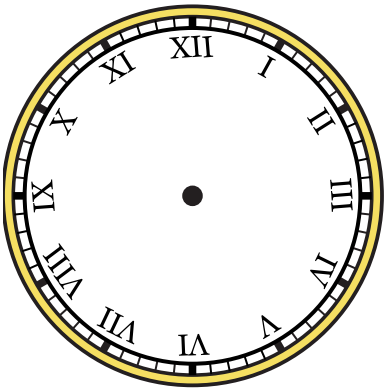

8) 9:30

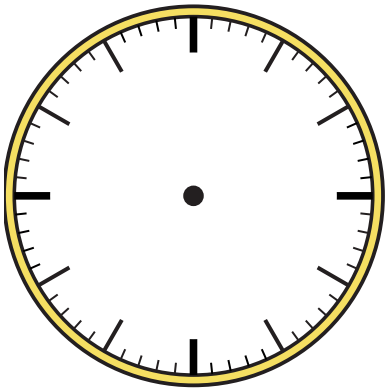

9) 1:15

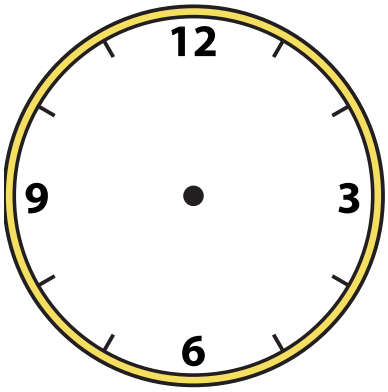

1-9	89	78	67	56	44	33	22	11	0

Zeichne den Stunden- und den Minutenzeiger auf die Uhr, sodass er die angezeigte Zeit darstellt.

1) 3:00

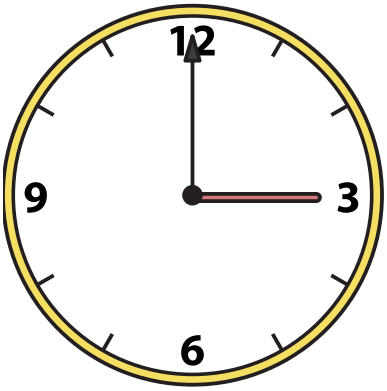

2)

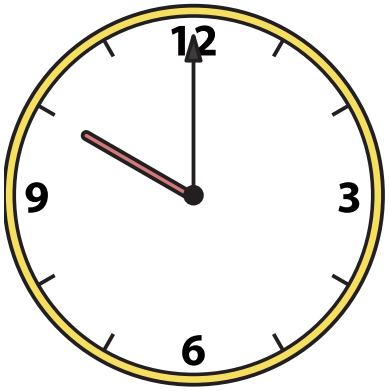

10:00

3) 5:30

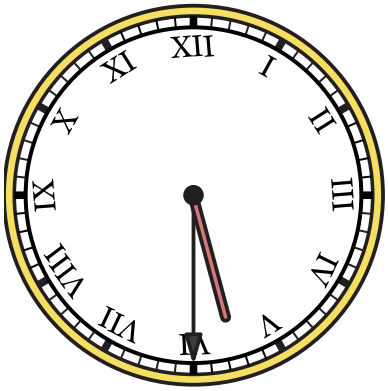

4) 7:00

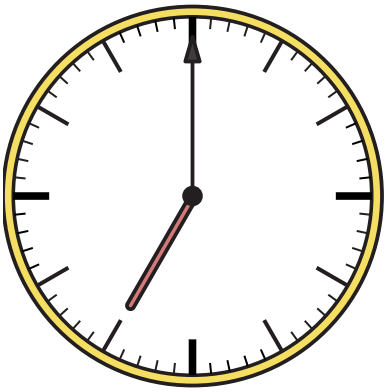

5)

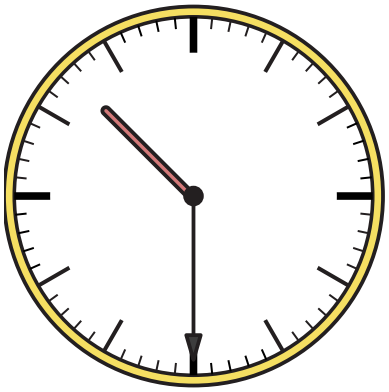

10:30

6) 2:15

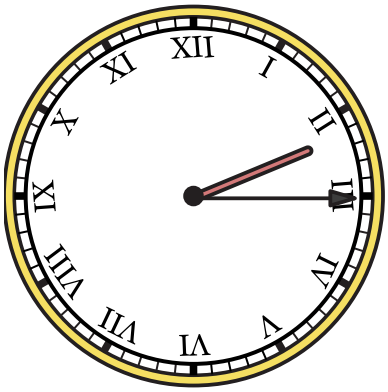

7) 7:45

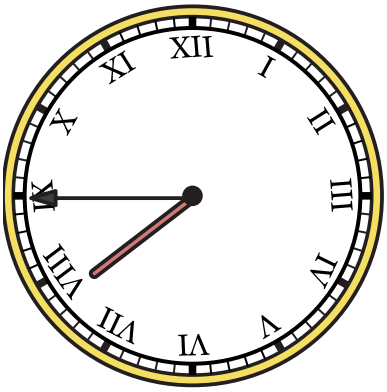

8) 9:30

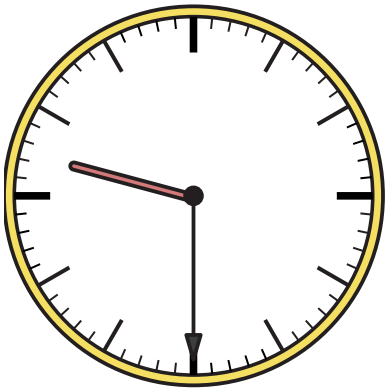

9) 1:15

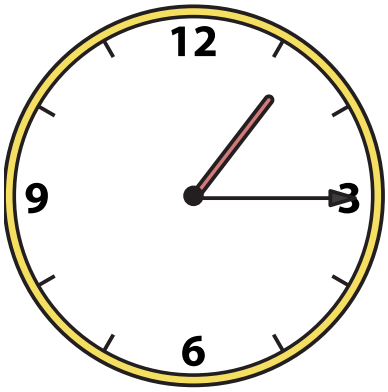

1-9	89	78	67	56	44	33	22	11	0

Zeichne den Stunden- und den Minutenzeiger auf die Uhr, sodass er die angezeigte Zeit darstellt.

1)

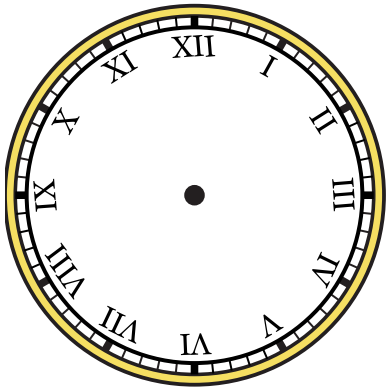

12:00

2) 9:15

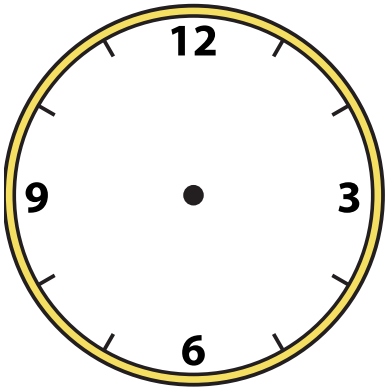

3) 8:00

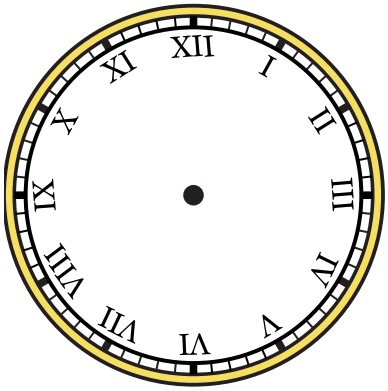

4) 2:00

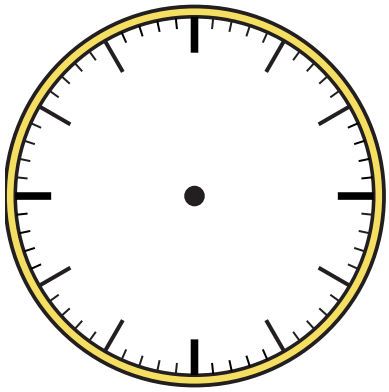

5)

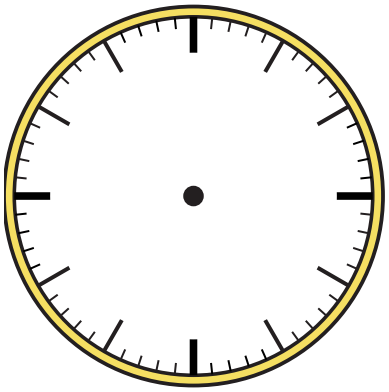

10:15

6) 4:30

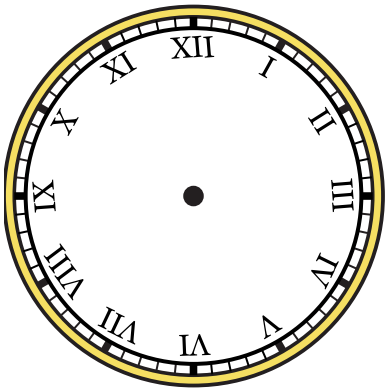

7) 5:30

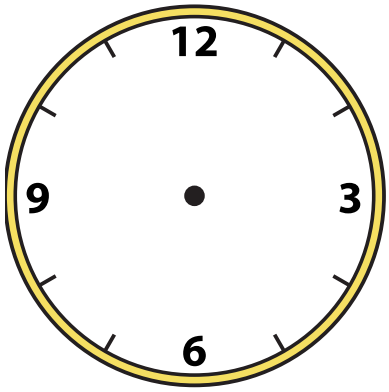

8)

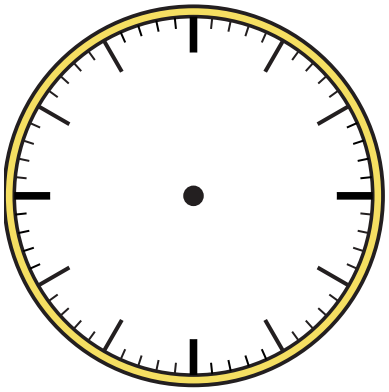

11:30

9) 9:45

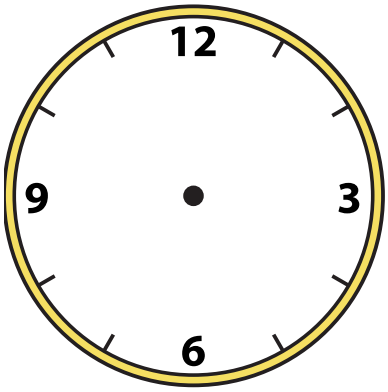

1-9	89	78	67	56	44	33	22	11	0

Zeichne den Stunden- und den Minutenzeiger auf die Uhr, sodass er die angezeigte Zeit darstellt.

1)

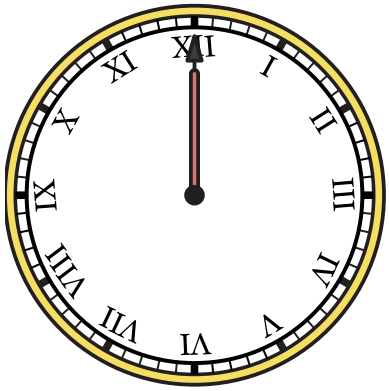

12:00

2) 9:15

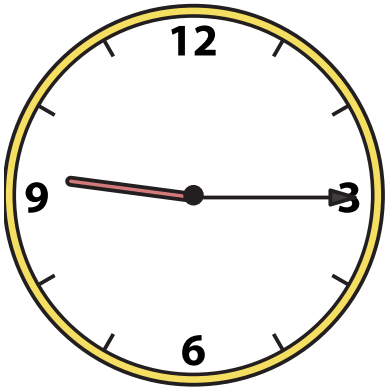

3) 8:00

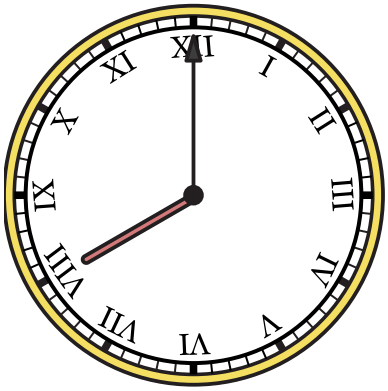

4) 2:00

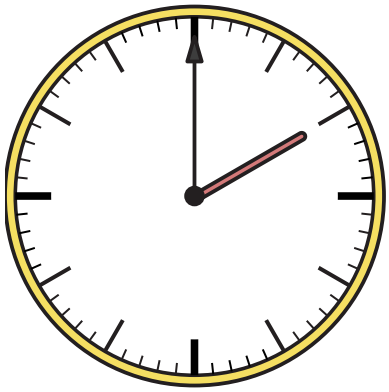

5)

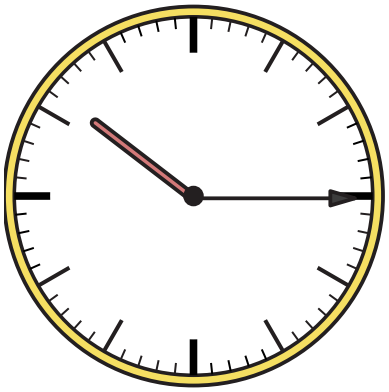

10:15

6) 4:30

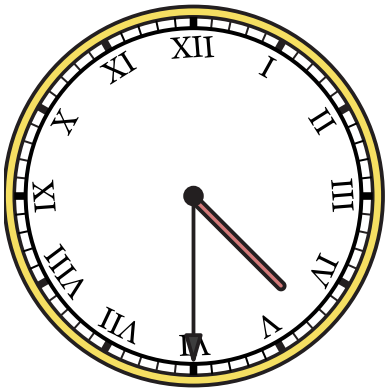

7) 5:30

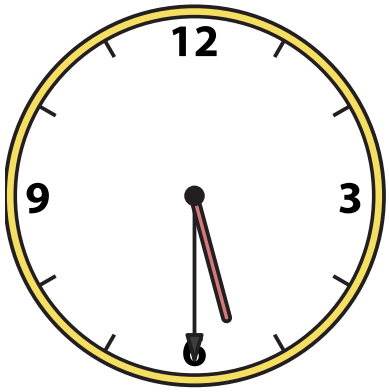

8)

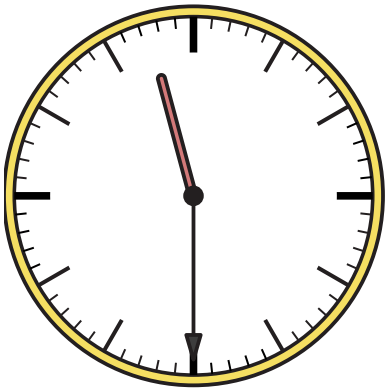

11:30

9) 9:45

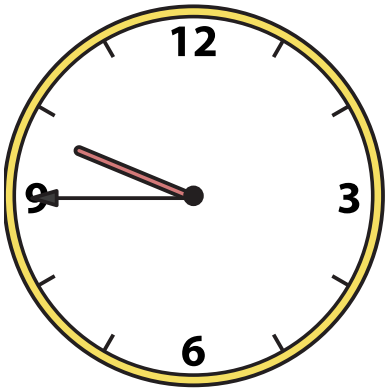

1-9	89	78	67	56	44	33	22	11	0

Uhren erstellen Name:

Zeichne den Stunden- und den Minutenzeiger auf die Uhr, sodass er die angezeigte Zeit darstellt.

1) 3:30

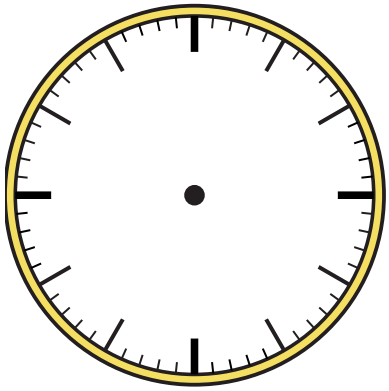

2) 3:15

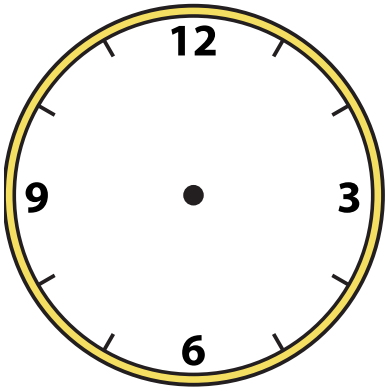

3) 4:30

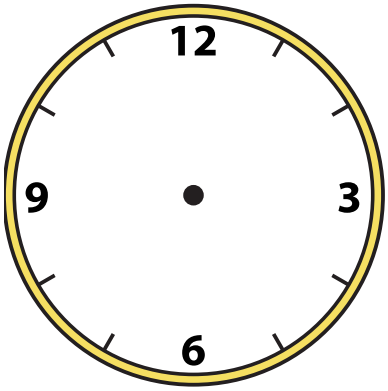

4) 8:00

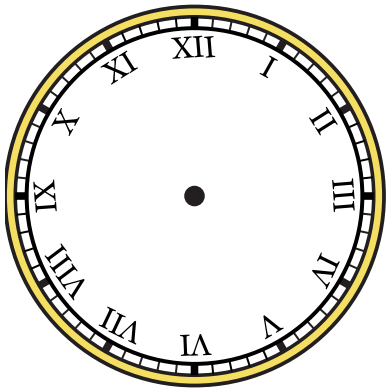

5) 1:00

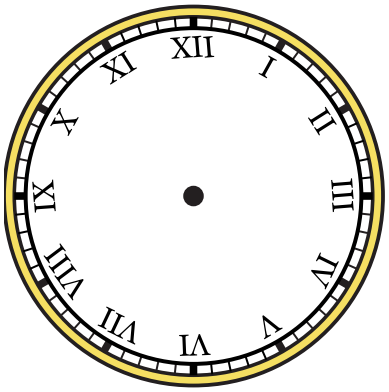

6) 9:15

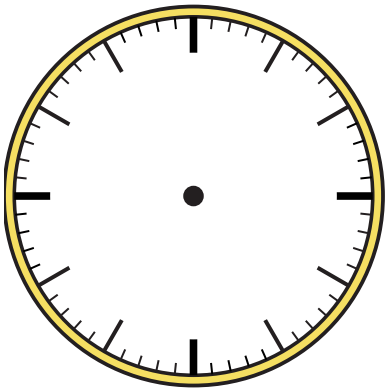

7) 7:15

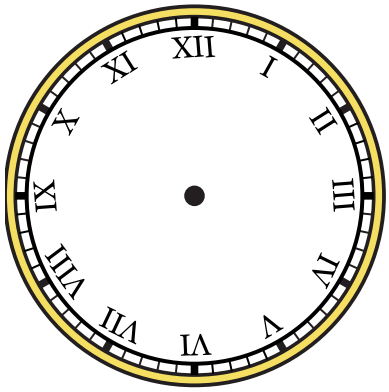

8) 1:30

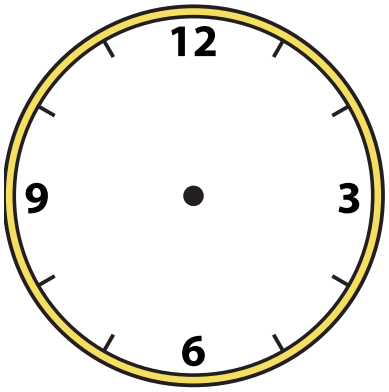

9) 5:00

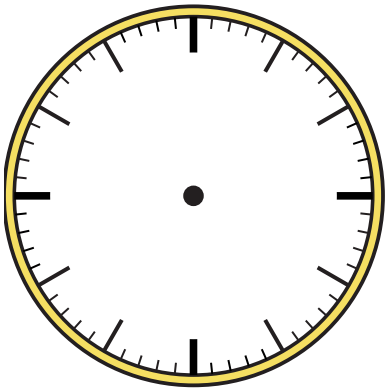

1-9	89	78	67	56	44	33	22	11	0

Zeichne den Stunden- und den Minutenzeiger auf die Uhr, sodass er die angezeigte Zeit darstellt.

1) 3:30

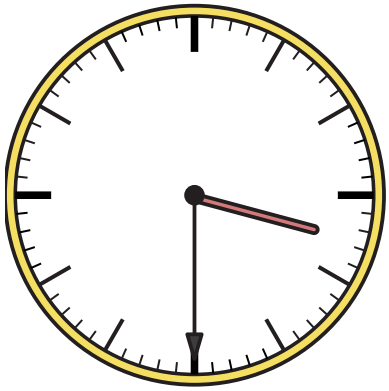

2) 3:15

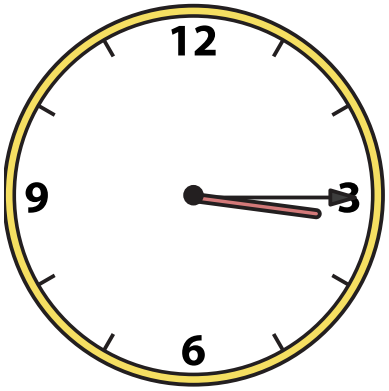

3) 4:30

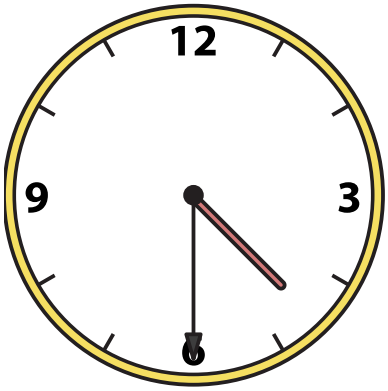

4) 8:00

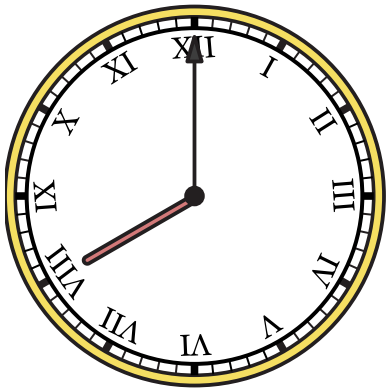

5) 1:00

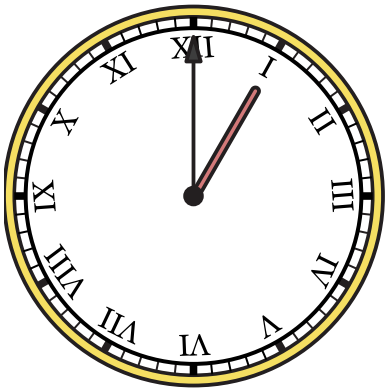

6) 9:15

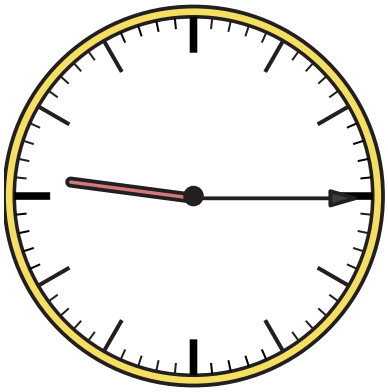

7) 7:15

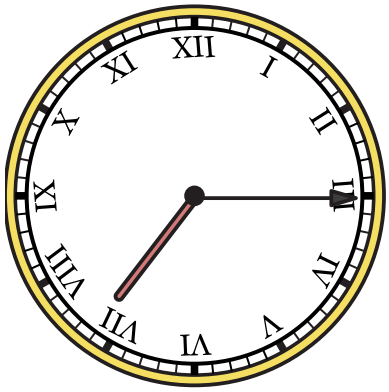

8) 1:30

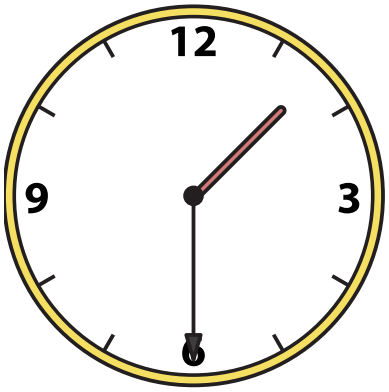

9) 5:00

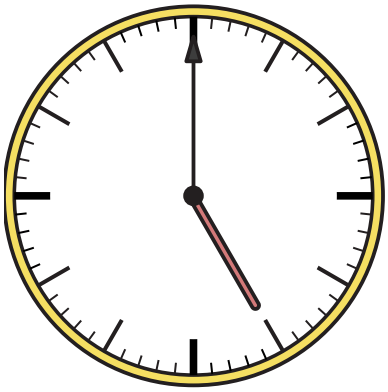

1-9	89	78	67	56	44	33	22	11	0

Uhren erstellen Name:

Zeichne den Stunden- und den Minutenzeiger auf die Uhr, sodass er die angezeigte Zeit darstellt.

1)

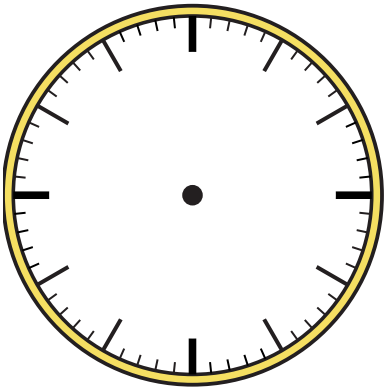

11:30

2) 7:45

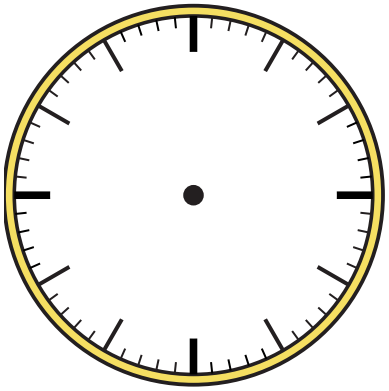

3) 8:00

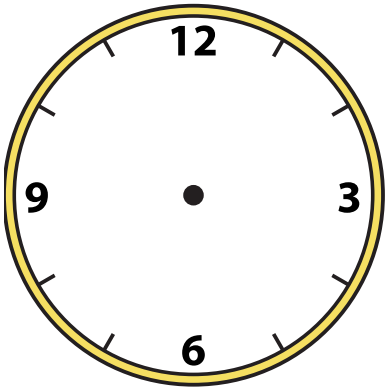

4)

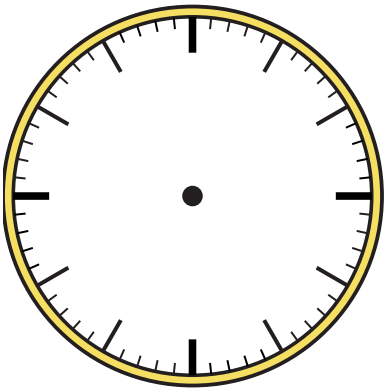

10:15

5) 8:45

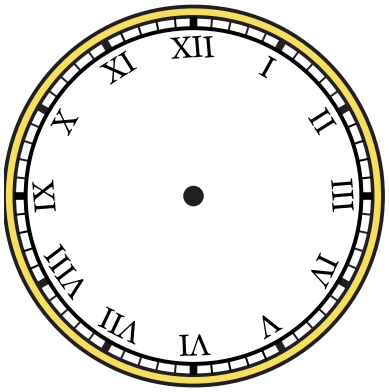

6) 2:00

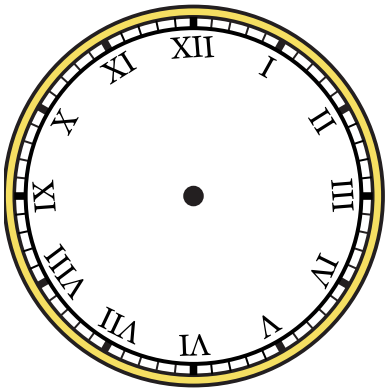

7)

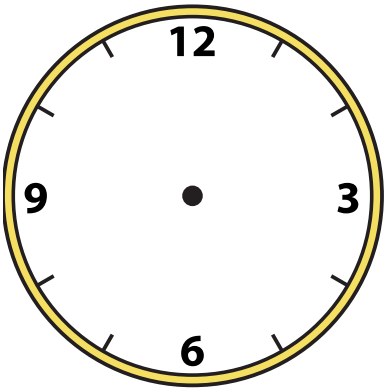

12:30

8)

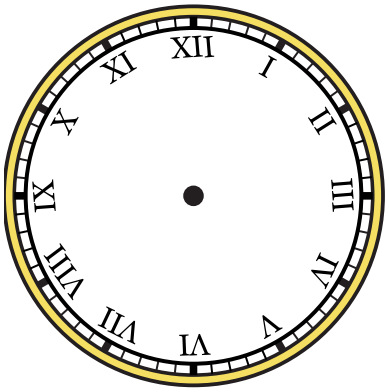

12:15

9)

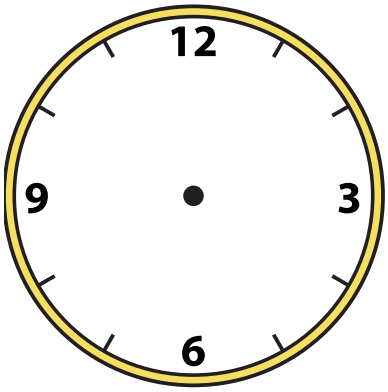

12:00

1-9	89	78	67	56	44	33	22	11	0

Zeichne den Stunden- und den Minutenzeiger auf die Uhr, sodass er die angezeigte Zeit darstellt.

1)

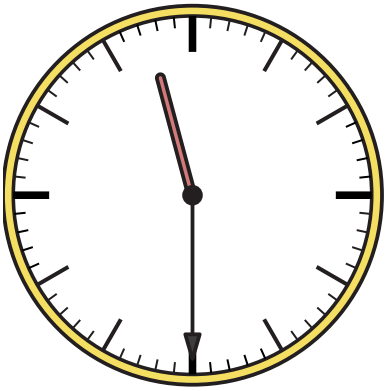

11:30

2) 7:45

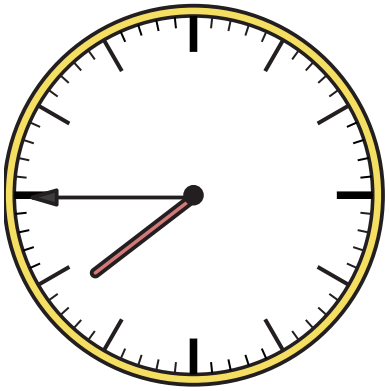

3) 8:00

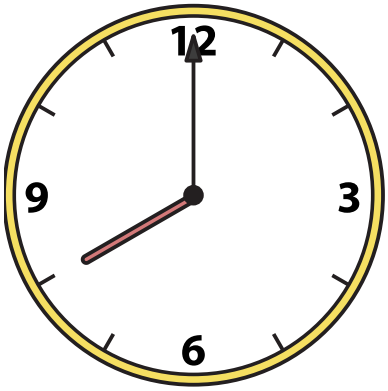

4)

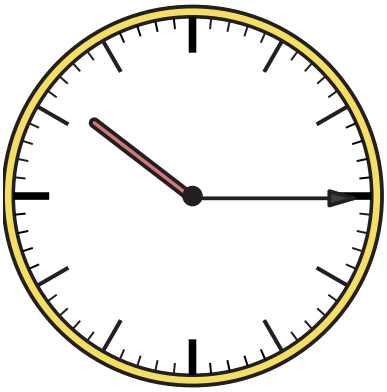

10:15

5) 8:45

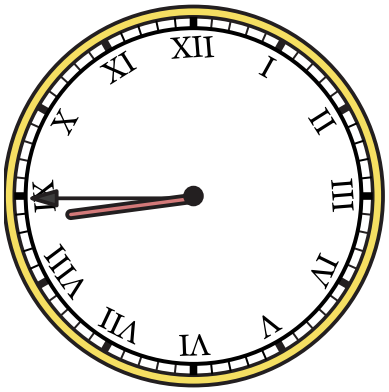

6) 2:00

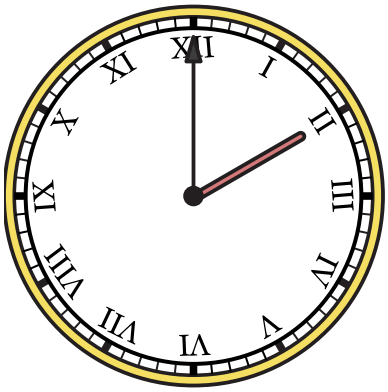

7)

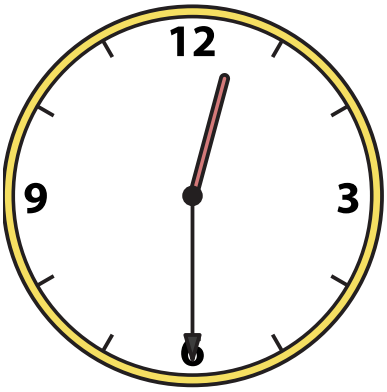

12:30

8)

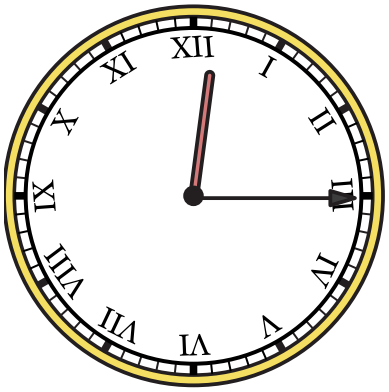

12:15

9)

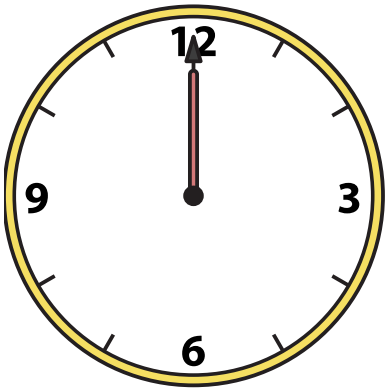

12:00

1-9	89	78	67	56	44	33	22	11	0