**Zeichne den Stunden- und den Minutenzeiger auf die Uhr, sodass er die angezeigte Zeit darstellt.**

**1)** 3:00

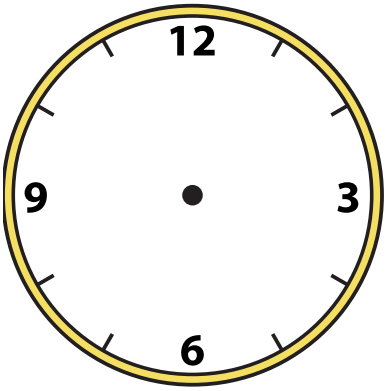


**2)**

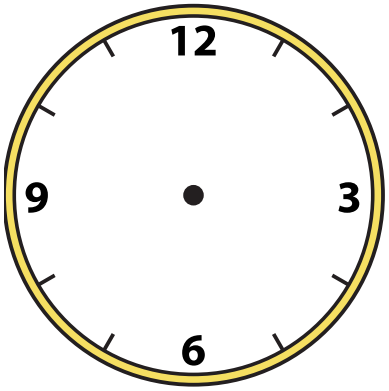

10:00

**3)** 5:30

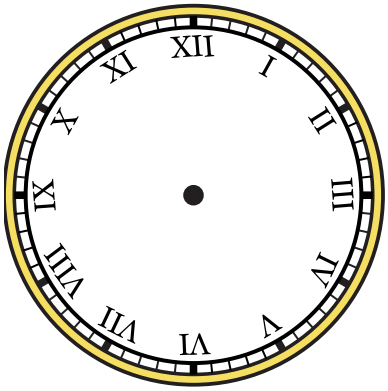


**4)** 7:00

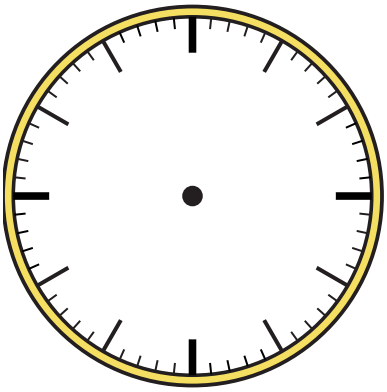

**5)**

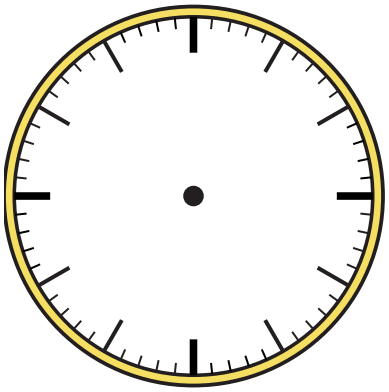

10:30

**6)** 2:15

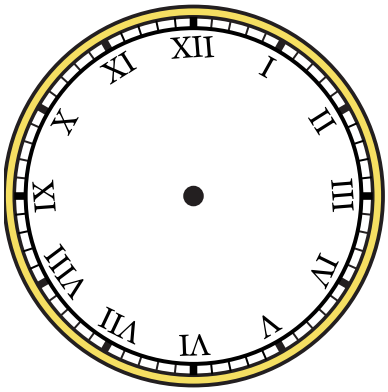


**7)** 7:45

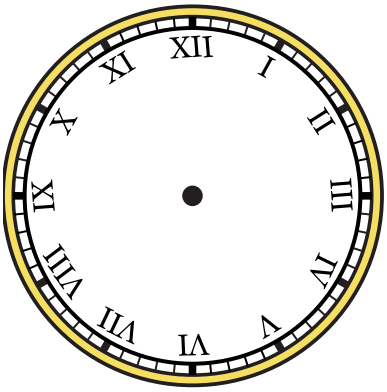


**8)** 9:30

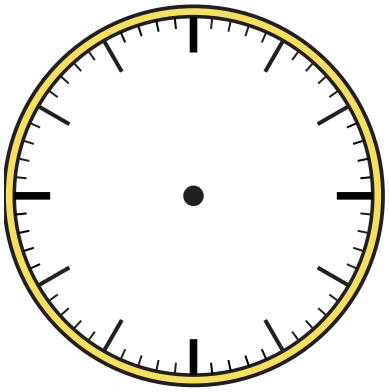

**9)** 1:15

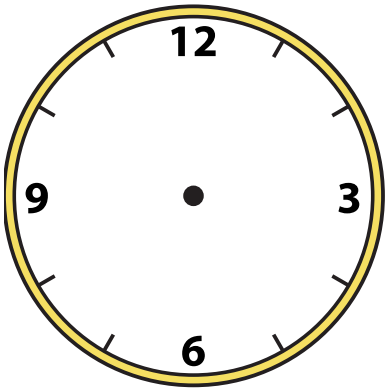




| 1-9 | 89 | 78 | 67 | 56 | 44 | 33 | 22 | 11 | 0 |
|---|---|---|---|---|---|---|---|---|---|

**Zeichne den Stunden- und den Minutenzeiger auf die Uhr, sodass er die angezeigte Zeit darstellt.**

**1)** 3:00

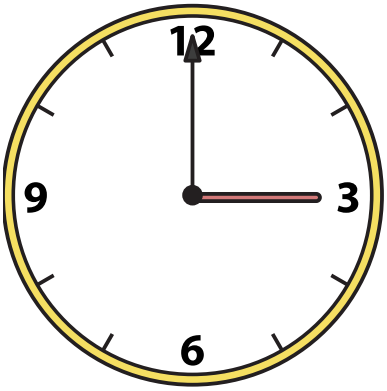


**2)**

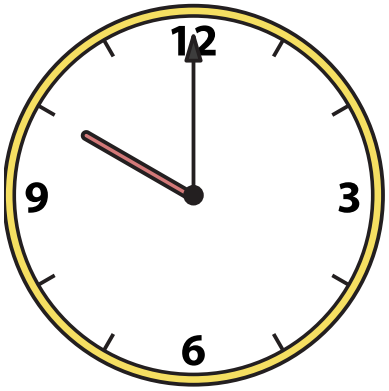

10:00

**3)** 5:30

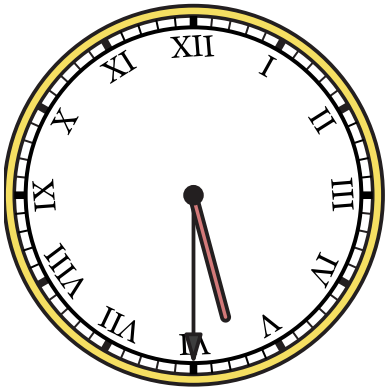


**4)** 7:00

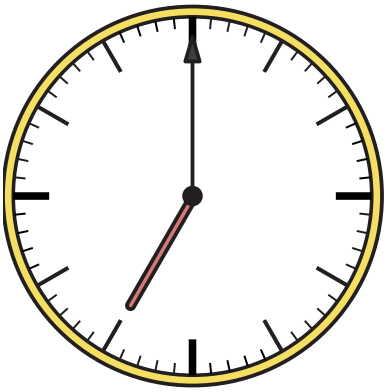

**5)**

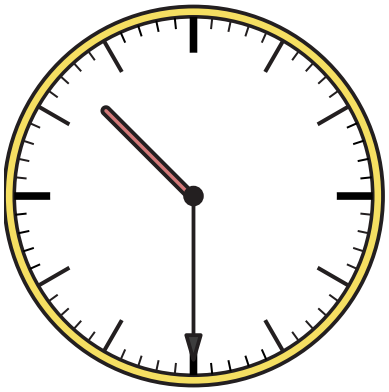

10:30

**6)** 2:15

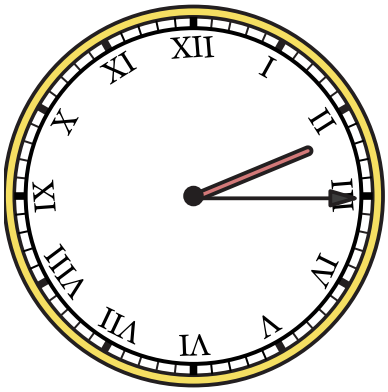


**7)** 7:45

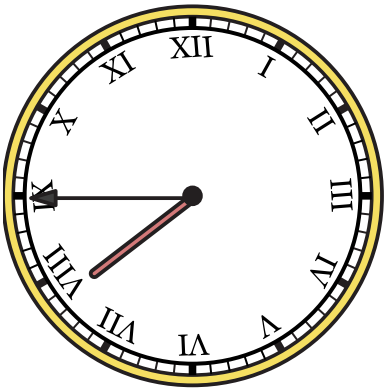


**8)** 9:30

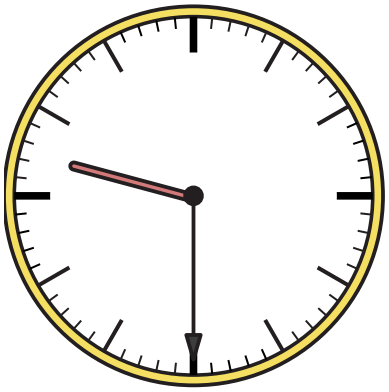

**9)** 1:15

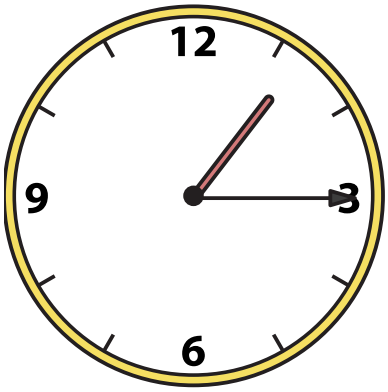




| 1-9 | 89 | 78 | 67 | 56 | 44 | 33 | 22 | 11 | 0 |
|---|---|---|---|---|---|---|---|---|---|