Uhren erstellen

Name:

Zeichne den Stunden- und den Minutenzeiger auf die Uhr, sodass er die angezeigte Zeit darstellt.

1) 7:00

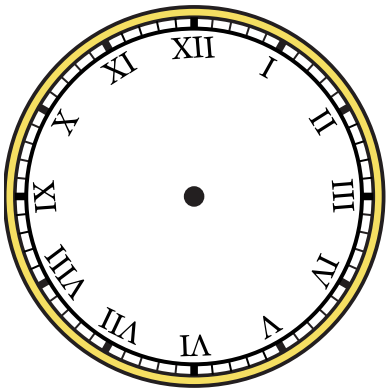

2) 9:15

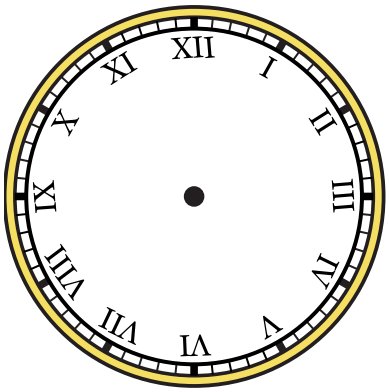

3)

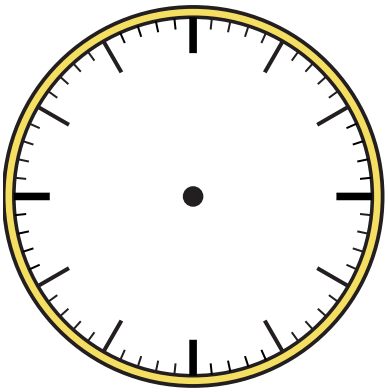

11:00

4) 9:30

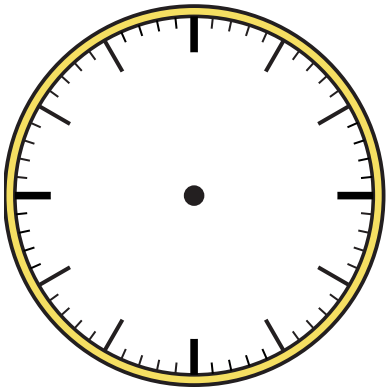

5)

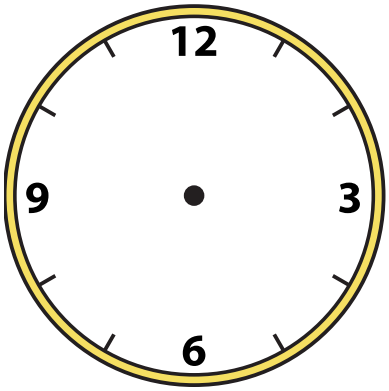

12:30

6) 2:00

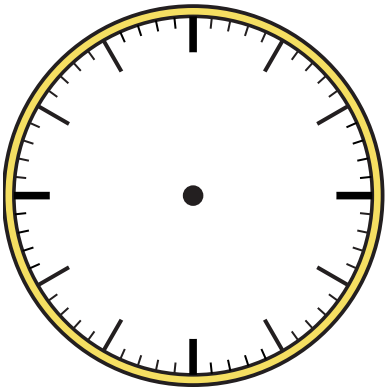

7)

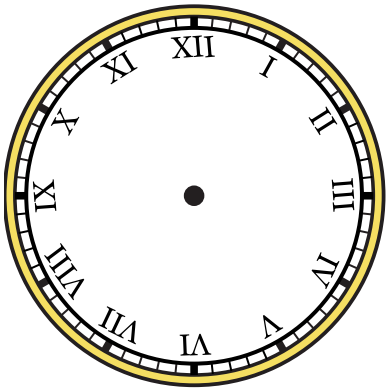

12:15

8) 6:30

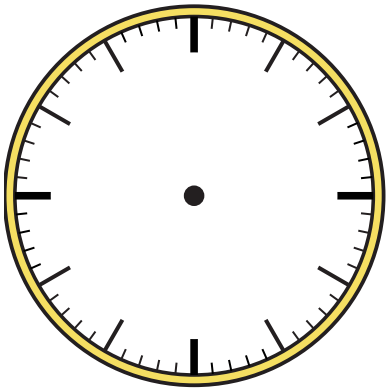

9)

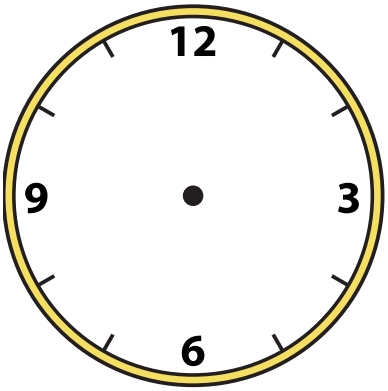

12:45

Uhren erstellen

Name: **Lösungsschlüssel**

Zeichne den Stunden- und den Minutenzeiger auf die Uhr, sodass er die angezeigte Zeit darstellt.

1) 7:00

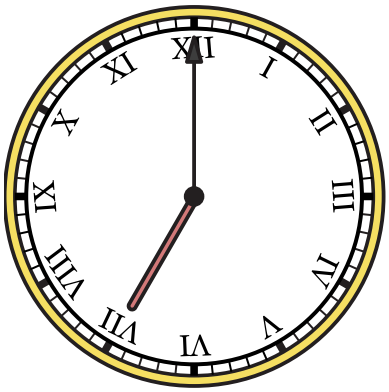

2) 9:15

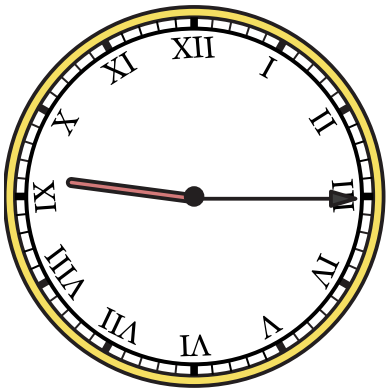

3)

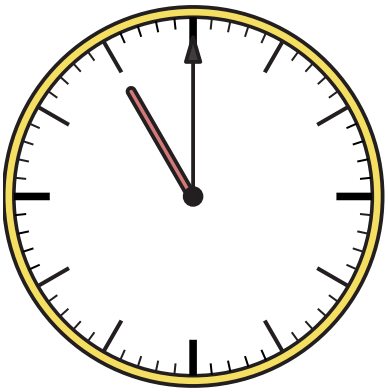

11:00

4) 9:30

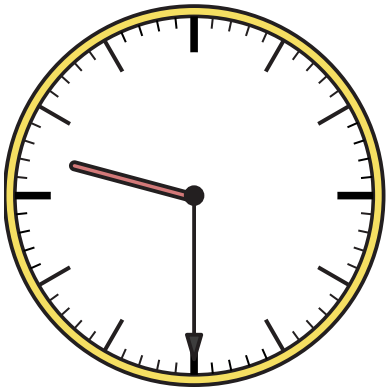

5)

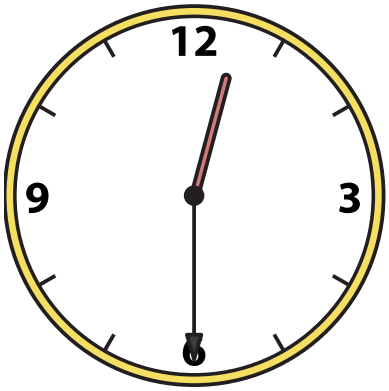

12:30

6) 2:00

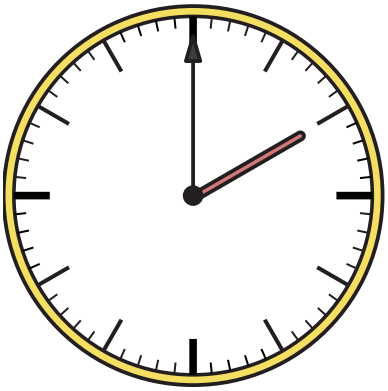

7)

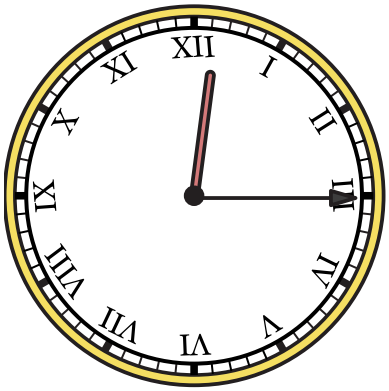

12:15

8) 6:30

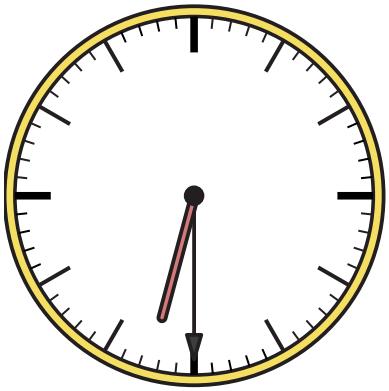

9)

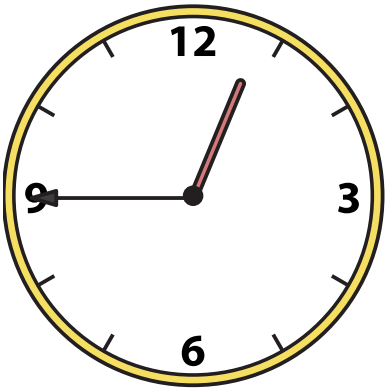

12:45