Formen identifizieren

Name:

Stelle fest, was die gezeigten Formen sind: Dreieck, Quadrat, Rechteck, Sechseck oder eine andere Figur.

1)

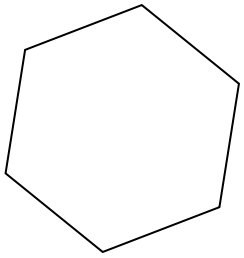

2)

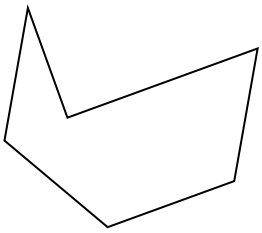

3)

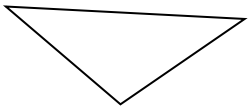

4)

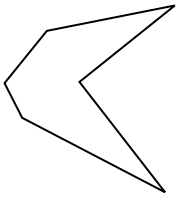

5)

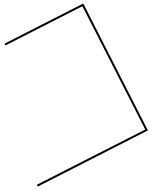

6)

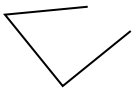

7)

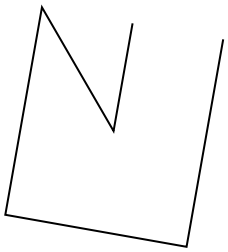

8)

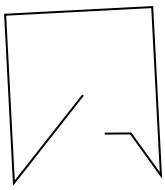

9)

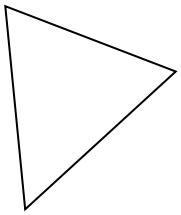

10)

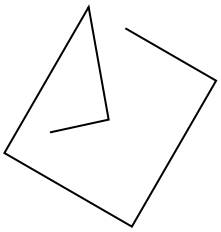

11)

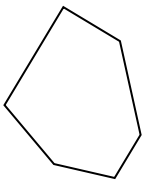

12)

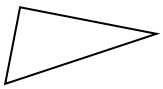

13)

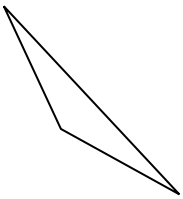

14)

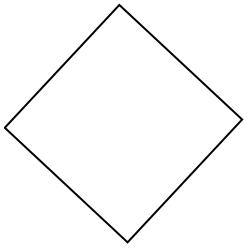

15)

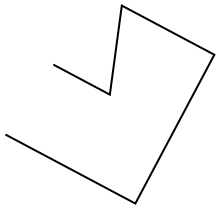

Antworten

1. _____
2. _____
3. _____
4. _____
5. _____
6. _____
7. _____
8. _____
9. _____
10. _____
11. _____
12. _____
13. _____
14. _____
15. _____

1-10	93	87	80	73	67	60	53	47	40	33
11-15	27	20	13	7	0					

Formen identifizieren

Name: **Lösungsschlüssel**

Stelle fest, was die gezeigten Formen sind: Dreieck, Quadrat, Rechteck, Sechseck oder eine andere Figur.

1)

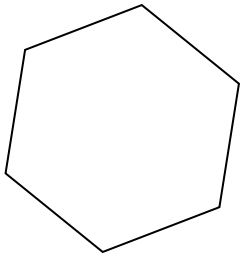

2)

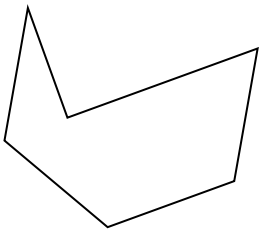

3)

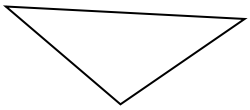

4)

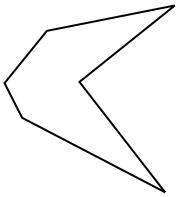

5)

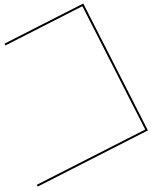

6)

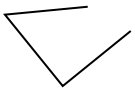

7)

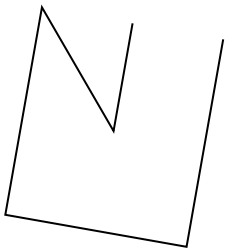

8)

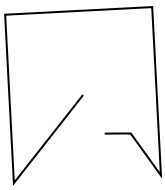

9)

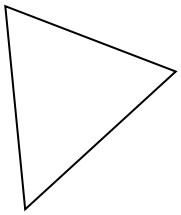

10)

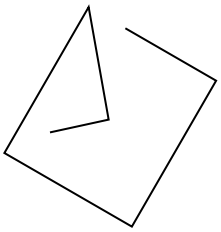

11)

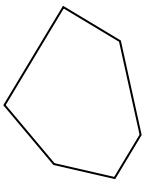

12)

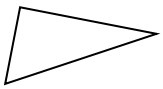

13)

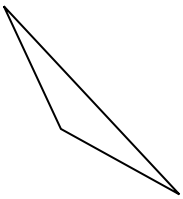

14)

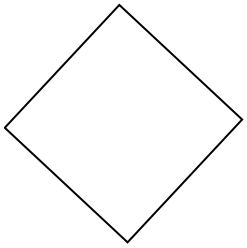

15)

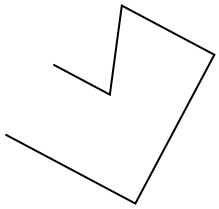

Antworten

1. Sechseck
2. Sechseck
3. triangle
4. Sechseck
5. andere
6. andere
7. andere
8. andere
9. triangle
10. andere
11. Sechseck
12. triangle
13. triangle
14. square
15. andere

1-10	93	87	80	73	67	60	53	47	40	33
11-15	27	20	13	7	0					