Multiplikationsaufgaben umschreiben Name:

Stelle fest, wie man die gezeigten Gruppen als eine Multiplikationsaufgabe ausdrücken könnte.

Bsp)

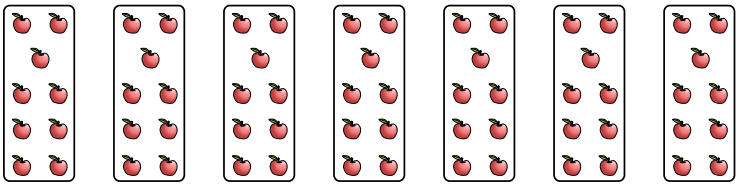

1)

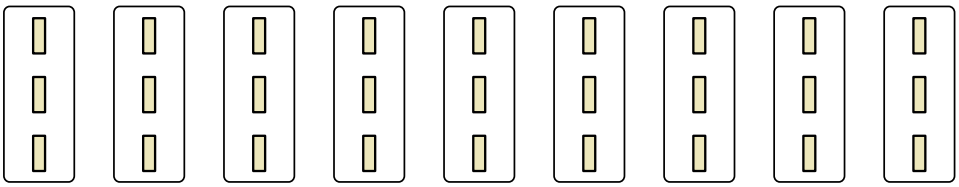

2)

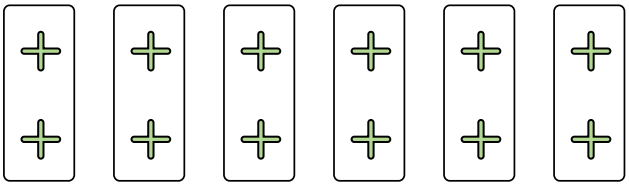

3)

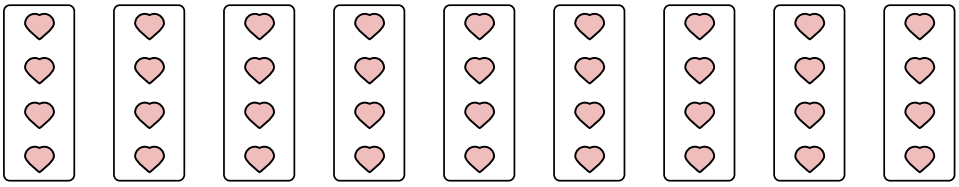

4)

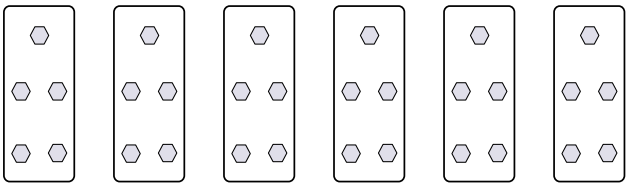

5)

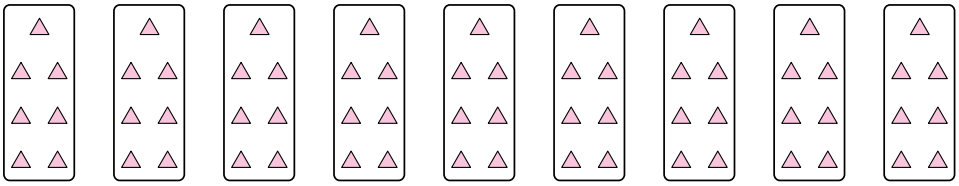

6)

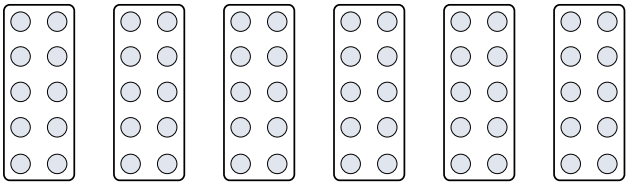

7)

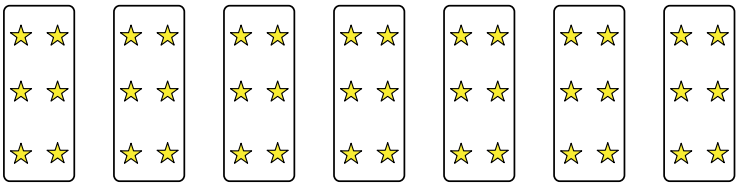

8)

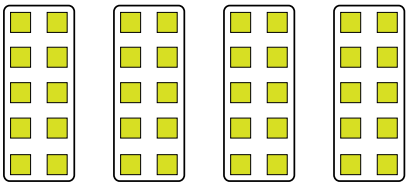

Antworten

Bsp. 7•9=63

1. _____
2. _____
3. _____
4. _____
5. _____
6. _____
7. _____
8. _____

1-8	88	75	63	50	38	25	13	0

Multiplikationsaufgaben umschreiben

Name: **Lösungsschlüssel**

Stelle fest, wie man die gezeigten Gruppen als eine Multiplikationsaufgabe ausdrücken könnte.

Bsp)

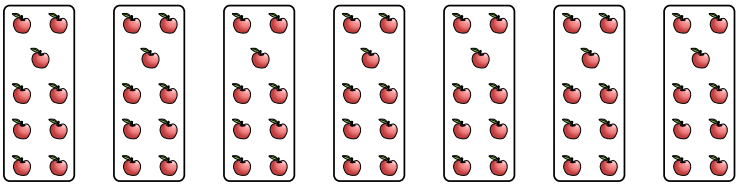

1)

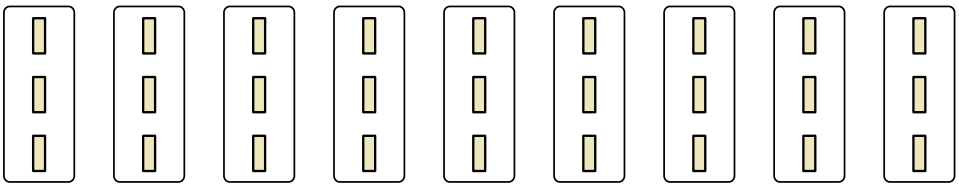

2)

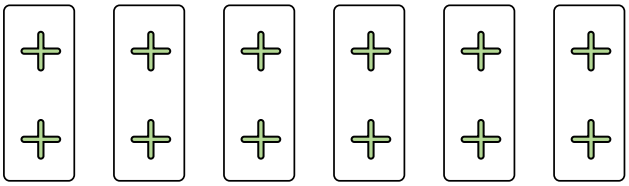

3)

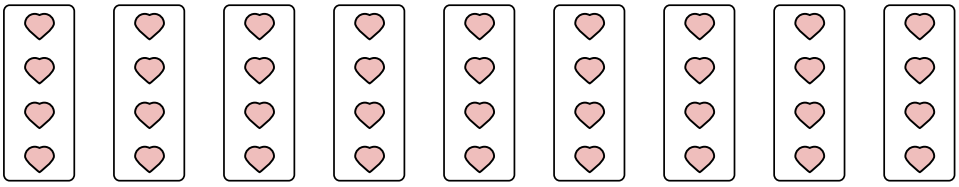

4)

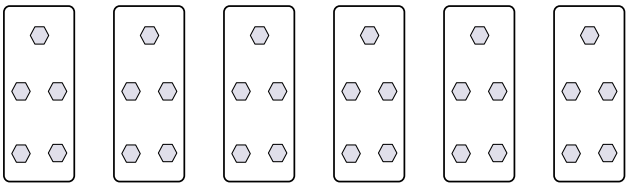

5)

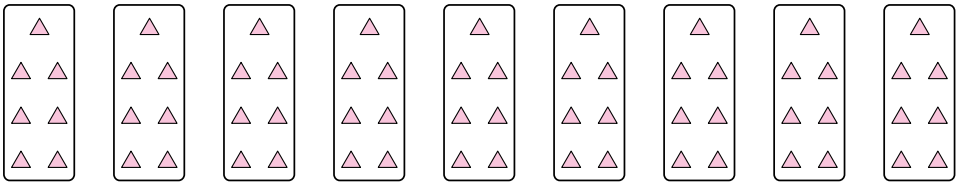

6)

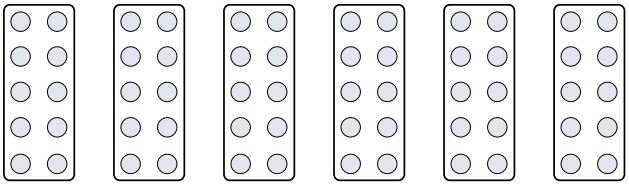

7)

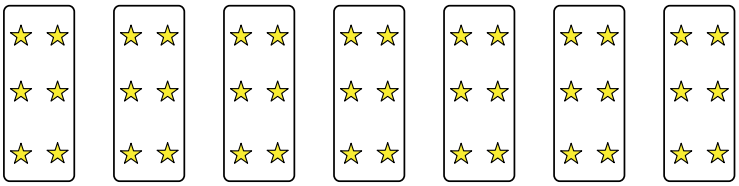

8)

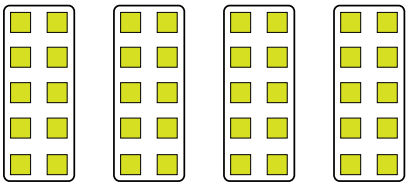

Antworten

Bsp.	7•9=63
1.	9•3=27
2.	6•2=12
3.	9•4=36
4.	6•5=30
5.	9•7=63
6.	6•10=60
7.	7•6=42
8.	4•10=40

1-8	88	75	63	50	38	25	13	0

Multiplikationsaufgaben umschreiben Name:

Stelle fest, wie man die gezeigten Gruppen als eine Multiplikationsaufgabe ausdrücken könnte.

Bsp)

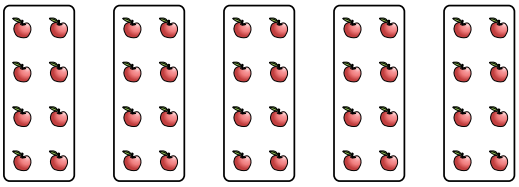

1)

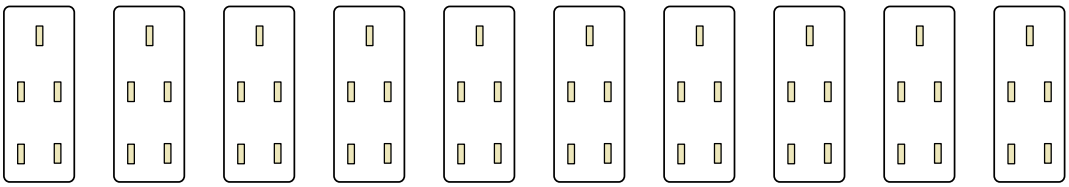

2)

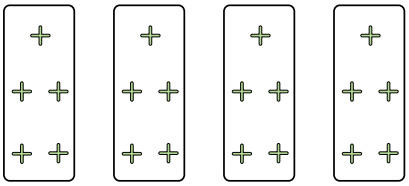

3)

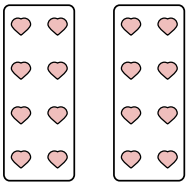

4)

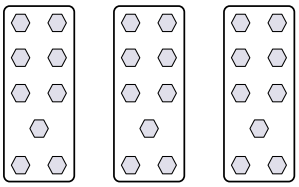

5)

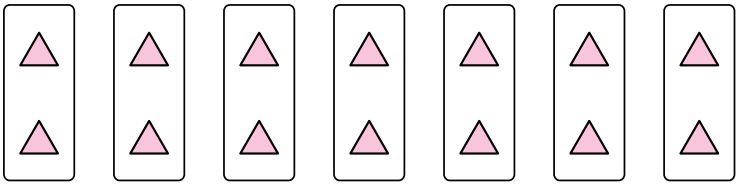

6)

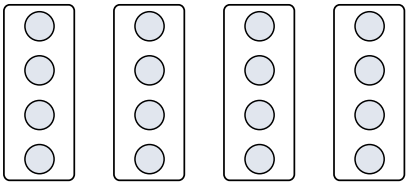

7)

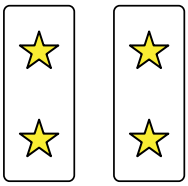

8)

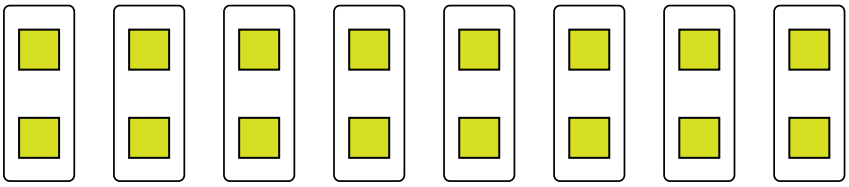

Antworten

Bsp. 5•8=40

1. _____
2. _____
3. _____
4. _____
5. _____
6. _____
7. _____
8. _____

1-8	88	75	63	50	38	25	13	0

Multiplikationsaufgaben umschreiben

Name: **Lösungsschlüssel**

Stelle fest, wie man die gezeigten Gruppen als eine Multiplikationsaufgabe ausdrücken könnte.

Bsp)

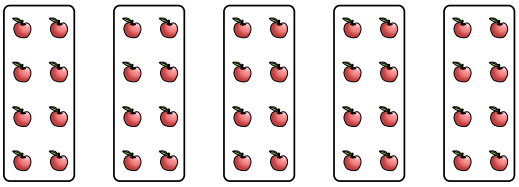

1)

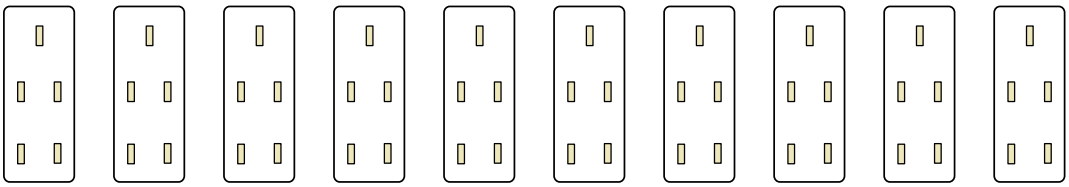

2)

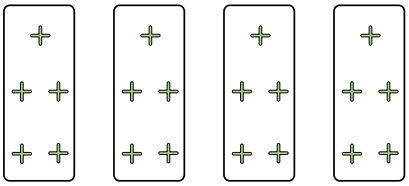

3)

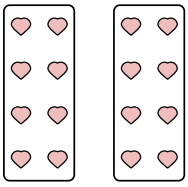

4)

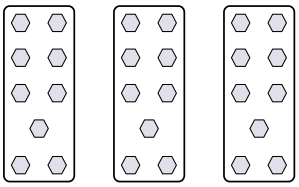

5)

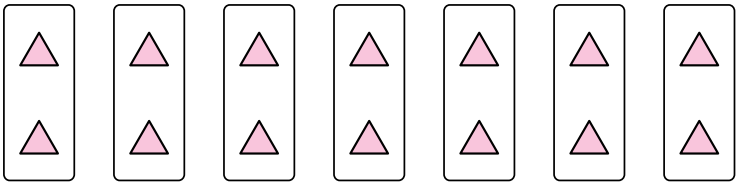

6)

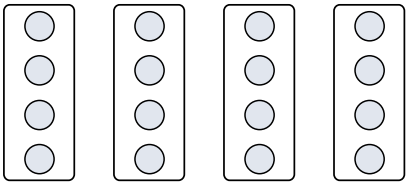

7)

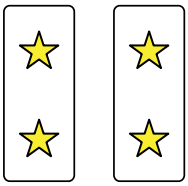

8)

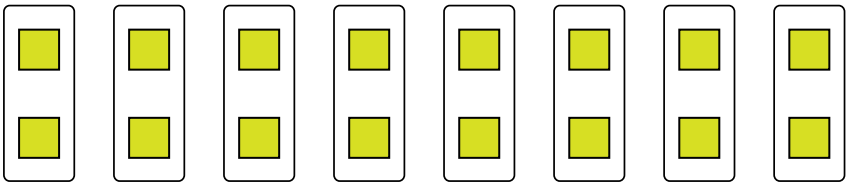

Antworten

Bsp. **5•8=40**

1. **10•5=50**
2. **4•5=20**
3. **2•8=16**
4. **3•9=27**
5. **7•2=14**
6. **4•4=16**
7. **2•2=4**
8. **8•2=16**

1-8	88	75	63	50	38	25	13	0

Multiplikationsaufgaben umschreiben Name:

Stelle fest, wie man die gezeigten Gruppen als eine Multiplikationsaufgabe ausdrücken könnte.

Bsp)

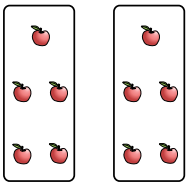

1)

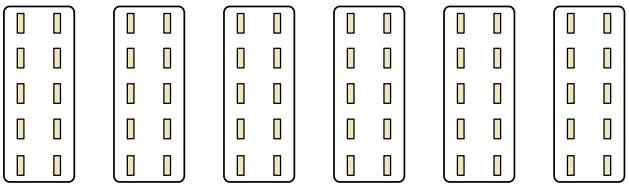

2)

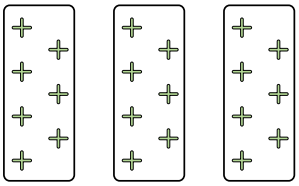

3)

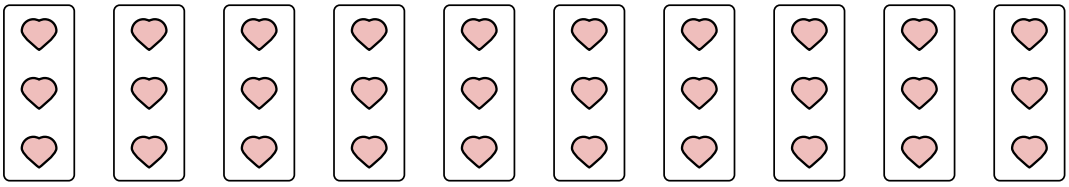

4)

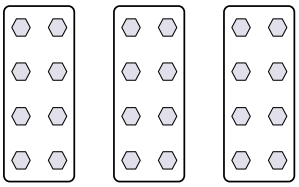

5)

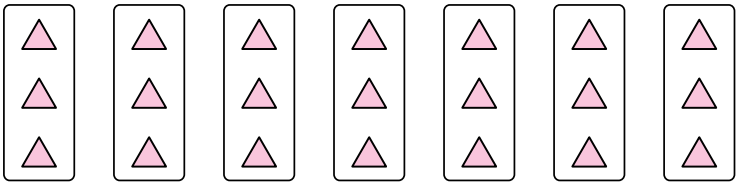

6)

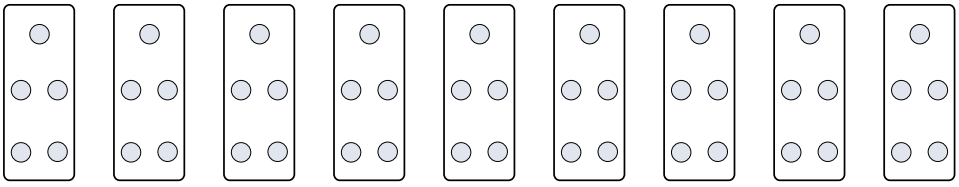

7)

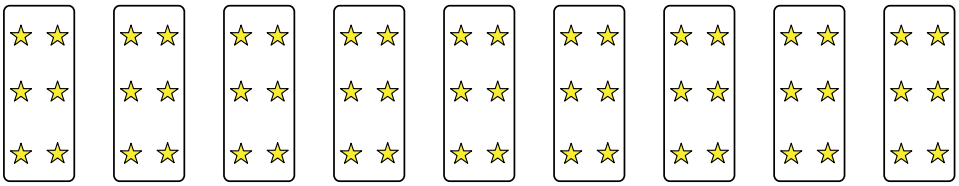

8)

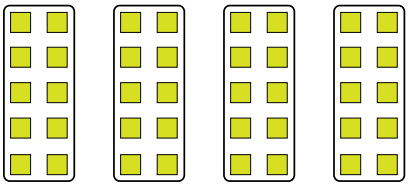

Antworten

Bsp. 2•5=10

1. _____
2. _____
3. _____
4. _____
5. _____
6. _____
7. _____
8. _____

1-8	88	75	63	50	38	25	13	0

Multiplikationsaufgaben umschreiben

Name: **Lösungsschlüssel**

Stelle fest, wie man die gezeigten Gruppen als eine Multiplikationsaufgabe ausdrücken könnte.

Bsp)

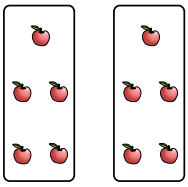

1)

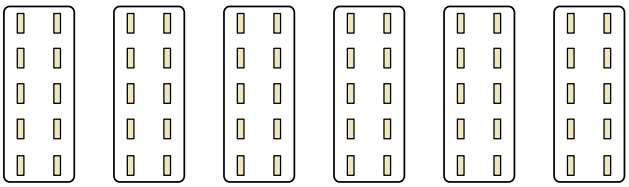

2)

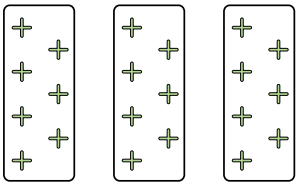

3)

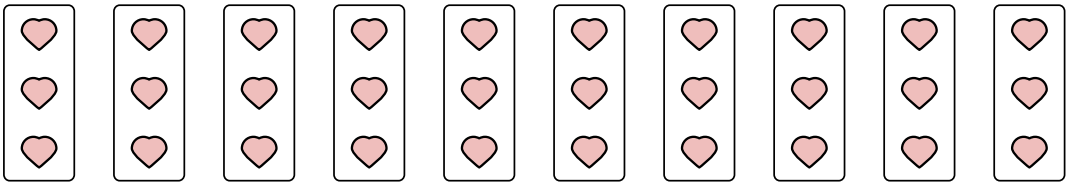

4)

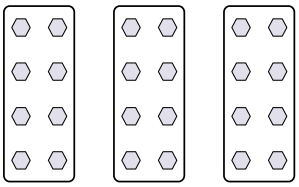

5)

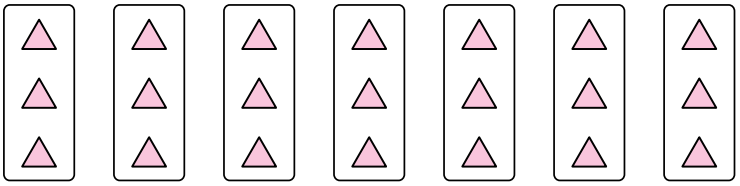

6)

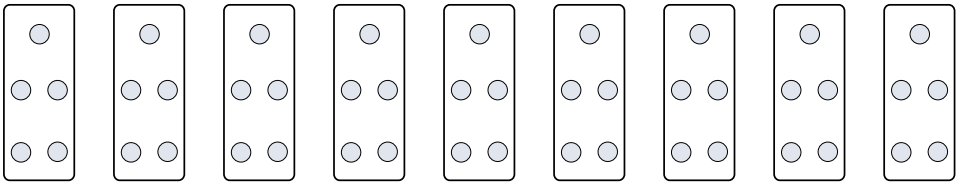

7)

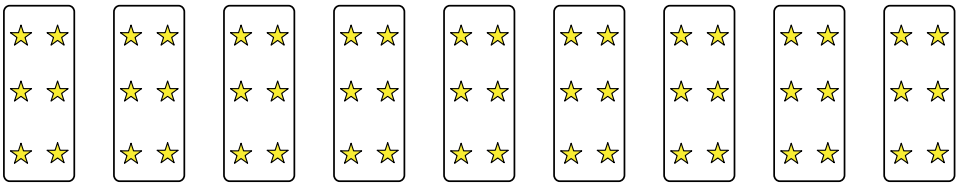

8)

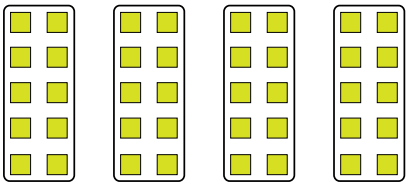

Antworten

Bsp. **2•5=10**

1. **6•10=60**
2. **3•7=21**
3. **10•3=30**
4. **3•8=24**
5. **7•3=21**
6. **9•5=45**
7. **9•6=54**
8. **4•10=40**

1-8	88	75	63	50	38	25	13	0

Multiplikationsaufgaben umschreiben Name:

Stelle fest, wie man die gezeigten Gruppen als eine Multiplikationsaufgabe ausdrücken könnte.

Bsp)

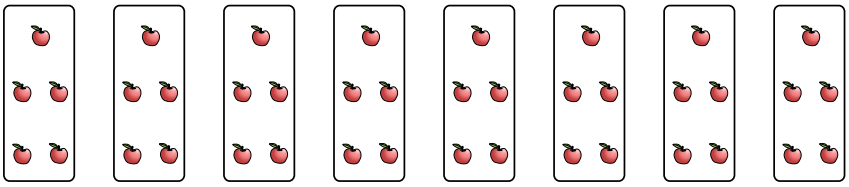

1)

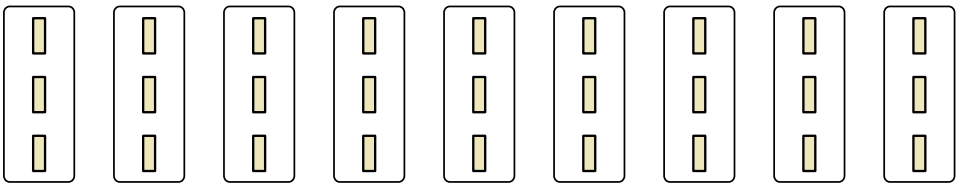

2)

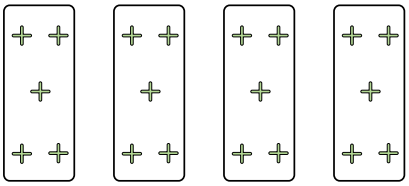

3)

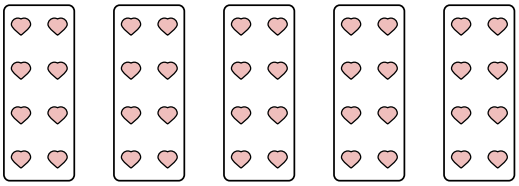

4)

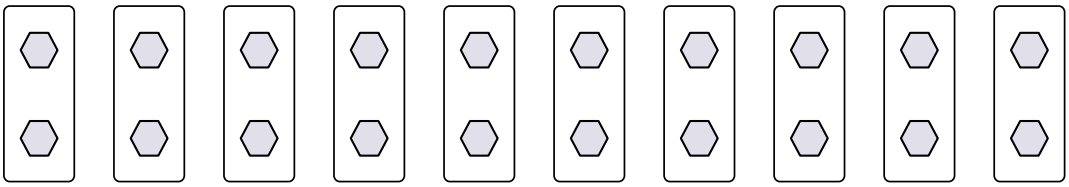

5)

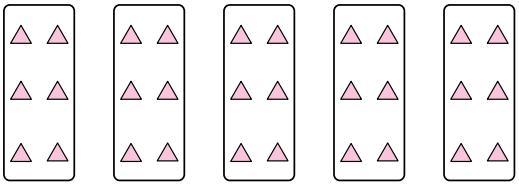

6)

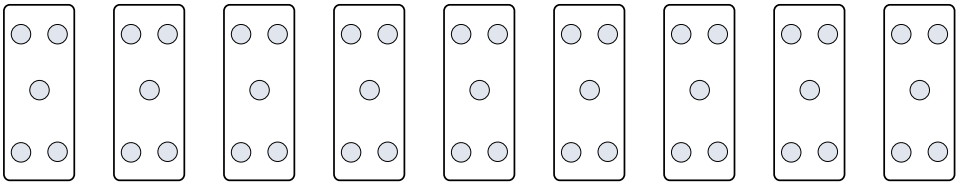

7)

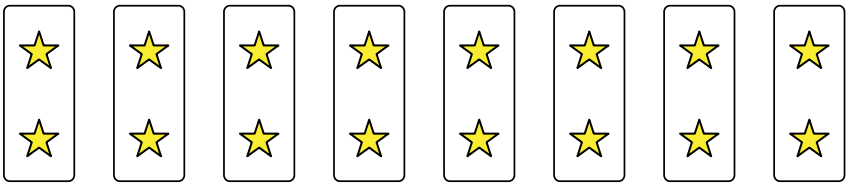

8)

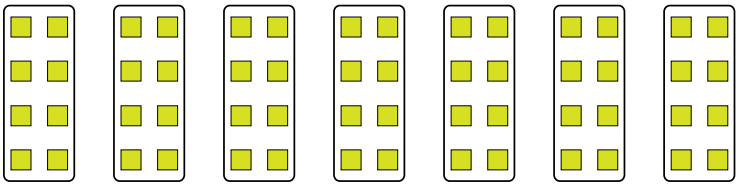

Antworten

Bsp. 8•5=40

1. _____
2. _____
3. _____
4. _____
5. _____
6. _____
7. _____
8. _____

1-8	88	75	63	50	38	25	13	0

Multiplikationsaufgaben umschreiben

Name: **Lösungsschlüssel**

Stelle fest, wie man die gezeigten Gruppen als eine Multiplikationsaufgabe ausdrücken könnte.

Bsp)

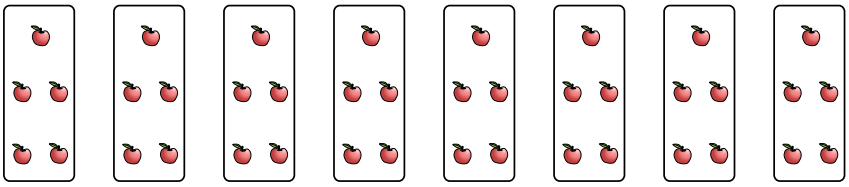

1)

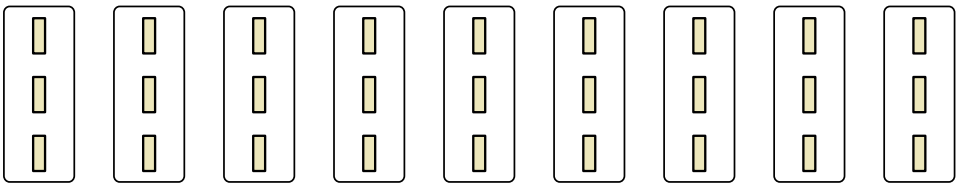

2)

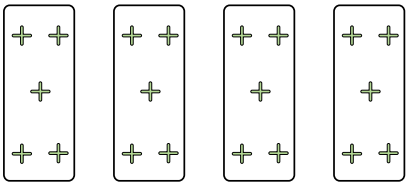

3)

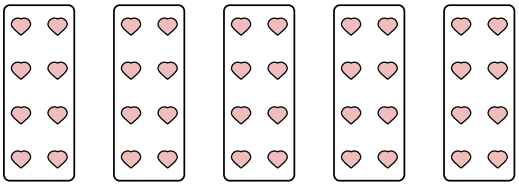

4)

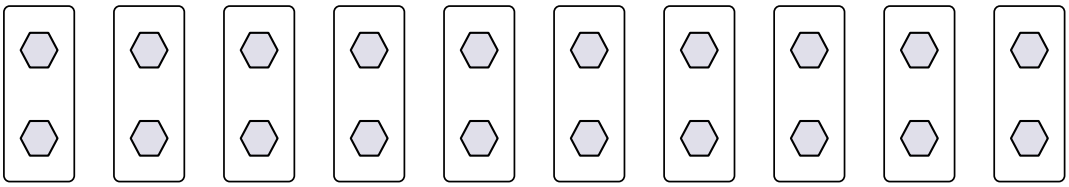

5)

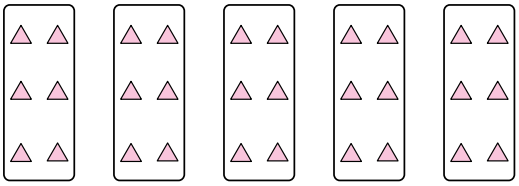

6)

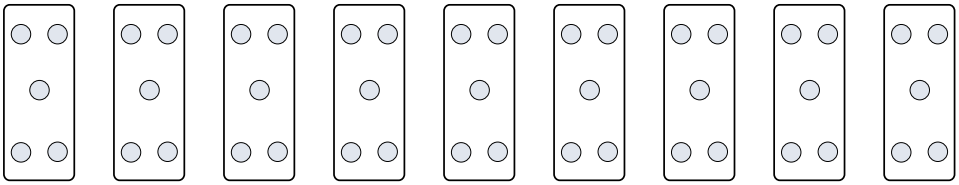

7)

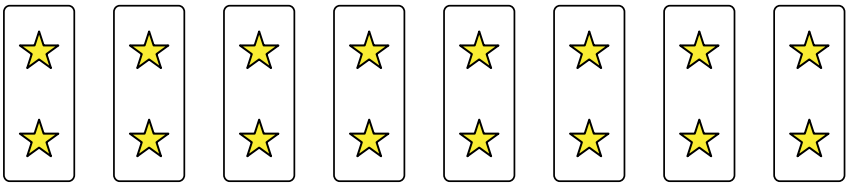

8)

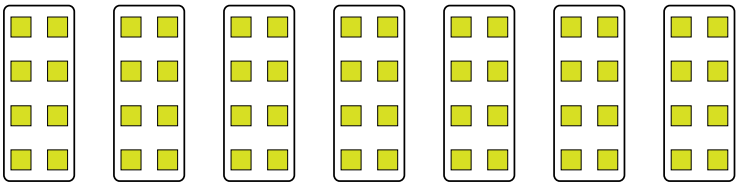

Antworten

Bsp.	8•5=40
1.	9•3=27
2.	4•5=20
3.	5•8=40
4.	10•2=20
5.	5•6=30
6.	9•5=45
7.	8•2=16
8.	7•8=56

1-8	88	75	63	50	38	25	13	0

Multiplikationsaufgaben umschreiben Name:

Stelle fest, wie man die gezeigten Gruppen als eine Multiplikationsaufgabe ausdrücken könnte.

Bsp)

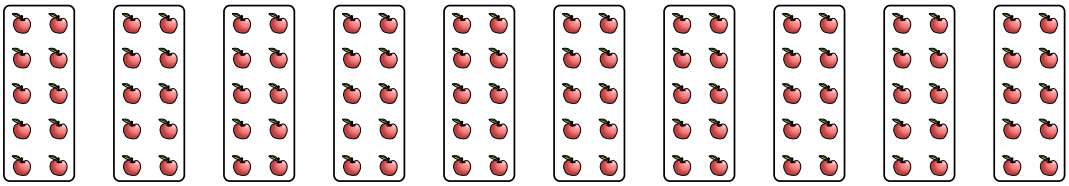

1)

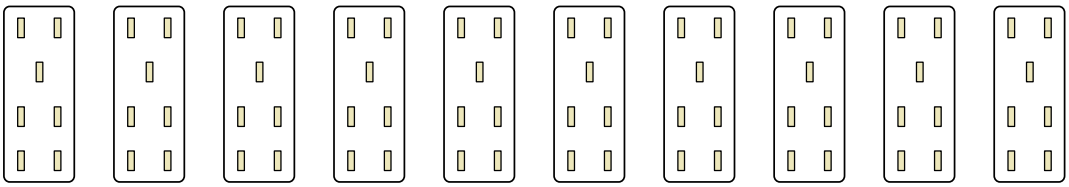

2)

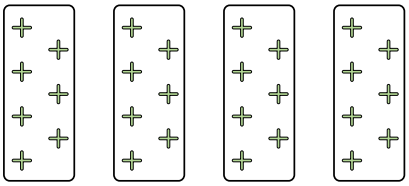

3)

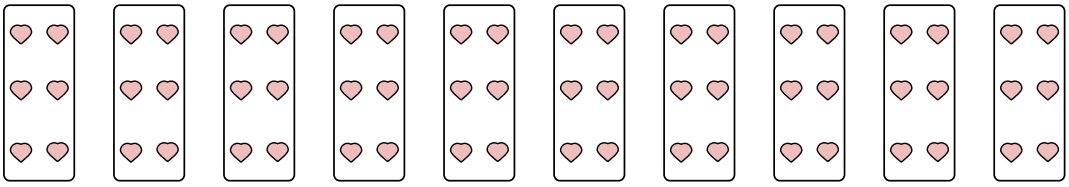

4)

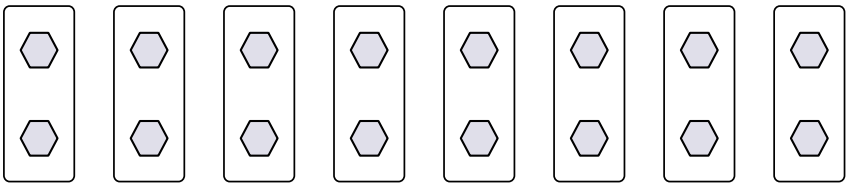

5)

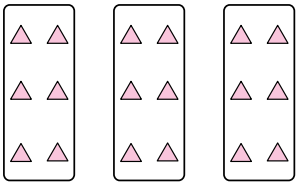

6)

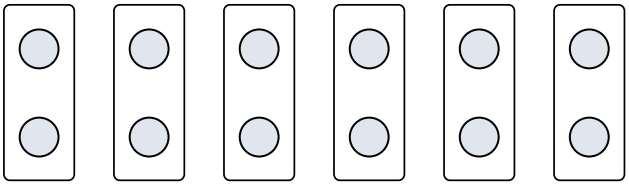

7)

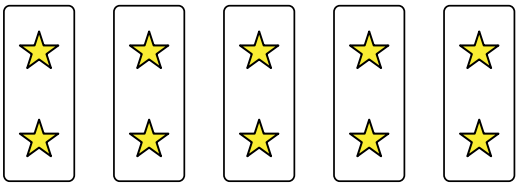

8)

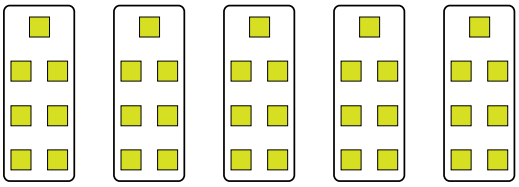

Antworten

Bsp. 10•10=100

1. _____
2. _____
3. _____
4. _____
5. _____
6. _____
7. _____
8. _____

1-8	88	75	63	50	38	25	13	0

Multiplikationsaufgaben umschreiben

Name: **Lösungsschlüssel**

Stelle fest, wie man die gezeigten Gruppen als eine Multiplikationsaufgabe ausdrücken könnte.

Bsp)

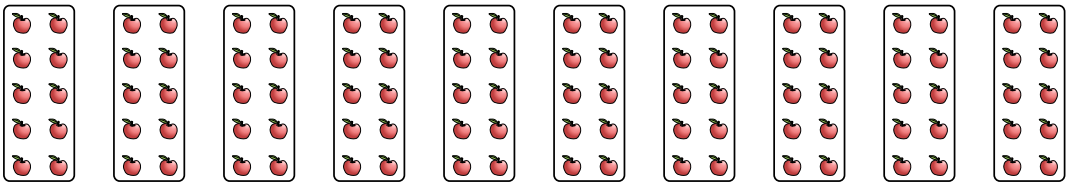

1)

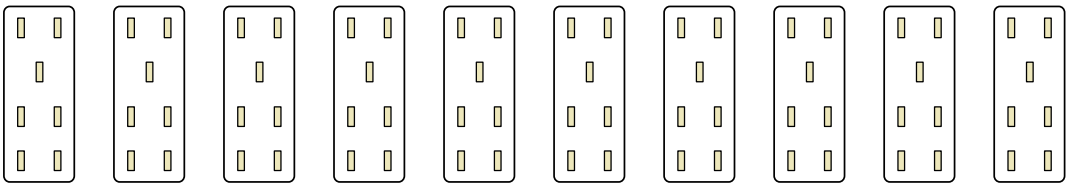

2)

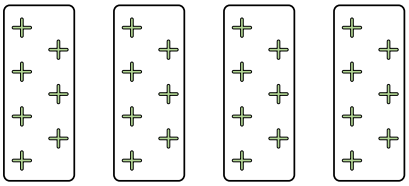

3)

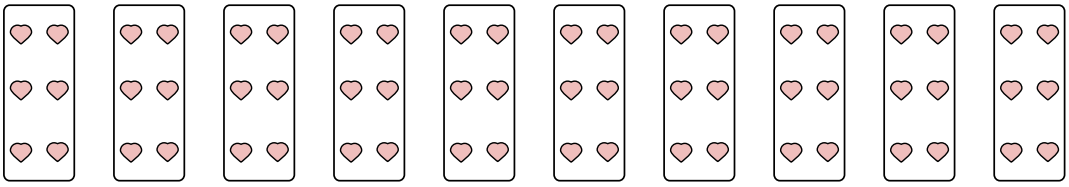

4)

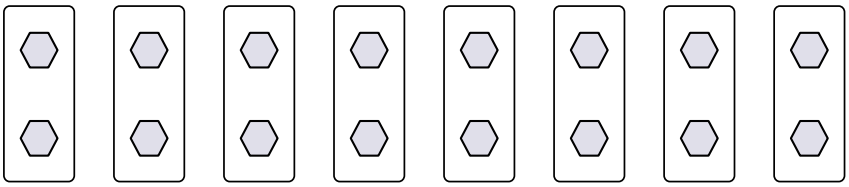

5)

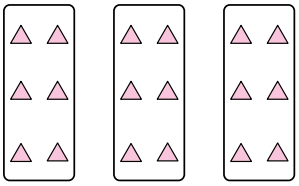

6)

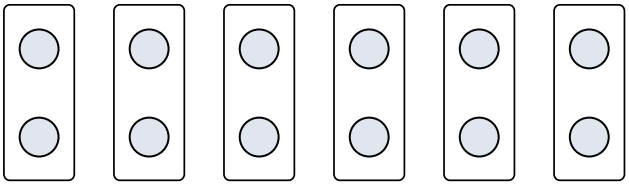

7)

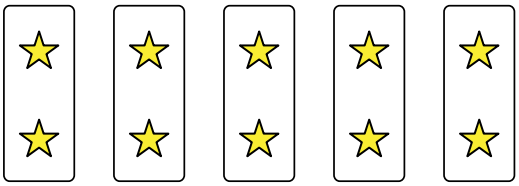

8)

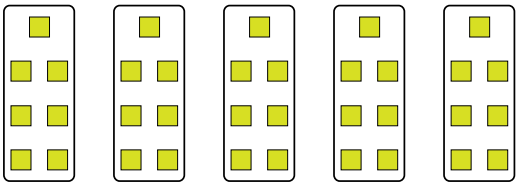

Antworten

Bsp. 10•10=100

1. 10•7=70
2. 4•7=28
3. 10•6=60
4. 8•2=16
5. 3•6=18
6. 6•2=12
7. 5•2=10
8. 5•7=35

1-8	88	75	63	50	38	25	13	0

Multiplikationsaufgaben umschreiben Name:

Stelle fest, wie man die gezeigten Gruppen als eine Multiplikationsaufgabe ausdrücken könnte.

Bsp)

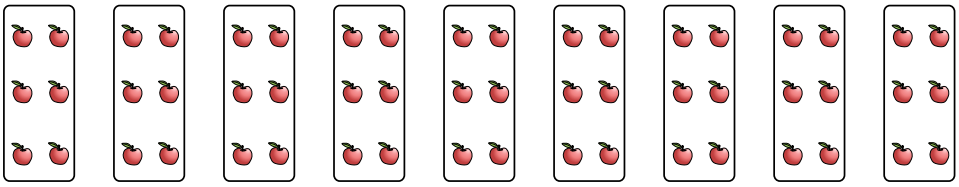

1)

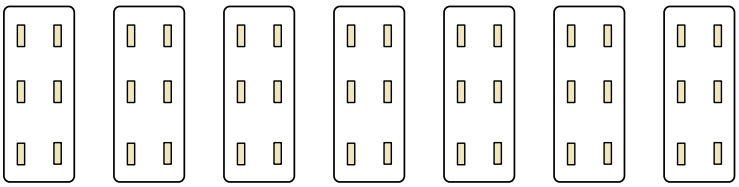

2)

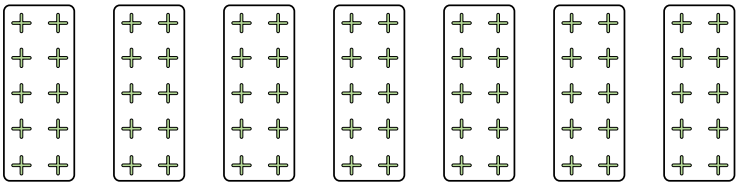

3)

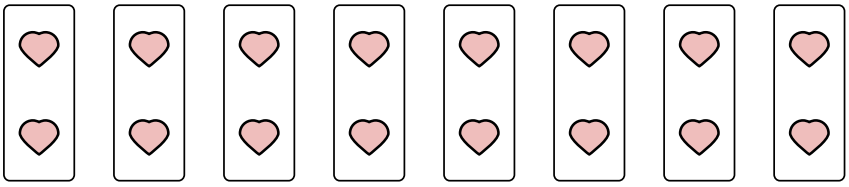

4)

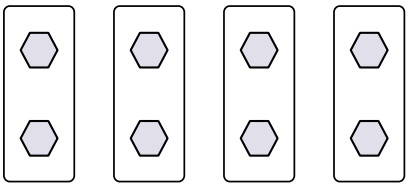

5)

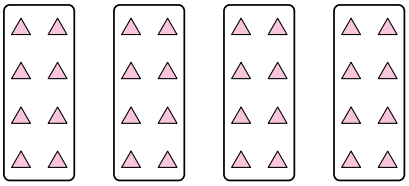

6)

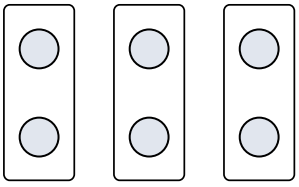

7)

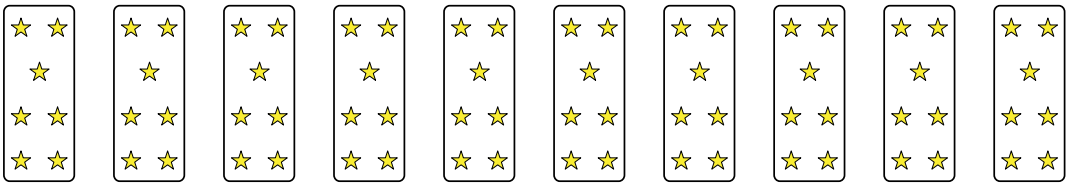

8)

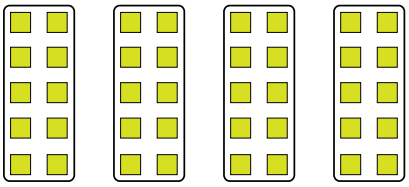

Antworten

Bsp. 9•6=54

1. _____
2. _____
3. _____
4. _____
5. _____
6. _____
7. _____
8. _____

1-8	88	75	63	50	38	25	13	0

Multiplikationsaufgaben umschreiben

Name: **Lösungsschlüssel**

Stelle fest, wie man die gezeigten Gruppen als eine Multiplikationsaufgabe ausdrücken könnte.

Bsp)

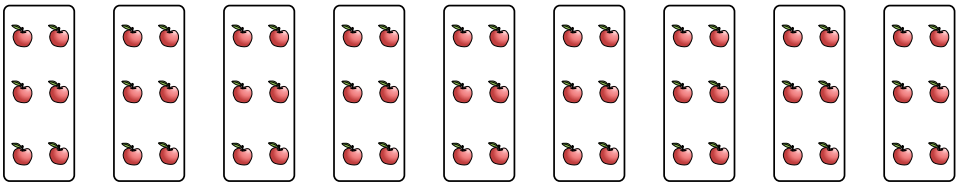

1)

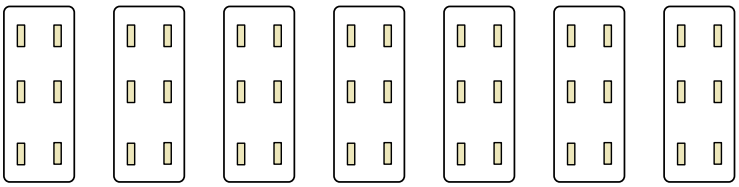

2)

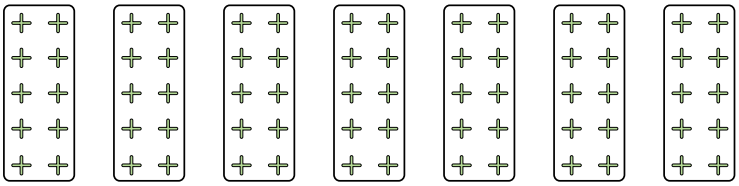

3)

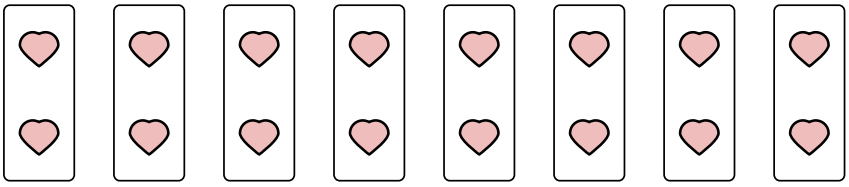

4)

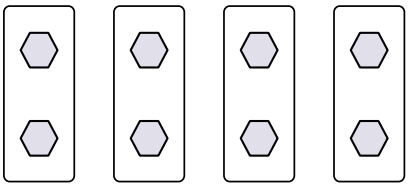

5)

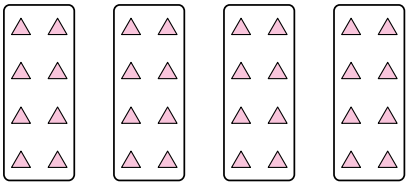

6)

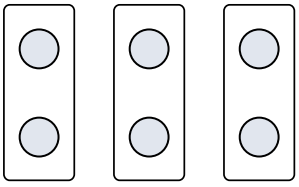

7)

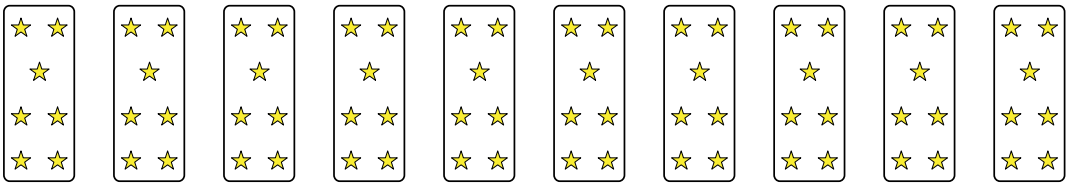

8)

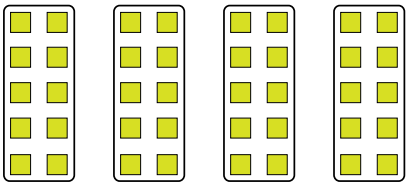

Antworten

Bsp. **9•6=54**

1. **7•6=42**
2. **7•10=70**
3. **8•2=16**
4. **4•2=8**
5. **4•8=32**
6. **3•2=6**
7. **10•7=70**
8. **4•10=40**

1-8	88	75	63	50	38	25	13	0

Multiplikationsaufgaben umschreiben

Name:

Stelle fest, wie man die gezeigten Gruppen als eine Multiplikationsaufgabe ausdrücken könnte.

Bsp)

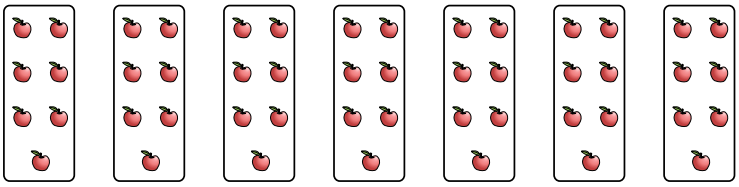

1)

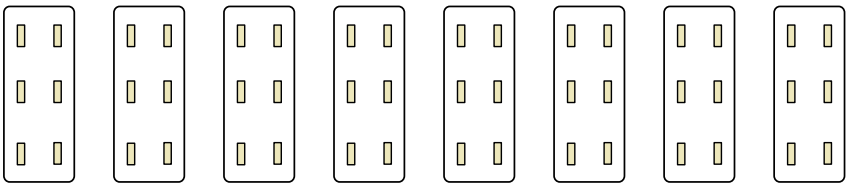

2)

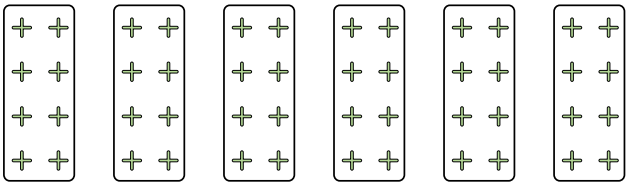

3)

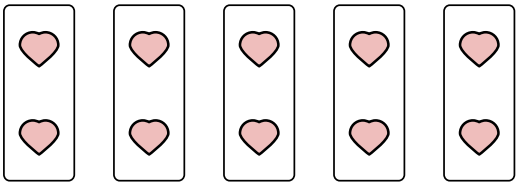

4)

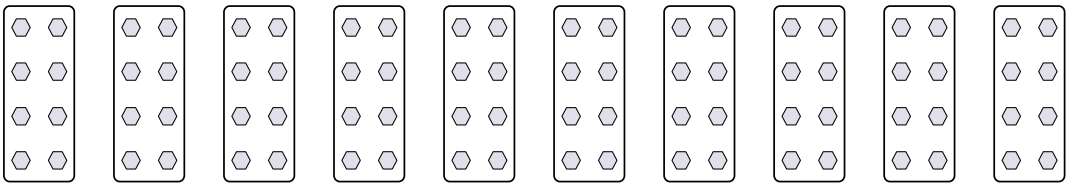

5)

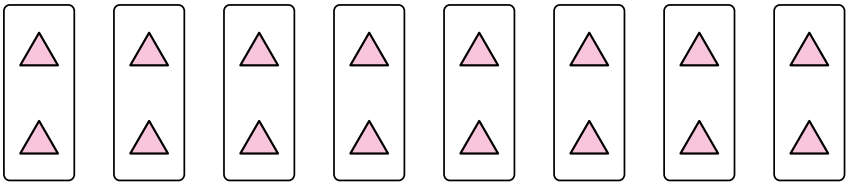

6)

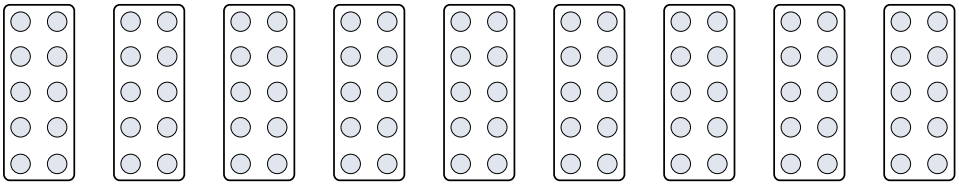

7)

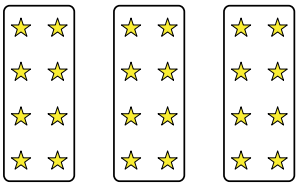

8)

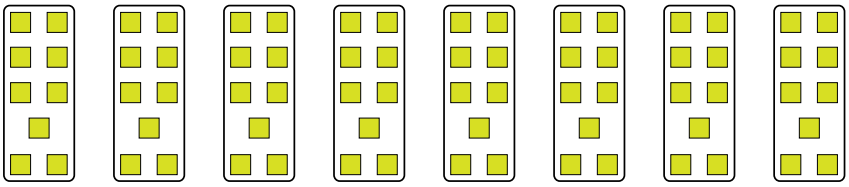

Antworten

Bsp. 7•7=49

1. _____
2. _____
3. _____
4. _____
5. _____
6. _____
7. _____
8. _____

1-8	88	75	63	50	38	25	13	0

Multiplikationsaufgaben umschreiben

Name: **Lösungsschlüssel**

Stelle fest, wie man die gezeigten Gruppen als eine Multiplikationsaufgabe ausdrücken könnte.

Bsp)

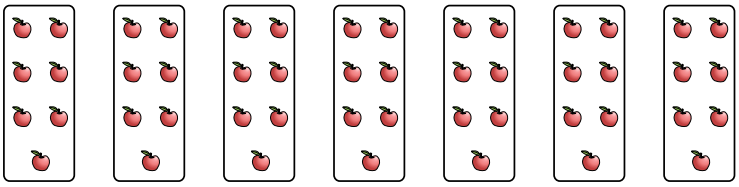

1)

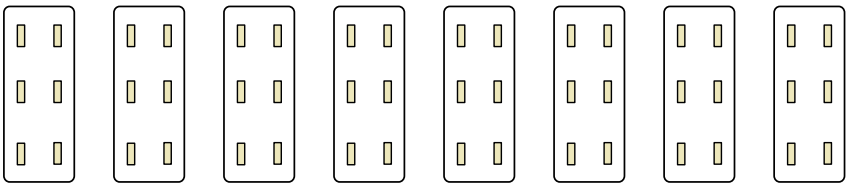

2)

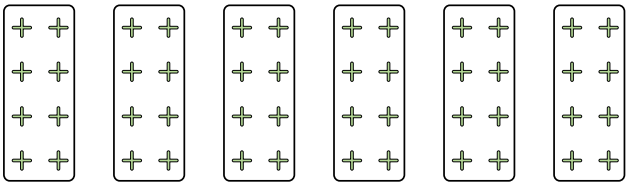

3)

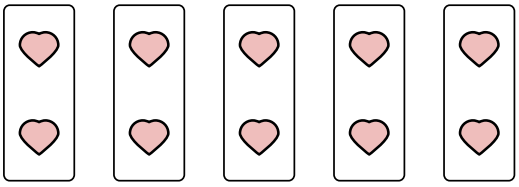

4)

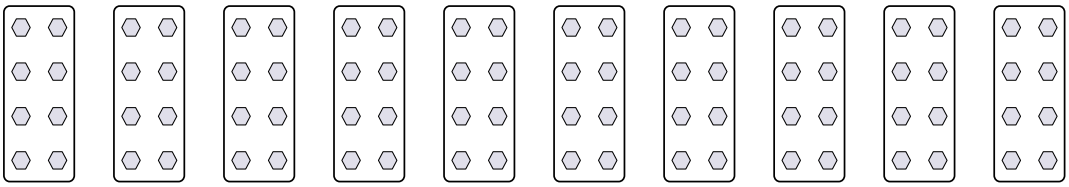

5)

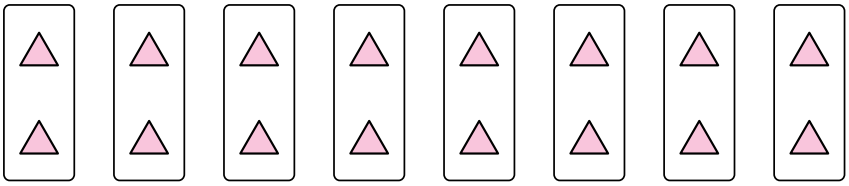

6)

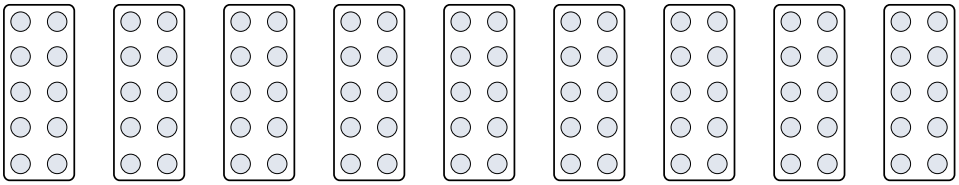

7)

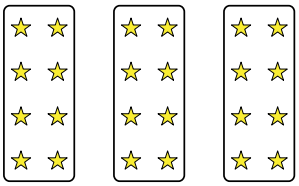

8)

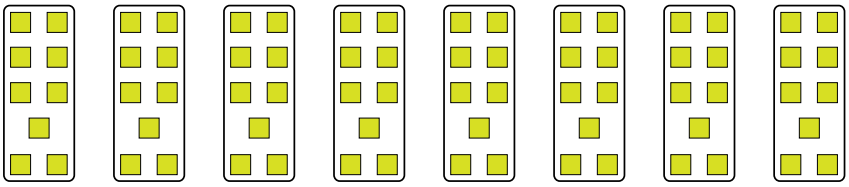

Antworten

Bsp. **7•7=49**

1. **8•6=48**
2. **6•8=48**
3. **5•2=10**
4. **10•8=80**
5. **8•2=16**
6. **9•10=90**
7. **3•8=24**
8. **8•9=72**

1-8	88	75	63	50	38	25	13	0

Multiplikationsaufgaben umschreiben Name:

Stelle fest, wie man die gezeigten Gruppen als eine Multiplikationsaufgabe ausdrücken könnte.

Bsp)

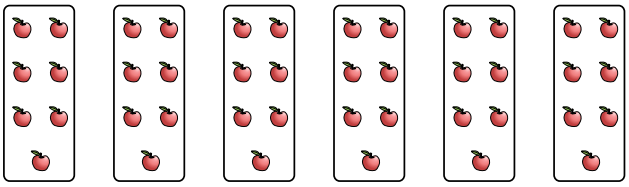

1)

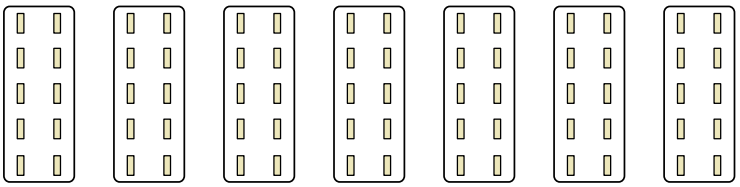

2)

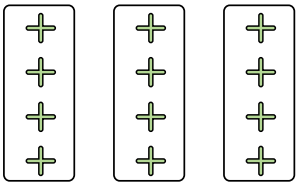

3)

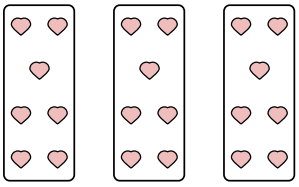

4)

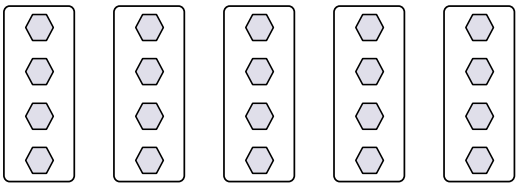

5)

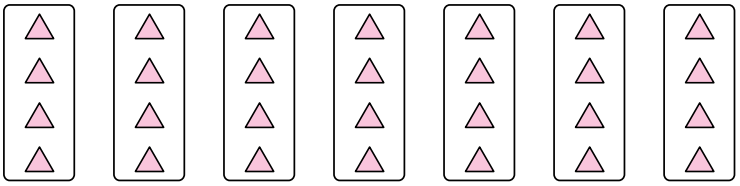

6)

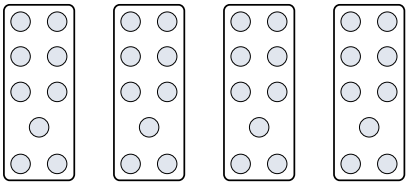

7)

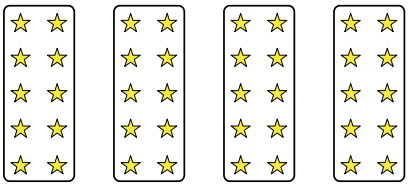

8)

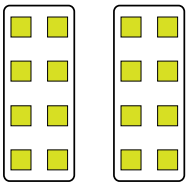

Antworten

Bsp. 6•7=42

1. _____

2. _____

3. _____

4. _____

5. _____

6. _____

7. _____

8. _____

1-8	88	75	63	50	38	25	13	0

Multiplikationsaufgaben umschreiben

Name: **Lösungsschlüssel**

Stelle fest, wie man die gezeigten Gruppen als eine Multiplikationsaufgabe ausdrücken könnte.

Bsp)

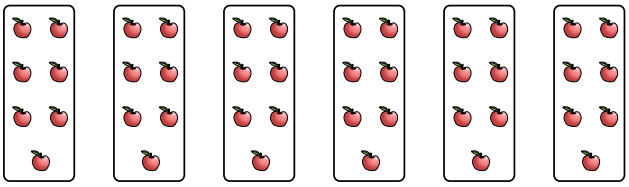

1)

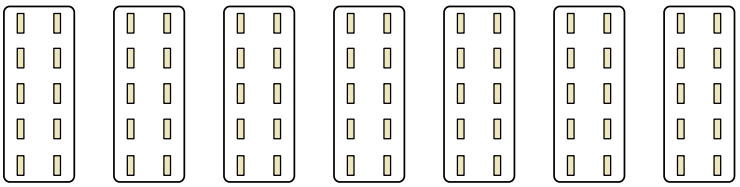

2)

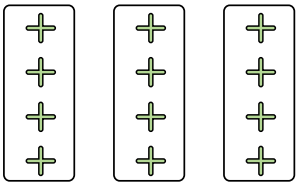

3)

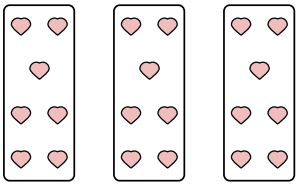

4)

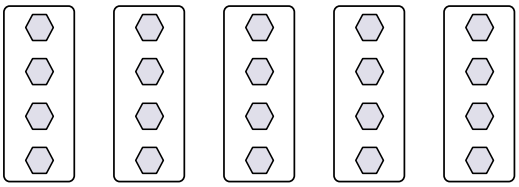

5)

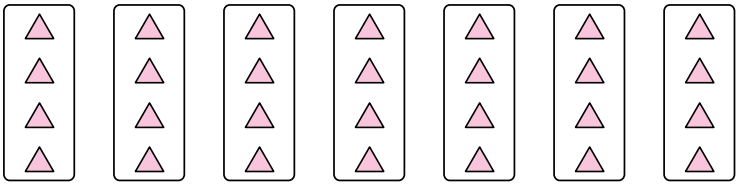

6)

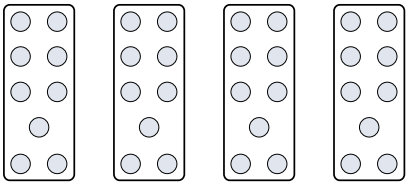

7)

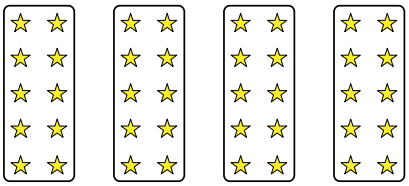

8)

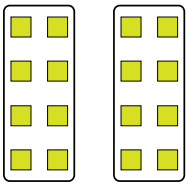

Antworten

Bsp.	6•7=42
1.	7•10=70
2.	3•4=12
3.	3•7=21
4.	5•4=20
5.	7•4=28
6.	4•9=36
7.	4•10=40
8.	2•8=16

1-8	88	75	63	50	38	25	13	0

Multiplikationsaufgaben umschreiben Name:

Stelle fest, wie man die gezeigten Gruppen als eine Multiplikationsaufgabe ausdrücken könnte.

Bsp)

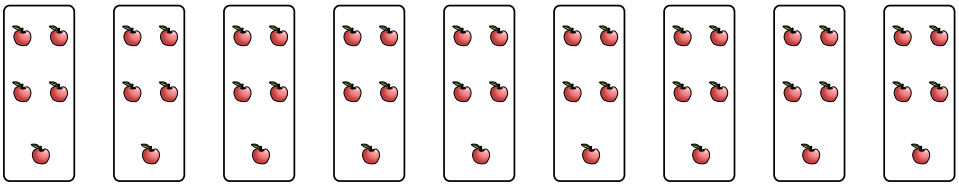

1)

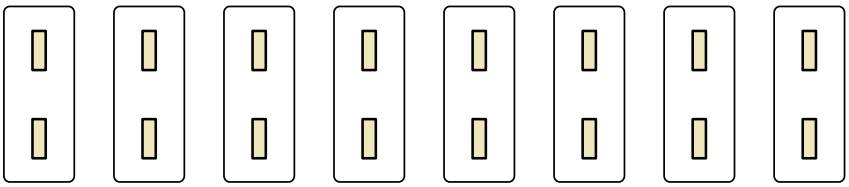

2)

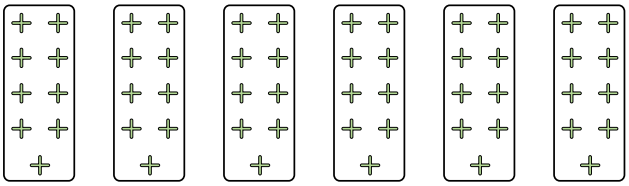

3)

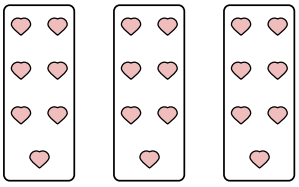

4)

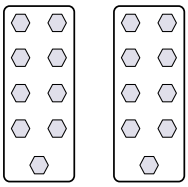

5)

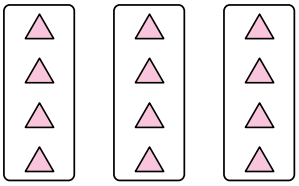

6)

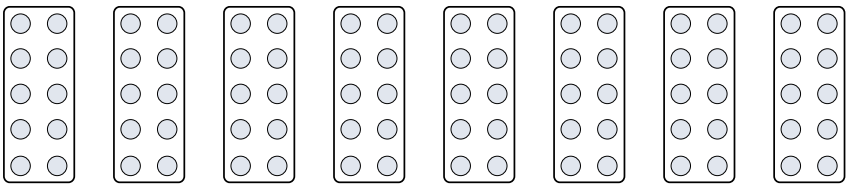

7)

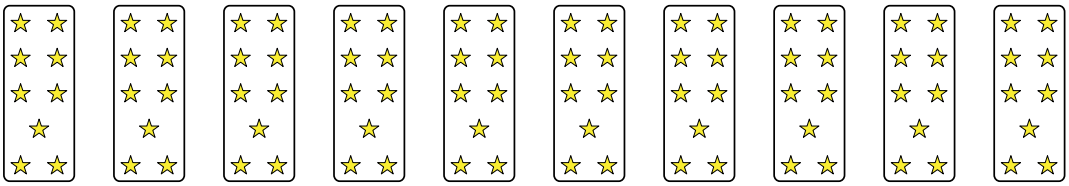

8)

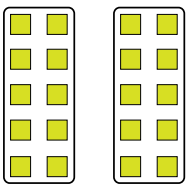

Antworten

Bsp. 9•5=45

1. _____
2. _____
3. _____
4. _____
5. _____
6. _____
7. _____
8. _____

1-8	88	75	63	50	38	25	13	0

Multiplikationsaufgaben umschreiben Name: **Lösungsschlüssel**

Stelle fest, wie man die gezeigten Gruppen als eine Multiplikationsaufgabe ausdrücken könnte.

Bsp)

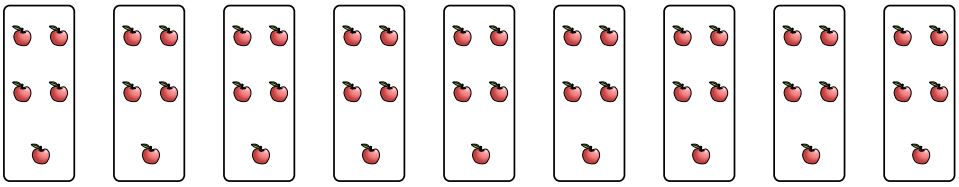

1)

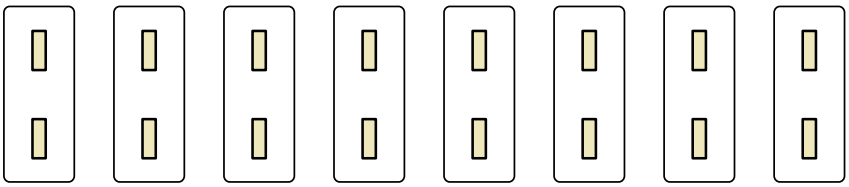

2)

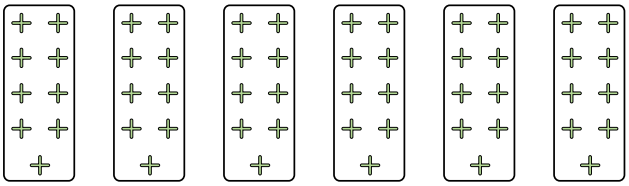

3)

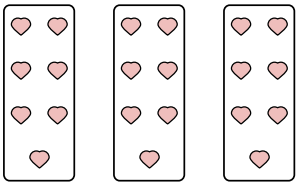

4)

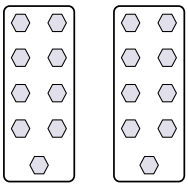

5)

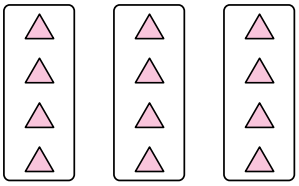

6)

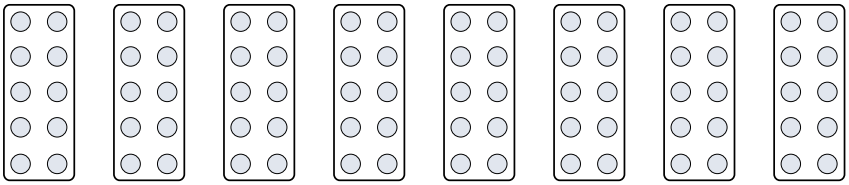

7)

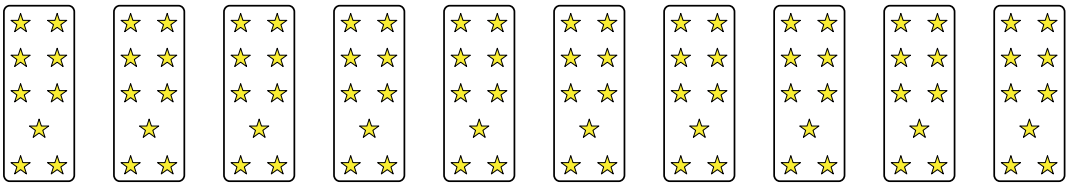

8)

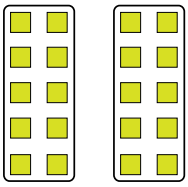

Antworten

Bsp. 9•5=45

1. 8•2=16
2. 6•9=54
3. 3•7=21
4. 2•9=18
5. 3•4=12
6. 8•10=80
7. 10•9=90
8. 2•10=20

1-8	88	75	63	50	38	25	13	0

Multiplikationsaufgaben umschreiben Name:

Stelle fest, wie man die gezeigten Gruppen als eine Multiplikationsaufgabe ausdrücken könnte.

Bsp)

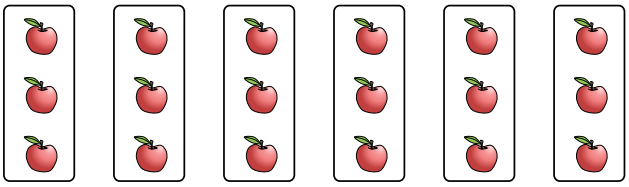

1)

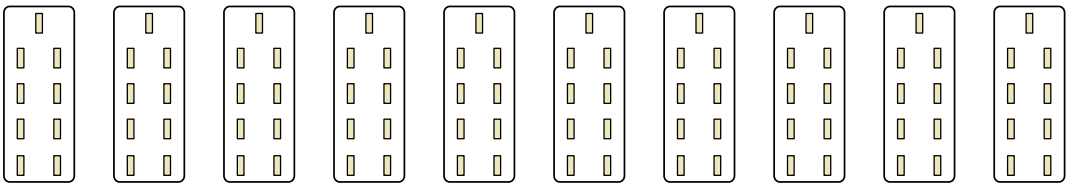

2)

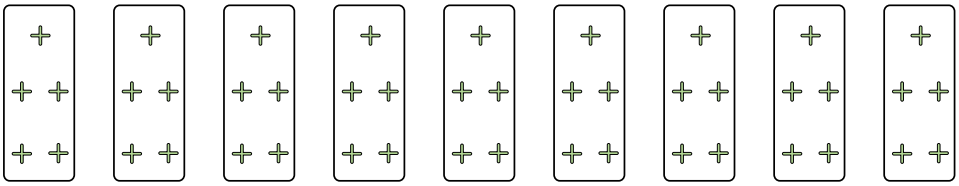

3)

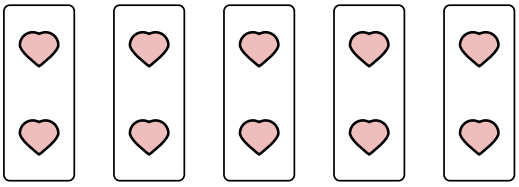

4)

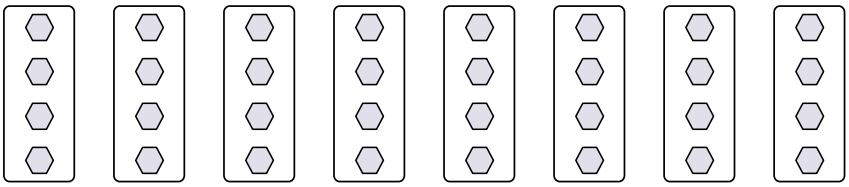

5)

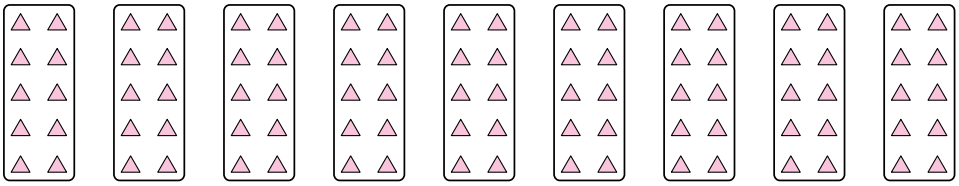

6)

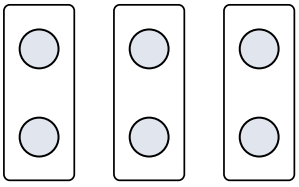

7)

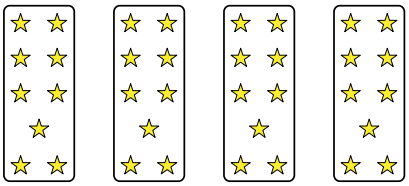

8)

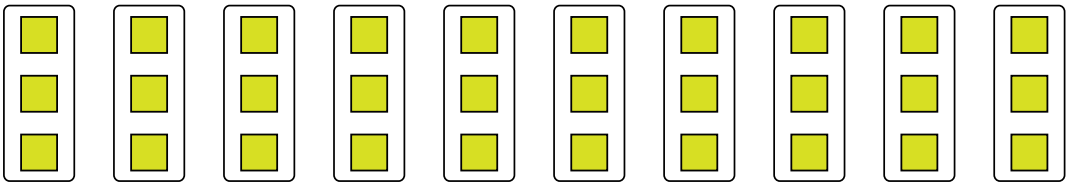

Antworten

Bsp. 6•3=18

1. _____

2. _____

3. _____

4. _____

5. _____

6. _____

7. _____

8. _____

1-8	88	75	63	50	38	25	13	0

Multiplikationsaufgaben umschreiben

Name: **Lösungsschlüssel**

Stelle fest, wie man die gezeigten Gruppen als eine Multiplikationsaufgabe ausdrücken könnte.

Bsp)

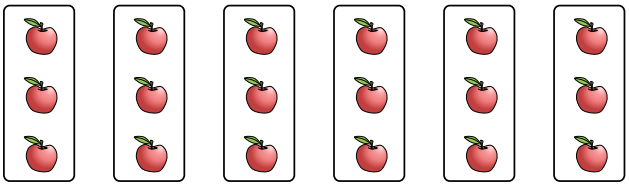

1)

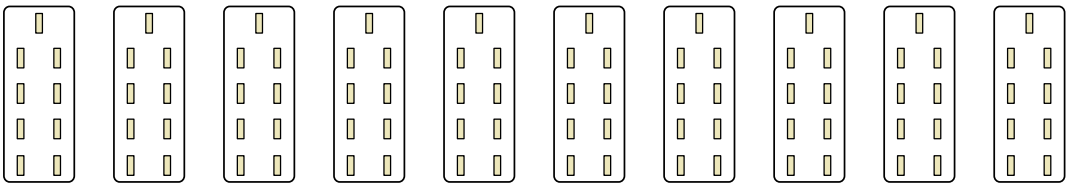

2)

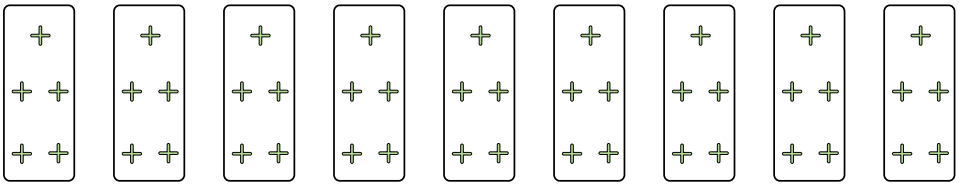

3)

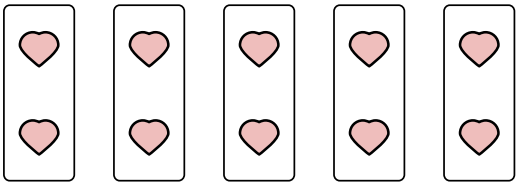

4)

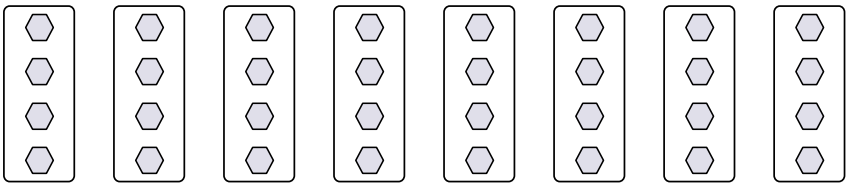

5)

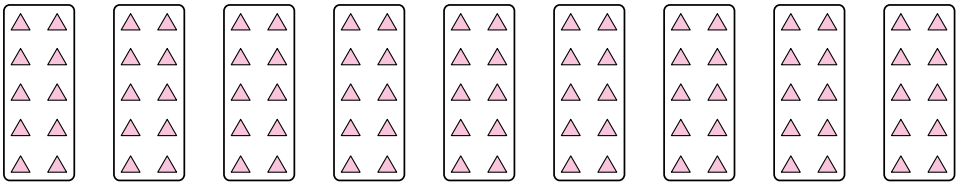

6)

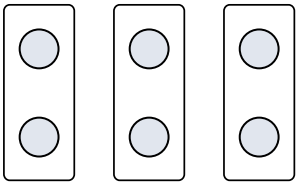

7)

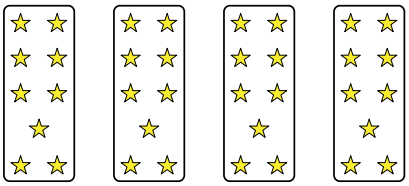

8)

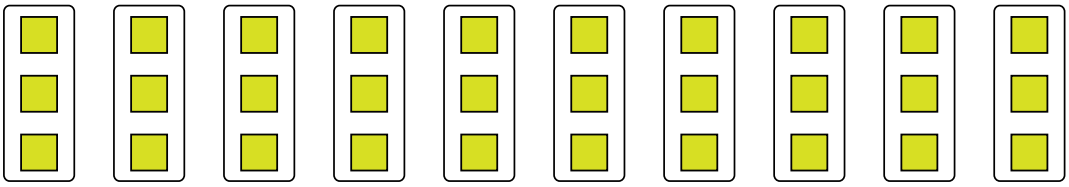

Antworten

Bsp. **6•3=18**

1. **10•9=90**
2. **9•5=45**
3. **5•2=10**
4. **8•4=32**
5. **9•10=90**
6. **3•2=6**
7. **4•9=36**
8. **10•3=30**

1-8	88	75	63	50	38	25	13	0