Multiplikationsaufgaben umschreiben Name:

Stelle fest, wie man die gezeigten Gruppen als eine Multiplikationsaufgabe ausdrücken könnte.

Bsp)

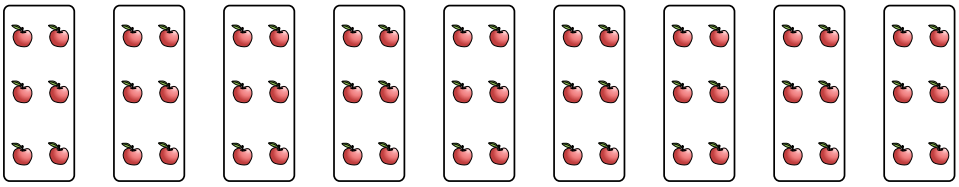

1)

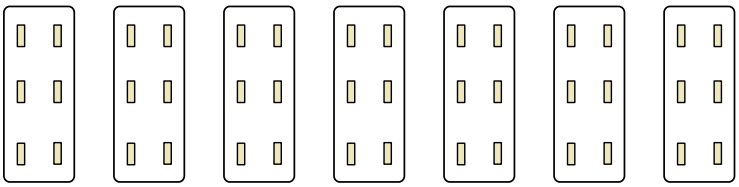

2)

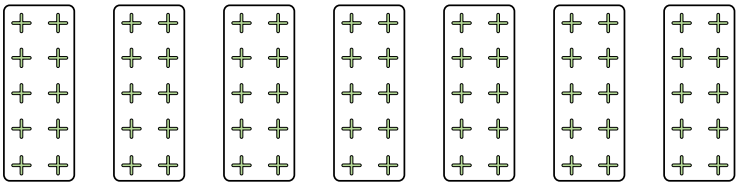

3)

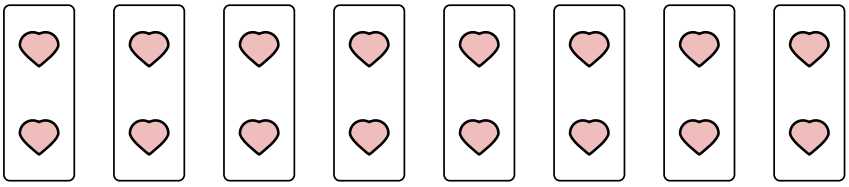

4)

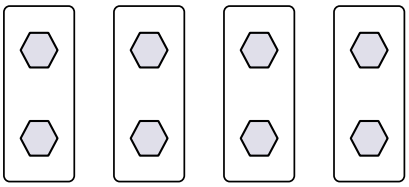

5)

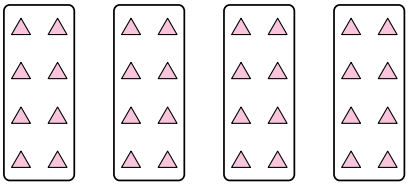

6)

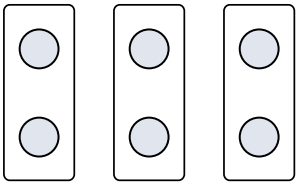

7)

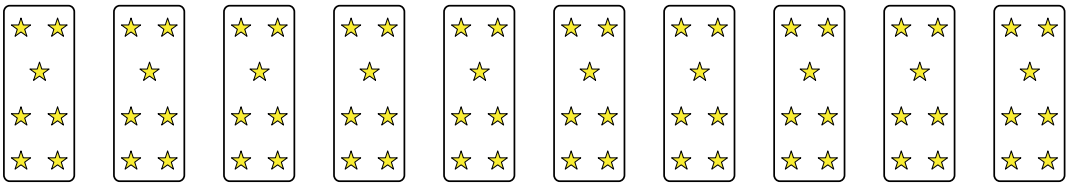

8)

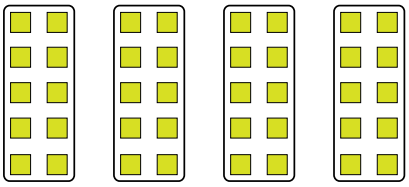

Antworten

Bsp. 9•6=54

1. _____
2. _____
3. _____
4. _____
5. _____
6. _____
7. _____
8. _____

1-8	88	75	63	50	38	25	13	0

Multiplikationsaufgaben umschreiben

Name: **Lösungsschlüssel**

Stelle fest, wie man die gezeigten Gruppen als eine Multiplikationsaufgabe ausdrücken könnte.

Bsp)

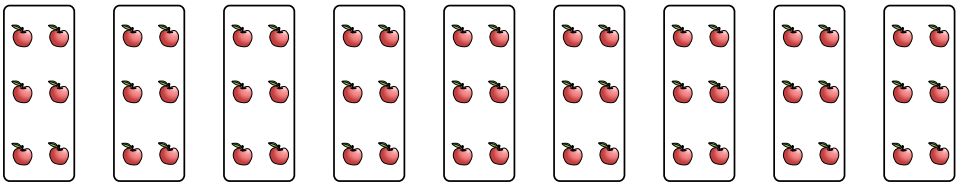

1)

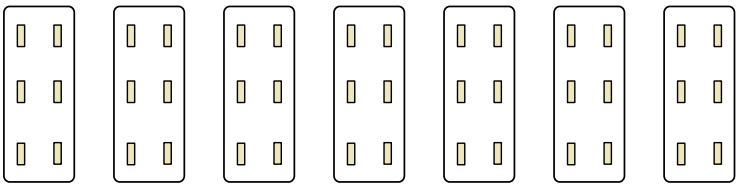

2)

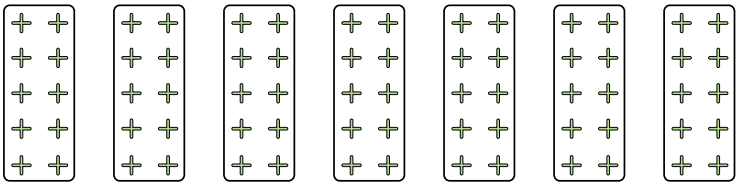

3)

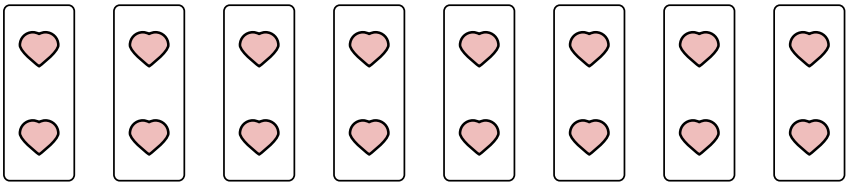

4)

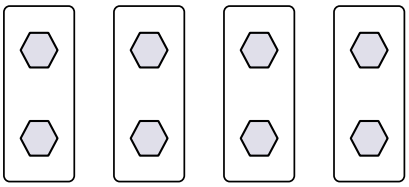

5)

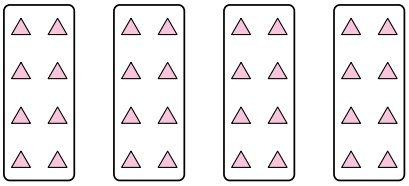

6)

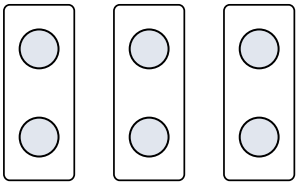

7)

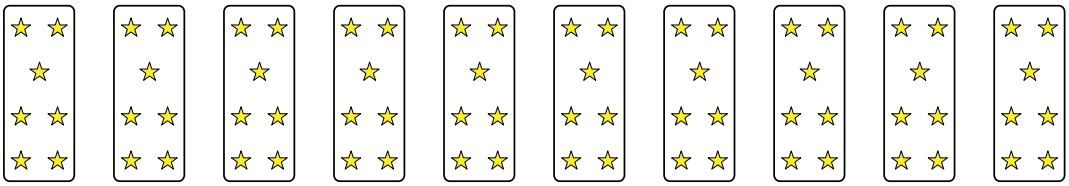

8)

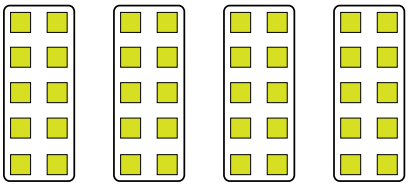

Antworten

Bsp. **9•6=54**

1. **7•6=42**
2. **7•10=70**
3. **8•2=16**
4. **4•2=8**
5. **4•8=32**
6. **3•2=6**
7. **10•7=70**
8. **4•10=40**

1-8	88	75	63	50	38	25	13	0