Multiplikationsaufgaben umschreiben Name:

Stelle fest, wie man die gezeigten Gruppen als eine Multiplikationsaufgabe ausdrücken könnte.

Bsp)

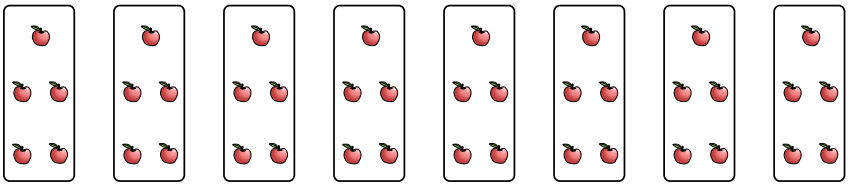

1)

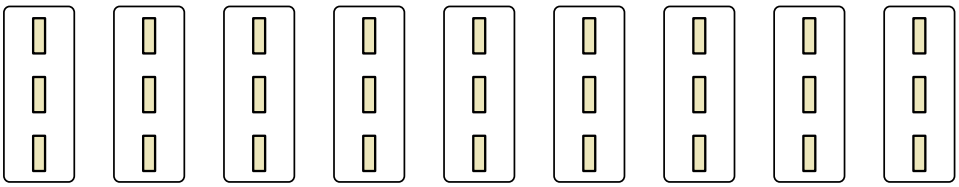

2)

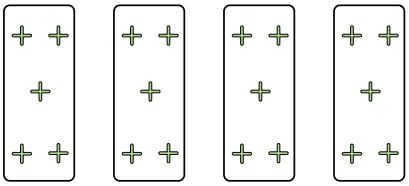

3)

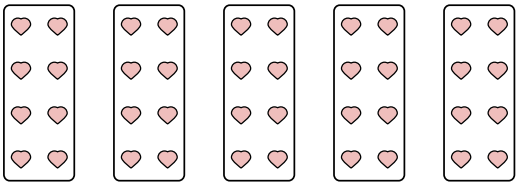

4)

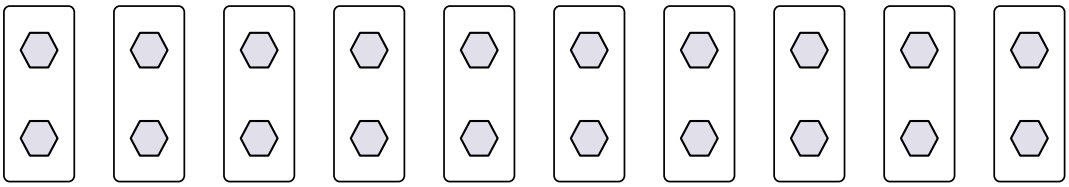

5)

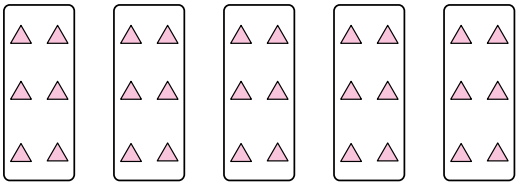

6)

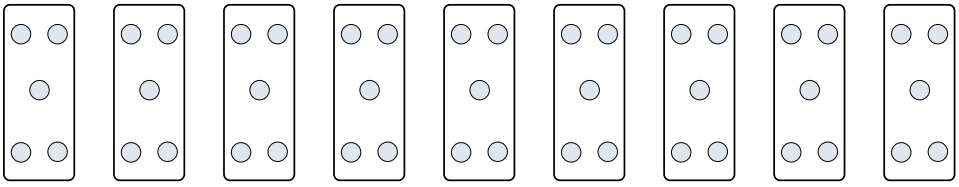

7)

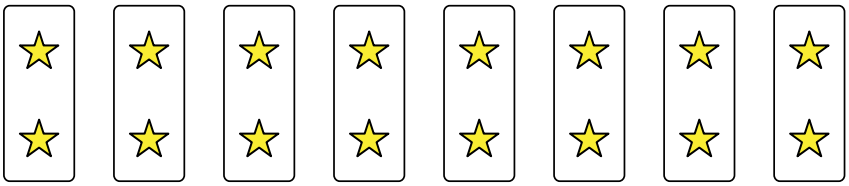

8)

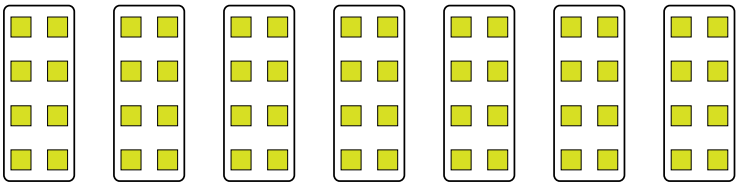

Antworten

Bsp. 8•5=40

1. _____
2. _____
3. _____
4. _____
5. _____
6. _____
7. _____
8. _____

1-8	88	75	63	50	38	25	13	0

Multiplikationsaufgaben umschreiben

Name: **Lösungsschlüssel**

Stelle fest, wie man die gezeigten Gruppen als eine Multiplikationsaufgabe ausdrücken könnte.

Bsp)

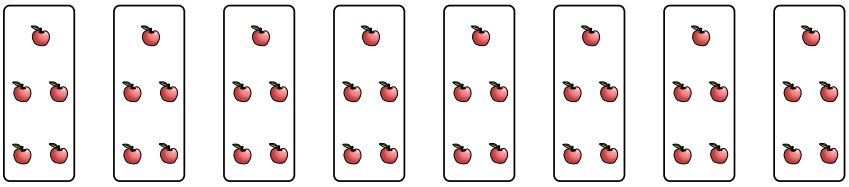

1)

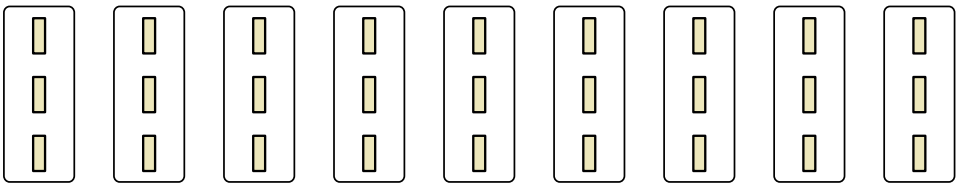

2)

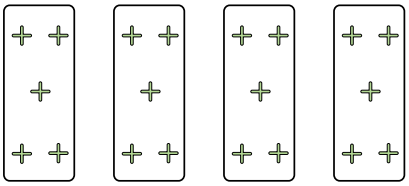

3)

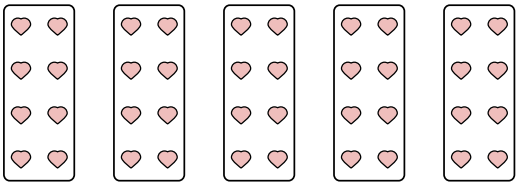

4)

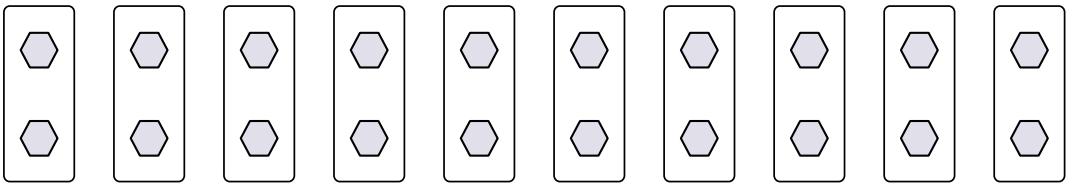

5)

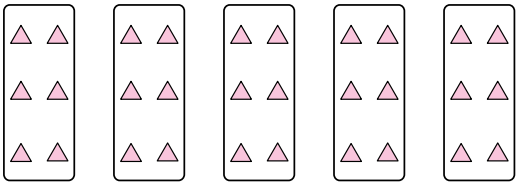

6)

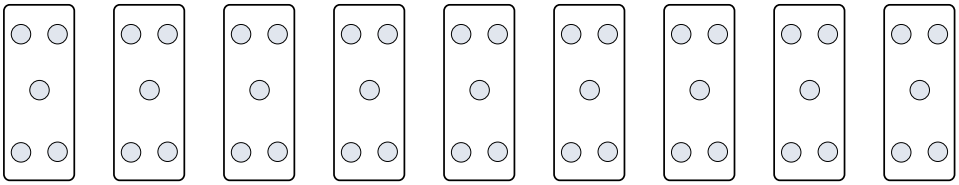

7)

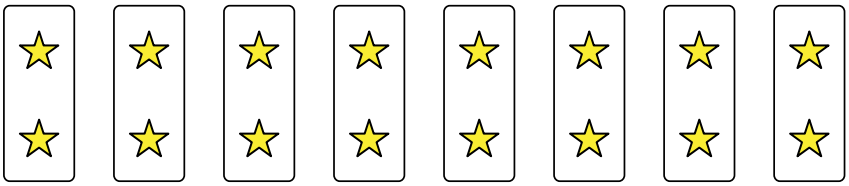

8)

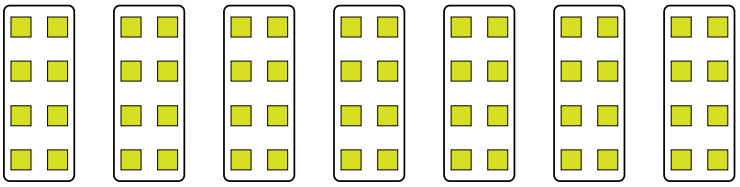

Antworten

Bsp.	8•5=40
1.	9•3=27
2.	4•5=20
3.	5•8=40
4.	10•2=20
5.	5•6=30
6.	9•5=45
7.	8•2=16
8.	7•8=56

1-8	88	75	63	50	38	25	13	0