Multiplikationsaufgaben umschreiben Name:

Stelle fest, wie man die gezeigten Gruppen als eine Multiplikationsaufgabe ausdrücken könnte.

Bsp)

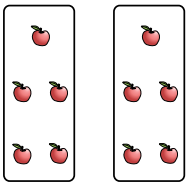

1)

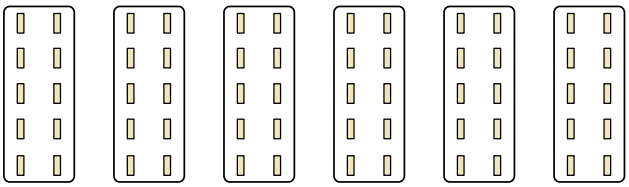

2)

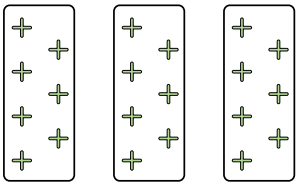

3)

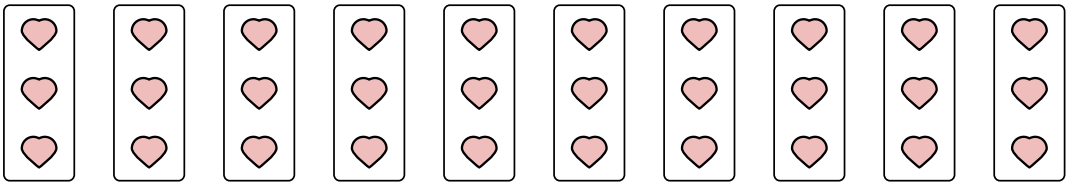

4)

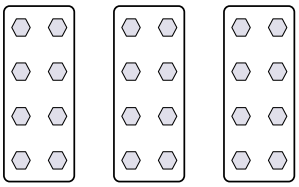

5)

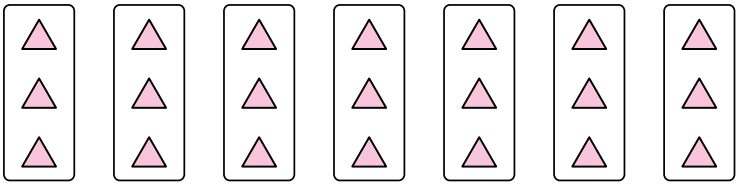

6)

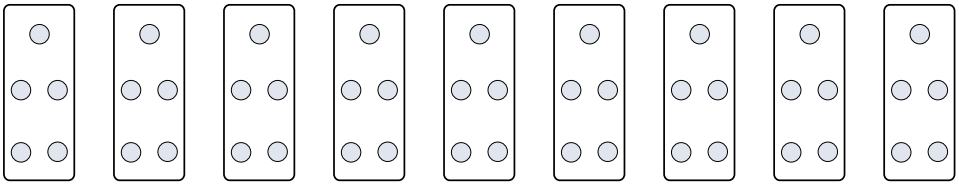

7)

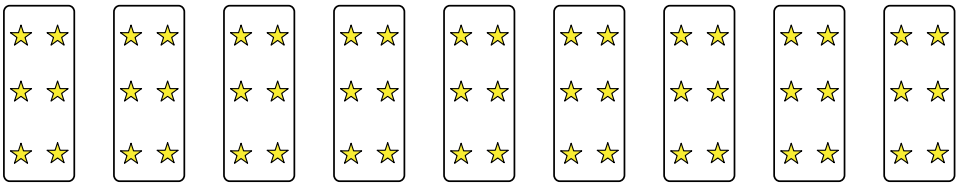

8)

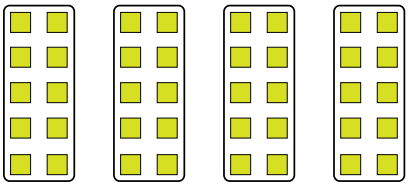

Antworten

Bsp. 2•5=10

1. _____
2. _____
3. _____
4. _____
5. _____
6. _____
7. _____
8. _____

1-8	88	75	63	50	38	25	13	0

Multiplikationsaufgaben umschreiben

Name: **Lösungsschlüssel**

Stelle fest, wie man die gezeigten Gruppen als eine Multiplikationsaufgabe ausdrücken könnte.

Bsp)

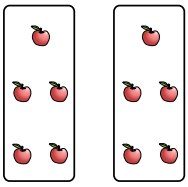

1)

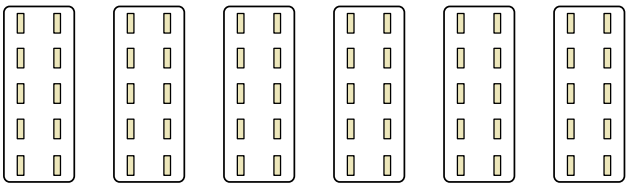

2)

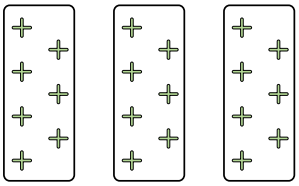

3)

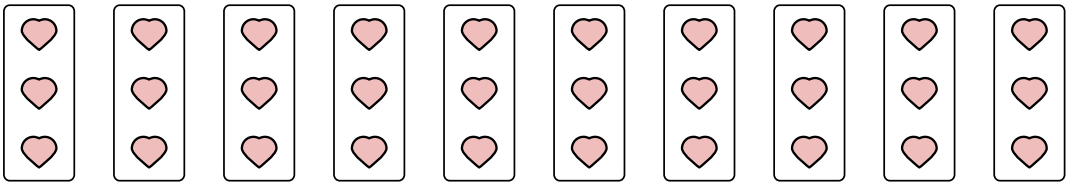

4)

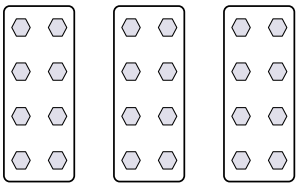

5)

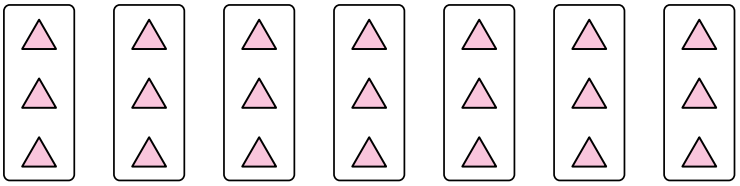

6)

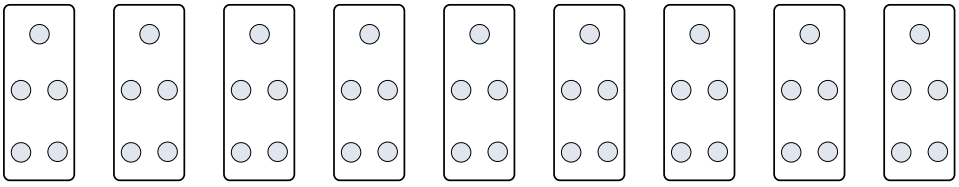

7)

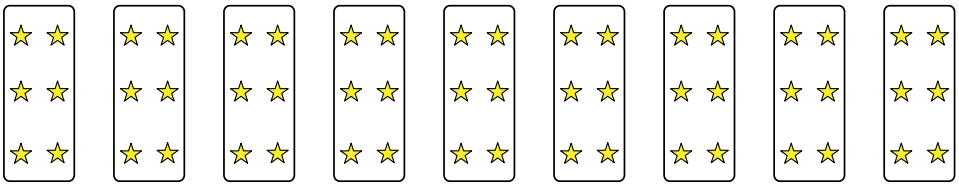

8)

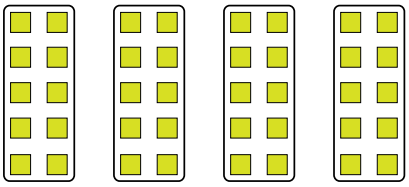

Antworten

Bsp. **2•5=10**

1. **6•10=60**
2. **3•7=21**
3. **10•3=30**
4. **3•8=24**
5. **7•3=21**
6. **9•5=45**
7. **9•6=54**
8. **4•10=40**

1-8	88	75	63	50	38	25	13	0