Uhren erstellen

Name:

Zeichne den Stunden- und den Minutenzeiger auf die Uhr, sodass er die angezeigte Zeit darstellt.

1) 8:01

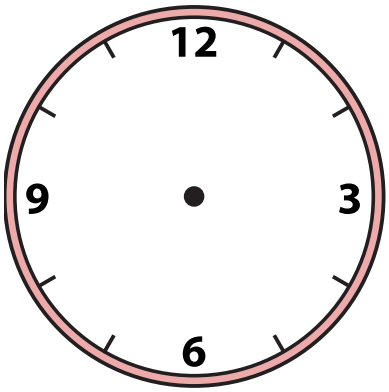

2)

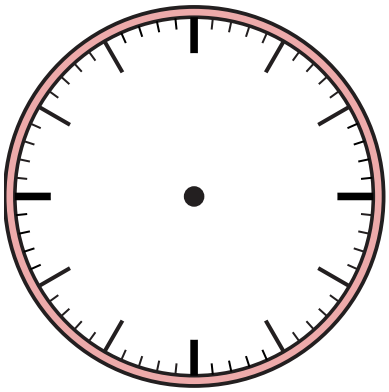

12:16

3)

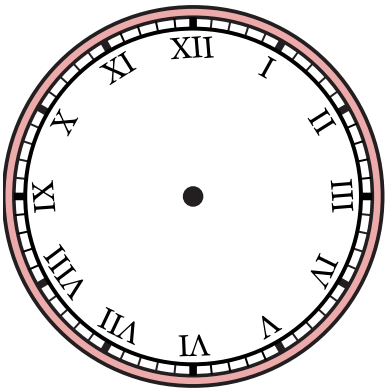

12:36

4)

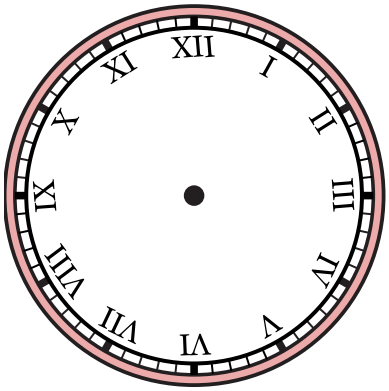

12:49

5)

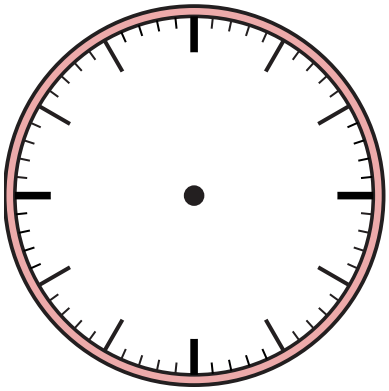

10:36

6)

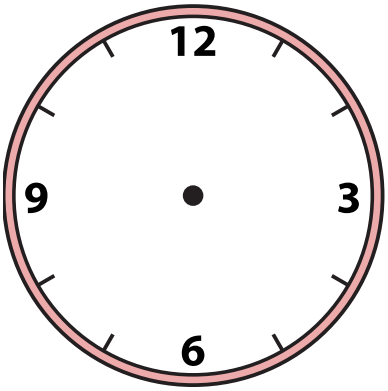

12:45

7) 6:57

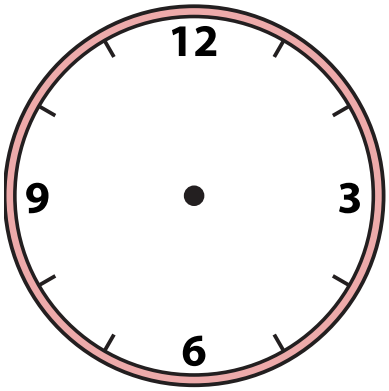

8) 4:02

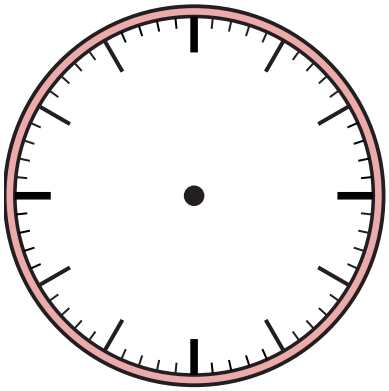

9) 2:14

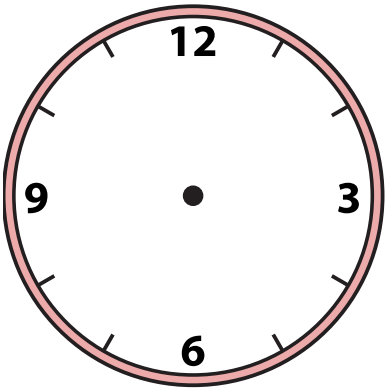

Uhren erstellen

Name: **Lösungsschlüssel**

Zeichne den Stunden- und den Minutenzeiger auf die Uhr, sodass er die angezeigte Zeit darstellt.

1) 8:01

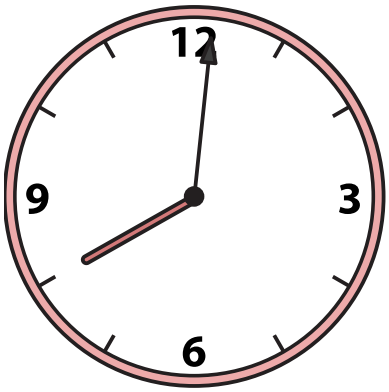

2)

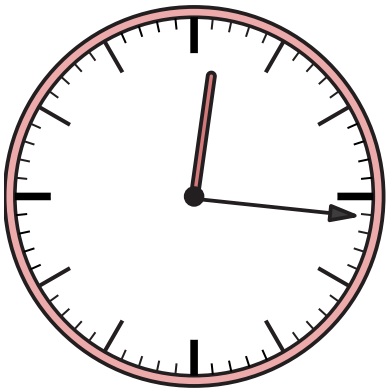

12:16

3)

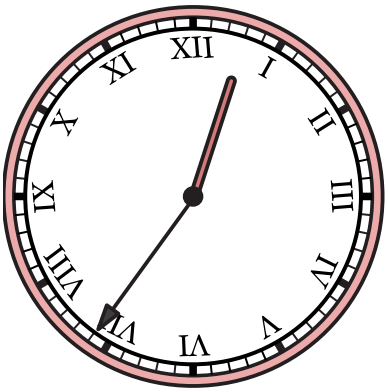

12:36

4)

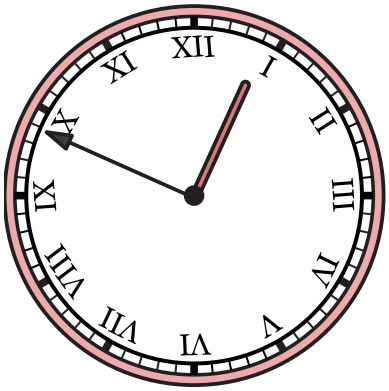

12:49

5)

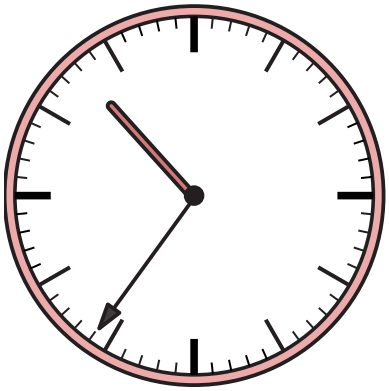

10:36

6)

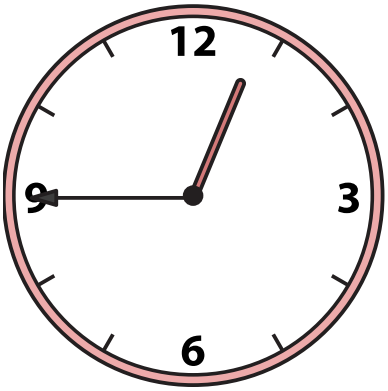

12:45

7) 6:57

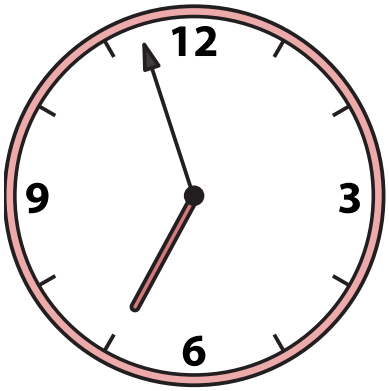

8) 4:02

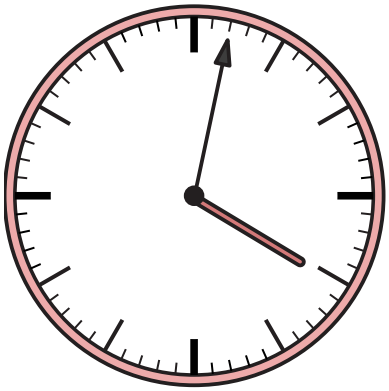

9) 2:14

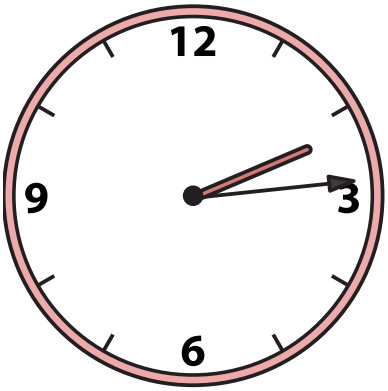