Tabellen gestalten

Name:

The list below shows the number of different drinks a grocery store sold in a day.

Punch	Punch	Water	Water
Milk	Milk	Water	Milk
Punch	Punch	Milk	Punch
Punch	Milk		

1) Did they sell less Water or less Punch?

2) Organize the list of drinks sold into a chart.

Punch	Water	Milk

3) Did they sell more Punch or more Water?

4) Which drink sold the most?

5) Which drink sold the least?

The list below shows students favorite colors.

Red	Yellow	Yellow	Yellow
Yellow	Green	Red	Yellow
Yellow	Red	Red	Red
Yellow	Red		

6) Which color did the least students like?

7) Did more students like Green or Red?

8) Did less students like Red or Green?

9) Organize the list of favorite colors into a chart.

Green	Red	Yellow

10) Which color did the most students like?

Antworten

1. _____
2. _____ _____ _____
3. _____
4. _____
5. _____
6. _____
7. _____
8. _____
9. _____ _____ _____
10. _____

1-10	90	80	70	60	50	40	30	20	10	0

Tabellen gestalten

Name: **Lösungsschlüssel**

The list below shows the number of different drinks a grocery store sold in a day.

Punch	Punch	Water	Water
Milk	Milk	Water	Milk
Punch	Punch	Milk	Punch
Punch	Milk		

1) Did they sell less Water or less Punch?

2) Organize the list of drinks sold into a chart.

Punch	Water	Milk
6	3	5

3) Did they sell more Punch or more Water?

4) Which drink sold the most?

5) Which drink sold the least?

The list below shows students favorite colors.

Red	Yellow	Yellow	Yellow
Yellow	Green	Red	Yellow
Yellow	Red	Red	Red
Yellow	Red		

6) Which color did the least students like?

7) Did more students like Green or Red?

8) Did less students like Red or Green?

9) Organize the list of favorite colors into a chart.

Green	Red	Yellow
1	6	7

10) Which color did the most students like?

Antworten

1. Water
2. 6 3 5
3. Punch
4. Punch
5. Water
6. Green
7. Red
8. Green
9. 1 6 7
10. Yellow

1-10	90	80	70	60	50	40	30	20	10	0

The list below shows the different pets in a pet store.

Cat	Dog	Fish	Fish
Fish	Fish	Dog	Dog
Fish	Dog	Dog	Dog

1) Organize the list of pets into a chart.

Cat	Dog	Fish

2) Which pet was there the least of?

3) Which pet was there the most of?

4) Were there less Dog or Cat?

5) Were there more Cat or Dog?

The list below shows the different items students brought to a party.

Drinks	Food	Drinks	Plates
Drinks	Plates	Drinks	Plates
Plates	Food	Drinks	Food
Drinks			

6) Did more students bring Drinks or Food?

7) Which item did the least students bring?

8) Organize the list of items into a chart.

Drinks	Food	Plates

9) Did less students bring Food or Drinks?

10) Which item did the most students bring?

Antworten

1. _____ _____ _____
2. _____
3. _____
4. _____
5. _____
6. _____
7. _____
8. _____ _____ _____
9. _____
10. _____

1-10	90	80	70	60	50	40	30	20	10	0

The list below shows the different pets in a pet store.

Cat	Dog	Fish	Fish
Fish	Fish	Dog	Dog
Fish	Dog	Dog	Dog

1) Organize the list of pets into a chart.

Cat	Dog	Fish
1	6	5

2) Which pet was there the least of?

3) Which pet was there the most of?

4) Were there less Dog or Cat?

5) Were there more Cat or Dog?

The list below shows the different items students brought to a party.

Drinks	Food	Drinks	Plates
Drinks	Plates	Drinks	Plates
Plates	Food	Drinks	Food
Drinks			

6) Did more students bring Drinks or Food?

7) Which item did the least students bring?

8) Organize the list of items into a chart.

Drinks	Food	Plates
6	3	4

9) Did less students bring Food or Drinks?

10) Which item did the most students bring?

Antworten

1. 1 6 5
2. Cat
3. Dog
4. Cat
5. Dog
6. Drinks
7. Food
8. 6 3 4
9. Food
10. Drinks

1-10	90	80	70	60	50	40	30	20	10	0

The list below shows the different color roses in a garden.

White	White	Pink	Pink
Pink	Yellow	Pink	White
Pink			

1) Organize the list of rose colors into a chart.

Yellow	White	Pink

2) Were there more Yellow roses or White roses?

3) Which color rose was there the least of?

4) Were there less White roses or Yellow roses?

5) Which color rose was there the most of?

The list below shows the different items students brought to a party.

Food	Plates	Drinks	Drinks
Food	Drinks	Plates	Plates
Food	Drinks	Plates	Plates
Food	Food	Plates	

6) Did more students bring Drinks or Food?

7) Did less students bring Food or Drinks?

8) Which item did the most students bring?

9) Which item did the least students bring?

10) Organize the list of items into a chart.

Drinks	Food	Plates

Antworten

1. _____ _____ _____
2. _____
3. _____
4. _____
5. _____
6. _____
7. _____
8. _____
9. _____
10. _____ _____ _____

1-10	90	80	70	60	50	40	30	20	10	0

The list below shows the different color roses in a garden.

White	White	Pink	Pink
Pink	Yellow	Pink	White
Pink			

1) Organize the list of rose colors into a chart.

Yellow	White	Pink
1	3	5

2) Were there more Yellow roses or White roses?

3) Which color rose was there the least of?

4) Were there less White roses or Yellow roses?

5) Which color rose was there the most of?

The list below shows the different items students brought to a party.

Food	Plates	Drinks	Drinks
Food	Drinks	Plates	Plates
Food	Drinks	Plates	Plates
Food	Food	Plates	

6) Did more students bring Drinks or Food?

7) Did less students bring Food or Drinks?

8) Which item did the most students bring?

9) Which item did the least students bring?

10) Organize the list of items into a chart.

Drinks	Food	Plates
4	5	6

Antworten

1. 1 3 5
2. White
3. Yellow
4. Yellow
5. Pink
6. Food
7. Drinks
8. Plates
9. Drinks
10. 4 5 6

1-10	90	80	70	60	50	40	30	20	10	0

The list below shows the different color roses in a garden.

Red	Red	Red	White
White	White	Yellow	Red
White	White	Red	Red
White	Yellow	White	

1) Were there more Red roses or Yellow roses?

2) Which color rose was there the least of?

3) Which color rose was there the most of?

4) Organize the list of rose colors into a chart.

Red	Yellow	White

5) Were there less Yellow roses or Red roses?

The list below shows the different pets in a pet store.

Cat	Fish	Fish	Cat
Fish	Gerbil	Gerbil	Gerbil
Gerbil	Cat	Fish	Fish
Fish			

6) Which pet was there the most of?

7) Which pet was there the least of?

8) Organize the list of pets into a chart.

Cat	Gerbil	Fish

9) Were there more Cat or Gerbil?

10) Were there less Gerbil or Cat?

Antworten

1. _____
2. _____
3. _____
4. _____ _____ _____
5. _____
6. _____
7. _____
8. _____ _____ _____
9. _____
10. _____

1-10	90	80	70	60	50	40	30	20	10	0

The list below shows the different color roses in a garden.

Red	Red	Red	White
White	White	Yellow	Red
White	White	Red	Red
White	Yellow	White	

1) Were there more Red roses or Yellow roses?

2) Which color rose was there the least of?

3) Which color rose was there the most of?

4) Organize the list of rose colors into a chart.

Red	Yellow	White
6	2	7

5) Were there less Yellow roses or Red roses?

The list below shows the different pets in a pet store.

Cat	Fish	Fish	Cat
Fish	Gerbil	Gerbil	Gerbil
Gerbil	Cat	Fish	Fish
Fish			

6) Which pet was there the most of?

7) Which pet was there the least of?

8) Organize the list of pets into a chart.

Cat	Gerbil	Fish
3	4	6

9) Were there more Cat or Gerbil?

10) Were there less Gerbil or Cat?

Antworten

1. Red
2. Yellow
3. White
4. 6 2 7
5. Yellow
6. Fish
7. Cat
8. 3 4 6
9. Gerbil
10. Cat

1-10	90	80	70	60	50	40	30	20	10	0

The list below shows students favorite colors.

Brown	Yellow	Yellow	Brown
Brown	Orange		

1) Which color did the least students like?

2) Which color did the most students like?

3) Did less students like Yellow or Brown?

4) Organize the list of favorite colors into a chart.

Brown	Yellow	Orange

5) Did more students like Brown or Yellow?

The list below shows the different pets in a pet store.

Fish	Fish	Cat	Cat
Fish	Cat	Dog	Fish
Fish	Fish		

6) Which pet was there the most of?

7) Which pet was there the least of?

8) Were there less Dog or Cat?

9) Organize the list of pets into a chart.

Cat	Dog	Fish

10) Were there more Cat or Dog?

Antworten

1. _____
2. _____
3. _____
4. _____ _____ _____
5. _____
6. _____
7. _____
8. _____
9. _____ _____ _____
10. _____

1-10	90	80	70	60	50	40	30	20	10	0

The list below shows students favorite colors.

Brown	Yellow	Yellow	Brown
Brown	Orange		

1) Which color did the least students like?

2) Which color did the most students like?

3) Did less students like Yellow or Brown?

4) Organize the list of favorite colors into a chart.

Brown	Yellow	Orange
3	2	1

5) Did more students like Brown or Yellow?

The list below shows the different pets in a pet store.

Fish	Fish	Cat	Cat
Fish	Cat	Dog	Fish
Fish	Fish		

6) Which pet was there the most of?

7) Which pet was there the least of?

8) Were there less Dog or Cat?

9) Organize the list of pets into a chart.

Cat	Dog	Fish
3	1	6

10) Were there more Cat or Dog?

Antworten

1. Orange
2. Brown
3. Yellow
4. 3 2 1
5. Brown
6. Fish
7. Dog
8. Dog
9. 3 1 6
10. Cat

1-10	90	80	70	60	50	40	30	20	10	0

The list below shows the number of different drinks a grocery store sold in a day.

Punch	Water	Soda	Punch
Punch	Punch	Water	Punch
Water	Punch	Water	

1) Organize the list of drinks sold into a chart.

Punch	Soda	Water

2) Did they sell more Punch or more Soda?

3) Which drink sold the least?

4) Which drink sold the most?

5) Did they sell less Soda or less Punch?

The list below shows the different color roses in a garden.

Pink	Yellow	White	White
Yellow	Pink	Yellow	Yellow
Yellow	Pink	Yellow	White
Pink			

6) Which color rose was there the least of?

7) Were there less White roses or Yellow roses?

8) Organize the list of rose colors into a chart.

Yellow	White	Pink

9) Which color rose was there the most of?

10) Were there more Yellow roses or White roses?

Antworten

1. _____ _____ _____
2. _____
3. _____
4. _____
5. _____
6. _____
7. _____
8. _____ _____ _____
9. _____
10. _____

1-10	90	80	70	60	50	40	30	20	10	0

The list below shows the number of different drinks a grocery store sold in a day.

Punch	Water	Soda	Punch
Punch	Punch	Water	Punch
Water	Punch	Water	

1) Organize the list of drinks sold into a chart.

Punch	Soda	Water
6	1	4

2) Did they sell more Punch or more Soda?

3) Which drink sold the least?

4) Which drink sold the most?

5) Did they sell less Soda or less Punch?

The list below shows the different color roses in a garden.

Pink	Yellow	White	White
Yellow	Pink	Yellow	Yellow
Yellow	Pink	Yellow	White
Pink			

6) Which color rose was there the least of?

7) Were there less White roses or Yellow roses?

8) Organize the list of rose colors into a chart.

Yellow	White	Pink
6	3	4

9) Which color rose was there the most of?

10) Were there more Yellow roses or White roses?

Antworten

1. 6 1 4
2. Punch
3. Soda
4. Punch
5. Soda
6. White
7. White
8. 6 3 4
9. Yellow
10. Yellow

1-10	90	80	70	60	50	40	30	20	10	0

The list below shows the different items students brought to a party.

Food	Food	Food	Food
Food	Food	Food	Plates
Plates	Drinks	Plates	

1) Did more students bring Drinks or Food?

2) Did less students bring Food or Drinks?

3) Which item did the least students bring?

4) Which item did the most students bring?

5) Organize the list of items into a chart.

Drinks	Food	Plates

The list below shows the different types of pizzas sold in a day.

Cheese	Ham	Cheese	Cheese
Sausage	Sausage		

6) Which pizza type sold the most?

7) Which pizza type sold the least?

8) Were less Cheese pizzas sold or Ham pizzas?

9) Were more Ham pizzas sold or Cheese pizzas?

10) Organize the list of pizzas sold into a chart.

Ham	Cheese	Sausage

Antworten

1. _____
2. _____
3. _____
4. _____
5. _____ _____ _____
6. _____
7. _____
8. _____
9. _____
10. _____ _____ _____

1-10	90	80	70	60	50	40	30	20	10	0

The list below shows the different items students brought to a party.

Food	Food	Food	Food
Food	Food	Food	Plates
Plates	Drinks	Plates	

1) Did more students bring Drinks or Food?

2) Did less students bring Food or Drinks?

3) Which item did the least students bring?

4) Which item did the most students bring?

5) Organize the list of items into a chart.

Drinks	Food	Plates
1	7	3

The list below shows the different types of pizzas sold in a day.

Cheese	Ham	Cheese	Cheese
Sausage	Sausage		

6) Which pizza type sold the most?

7) Which pizza type sold the least?

8) Were less Cheese pizzas sold or Ham pizzas?

9) Were more Ham pizzas sold or Cheese pizzas?

10) Organize the list of pizzas sold into a chart.

Ham	Cheese	Sausage
1	3	2

Antworten

1. Food
2. Drinks
3. Drinks
4. Food
5. 1 7 3
6. Cheese
7. Ham
8. Ham
9. Cheese
10. 1 3 2

1-10	90	80	70	60	50	40	30	20	10	0

The list below shows the different items students brought to a party.

Drinks	Drinks	Drinks	Drinks
Plates	Drinks	Plates	Food
Drinks	Food	Food	Food
Drinks	Food		

1) Which item did the most students bring?

2) Organize the list of items into a chart.

Drinks	Food	Plates

3) Did less students bring Food or Drinks?

4) Which item did the least students bring?

5) Did more students bring Drinks or Food?

The list below shows the different types of pizzas sold in a day.

Pepperoni	Cheese	Sausage	Sausage
Pepperoni	Pepperoni	Pepperoni	Sausage
Pepperoni	Pepperoni	Sausage	Sausage

6) Organize the list of pizzas sold into a chart.

Pepperoni	Cheese	Sausage

7) Were less Cheese pizzas sold or Pepperoni pizzas?

8) Which pizza type sold the most?

9) Which pizza type sold the least?

10) Were more Pepperoni pizzas sold or Cheese pizzas?

Antworten

1. _____
2. _____ _____ _____
3. _____
4. _____
5. _____
6. _____ _____ _____
7. _____
8. _____
9. _____
10. _____

1-10	90	80	70	60	50	40	30	20	10	0

The list below shows the different items students brought to a party.

Drinks	Drinks	Drinks	Drinks
Plates	Drinks	Plates	Food
Drinks	Food	Food	Food
Drinks	Food		

1) Which item did the most students bring?

2) Organize the list of items into a chart.

Drinks	Food	Plates
7	5	2

3) Did less students bring Food or Drinks?

4) Which item did the least students bring?

5) Did more students bring Drinks or Food?

The list below shows the different types of pizzas sold in a day.

Pepperoni	Cheese	Sausage	Sausage
Pepperoni	Pepperoni	Pepperoni	Sausage
Pepperoni	Pepperoni	Sausage	Sausage

6) Organize the list of pizzas sold into a chart.

Pepperoni	Cheese	Sausage
6	1	5

7) Were less Cheese pizzas sold or Pepperoni pizzas?

8) Which pizza type sold the most?

9) Which pizza type sold the least?

10) Were more Pepperoni pizzas sold or Cheese pizzas?

Antworten

1. Drinks
2. 7 5 2
3. Food
4. Plates
5. Drinks
6. 6 1 5
7. Cheese
8. Pepperoni
9. Cheese
10. Pepperoni

1-10	90	80	70	60	50	40	30	20	10	0

The list below shows the different color roses in a garden.

Pink	Yellow	White	Pink
White	White	White	Pink
White	Pink	Yellow	Yellow

1) Organize the list of rose colors into a chart.

Yellow	White	Pink

2) Were there more Yellow roses or White roses?

3) Which color rose was there the most of?

4) Were there less White roses or Yellow roses?

5) Which color rose was there the least of?

The list below shows the different pets in a pet store.

Dog	Cat	Fish	Fish
Fish	Fish	Dog	Fish
Cat	Fish	Cat	Fish

6) Which pet was there the least of?

7) Organize the list of pets into a chart.

Cat	Dog	Fish

8) Were there more Cat or Dog?

9) Were there less Dog or Cat?

10) Which pet was there the most of?

Antworten

1. _____ _____ _____
2. _____
3. _____
4. _____
5. _____
6. _____
7. _____ _____ _____
8. _____
9. _____
10. _____

1-10	90	80	70	60	50	40	30	20	10	0

The list below shows the different color roses in a garden.

Pink	Yellow	White	Pink
White	White	White	Pink
White	Pink	Yellow	Yellow

1) Organize the list of rose colors into a chart.

Yellow	White	Pink
3	5	4

2) Were there more Yellow roses or White roses?

3) Which color rose was there the most of?

4) Were there less White roses or Yellow roses?

5) Which color rose was there the least of?

The list below shows the different pets in a pet store.

Dog	Cat	Fish	Fish
Fish	Fish	Dog	Fish
Cat	Fish	Cat	Fish

6) Which pet was there the least of?

7) Organize the list of pets into a chart.

Cat	Dog	Fish
3	2	7

8) Were there more Cat or Dog?

9) Were there less Dog or Cat?

10) Which pet was there the most of?

Antworten

1. 3 5 4
2. White
3. White
4. Yellow
5. Yellow
6. Dog
7. 3 2 7
8. Cat
9. Dog
10. Fish

1-10	90	80	70	60	50	40	30	20	10	0

The list below shows the different types of pizzas sold in a day.

Cheese	Sausage	Cheese	Cheese
Ham	Cheese	Ham	Ham
Cheese	Ham	Cheese	Ham

1) Which pizza type sold the least?

2) Were more Ham pizzas sold or Cheese pizzas?

3) Which pizza type sold the most?

4) Were less Cheese pizzas sold or Ham pizzas?

5) Organize the list of pizzas sold into a chart.

Ham	Cheese	Sausage

The list below shows the number of different drinks a grocery store sold in a day.

Milk	Milk	Punch	Soda
Punch	Milk	Soda	Soda
Soda	Milk	Milk	

6) Which drink sold the least?

7) Did they sell more Punch or more Soda?

8) Organize the list of drinks sold into a chart.

Punch	Soda	Milk

9) Which drink sold the most?

10) Did they sell less Soda or less Punch?

Antworten

1. _____
2. _____
3. _____
4. _____
5. _____ _____ _____
6. _____
7. _____
8. _____ _____ _____
9. _____
10. _____

1-10	90	80	70	60	50	40	30	20	10	0

The list below shows the different types of pizzas sold in a day.

Cheese	Sausage	Cheese	Cheese
Ham	Cheese	Ham	Ham
Cheese	Ham	Cheese	Ham

1) Which pizza type sold the least?

2) Were more Ham pizzas sold or Cheese pizzas?

3) Which pizza type sold the most?

4) Were less Cheese pizzas sold or Ham pizzas?

5) Organize the list of pizzas sold into a chart.

Ham	Cheese	Sausage
5	6	1

The list below shows the number of different drinks a grocery store sold in a day.

Milk	Milk	Punch	Soda
Punch	Milk	Soda	Soda
Soda	Milk	Milk	

6) Which drink sold the least?

7) Did they sell more Punch or more Soda?

8) Organize the list of drinks sold into a chart.

Punch	Soda	Milk
2	4	5

9) Which drink sold the most?

10) Did they sell less Soda or less Punch?

Antworten

1. Sausage
2. Cheese
3. Cheese
4. Ham
5. 5 6 1
6. Punch
7. Soda
8. 2 4 5
9. Milk
10. Punch

1-10	90	80	70	60	50	40	30	20	10	0