Ermitteln von Umfang und Fläche mit Dezimalstellen Name:

Finden Sie den Umfang und die Fläche jeder Figur. Antworten Sie auf das nächste Zehntel.

1) 8.93 / 8.25

2) 4.3 / 8.05

3) 6.6 / 6.04

4) 5.8 / 9.9

5) 4.6 / 5.13

6) 2.2 / 6.5

7) 3.95 / 9.21

8) 9.9 / 6.49

9) 2.53 / 3.7

10) 7.21 / 3.5

11) 5.02 / 9.33

12) 4.25 / 2.1

13) 3.43 / 4.28

14) 8.6 / 9.3

15) 2.68 / 9.7

Antworten

1. _____ _____
2. _____ _____
3. _____ _____
4. _____ _____
5. _____ _____
6. _____ _____
7. _____ _____
8. _____ _____
9. _____ _____
10. _____ _____
11. _____ _____
12. _____ _____
13. _____ _____
14. _____ _____
15. _____ _____

1-10	93	87	80	73	67	60	53	47	40	33
11-15	27	20	13	7	0					

Ermitteln von Umfang und Fläche mit Dezimalstellen Name: **Lösungsschlüssel**

Finden Sie den Umfang und die Fläche jeder Figur. Antworten Sie auf das nächste Zehntel.

1) 8.93 / 8.25

2) 4.3 / 8.05

3) 6.6 / 6.04

4) 5.8 / 9.9

5) 4.6 / 5.13

6) 2.2 / 6.5

7) 3.95 / 9.21

8) 9.9 / 6.49

9) 2.53 / 3.7

10) 7.21 / 3.5

11) 5.02 / 9.33

12) 4.25 / 2.1

13) 3.43 / 4.28

14) 8.6 / 9.3

15) 2.68 / 9.7

Antworten

1.	73,7	34,4
2.	34,6	24,7
3.	39,9	25,3
4.	57,4	31,4
5.	23,6	19,5
6.	14,3	17,4
7.	36,4	26,3
8.	64,3	32,8
9.	9,4	12,5
10.	25,2	21,4
11.	46,8	28,7
12.	8,9	12,7
13.	14,7	15,4
14.	80,0	35,8
15.	26,0	24,8

1-10	93	87	80	73	67	60	53	47	40	33
11-15	27	20	13	7	0					